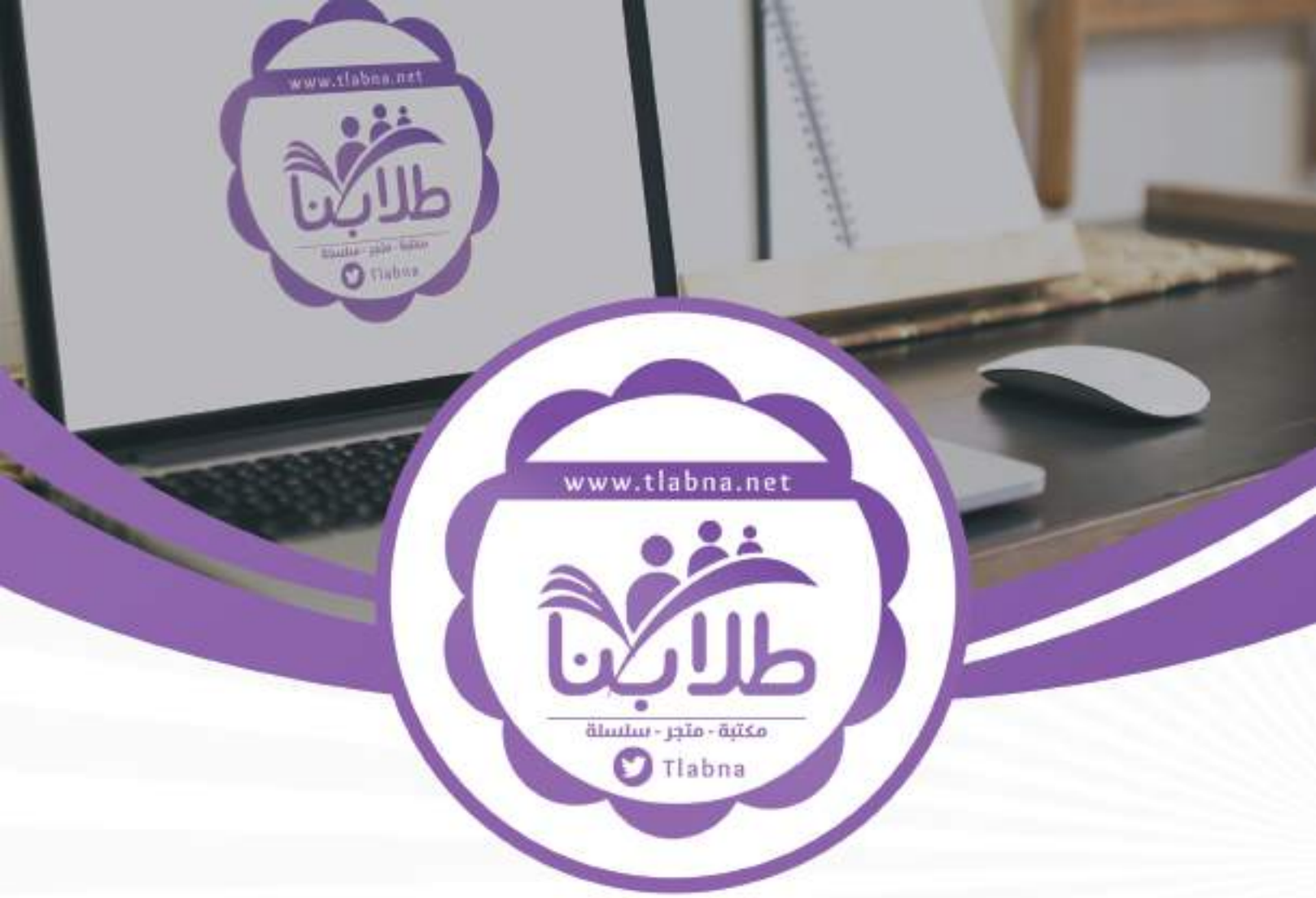

تم تحميل ملف المادة من مكتبة طلابنا
زورونا على الموقع

www.tlabna.net

مكتبه طلابنا تقدم لكم كل مايحتاج المعلم والمعلمه والطلبه , الطبعات الجديده للكتب والحلول ونماذج الاختبارات والتحاضير وشروحات الدروس بصيغة الورد والبي دي اف وكذلك عروض البوربوينت.

tlabna

www.tlabna.net

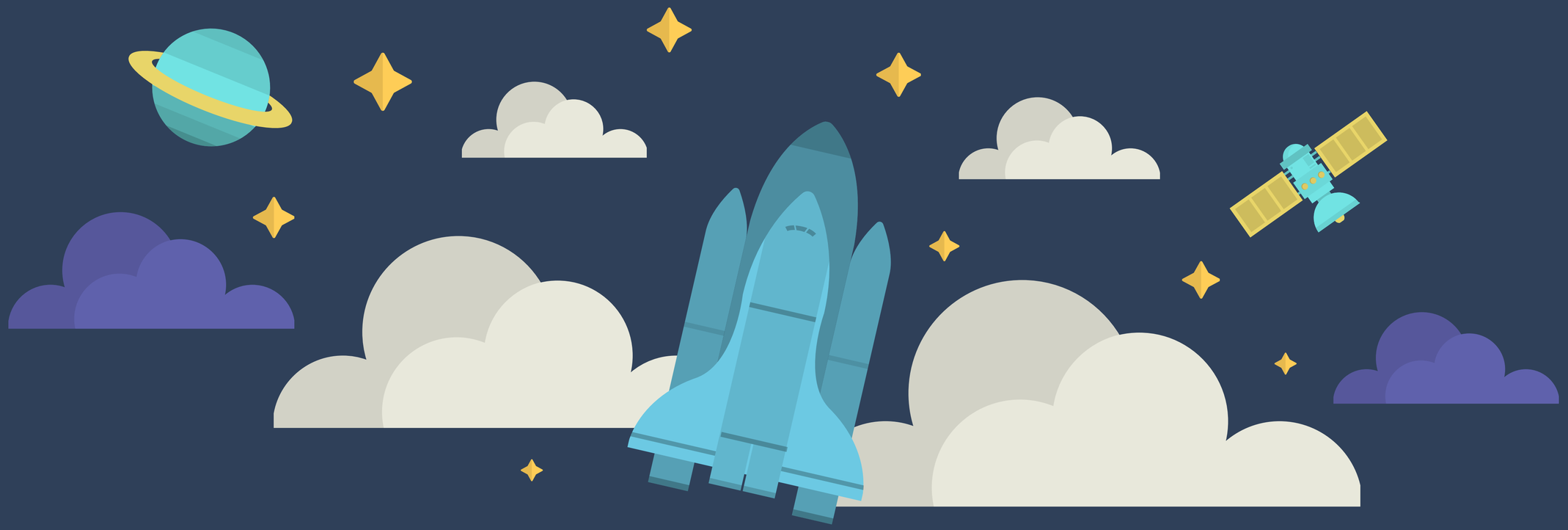

أنشطة رياضيات من الرقم ١ - ١٠

اعداد وتصميم:
أ.منيرة فهد @TMunira_

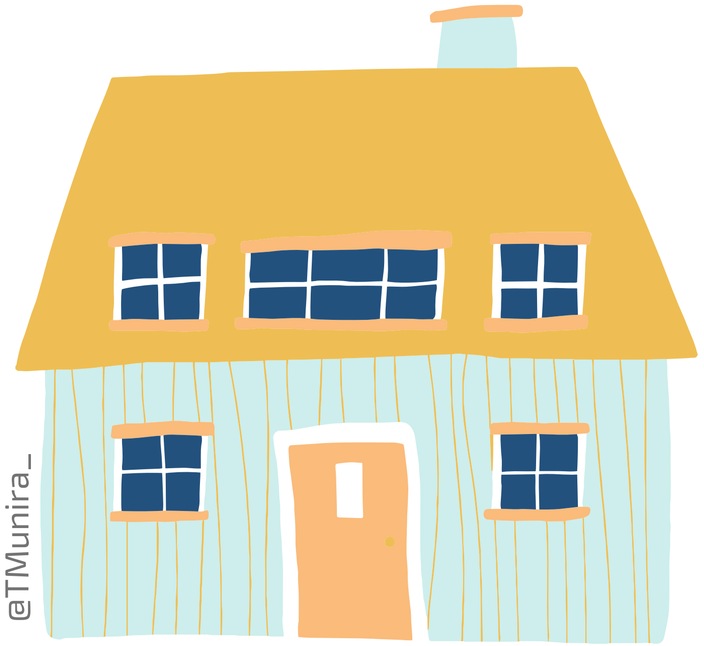
@TMunira_

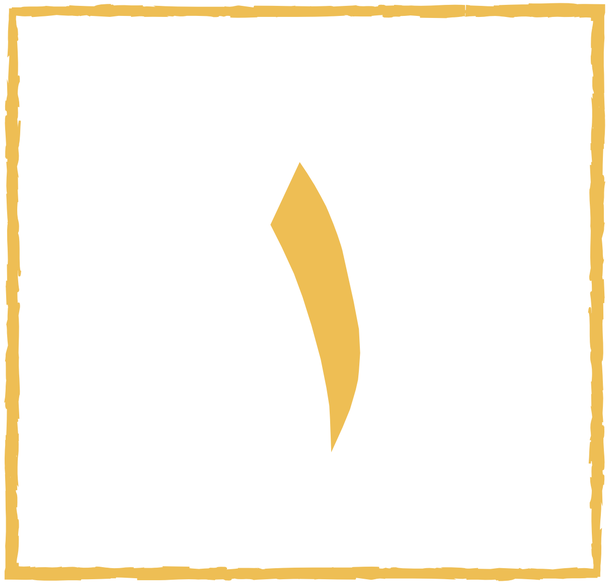

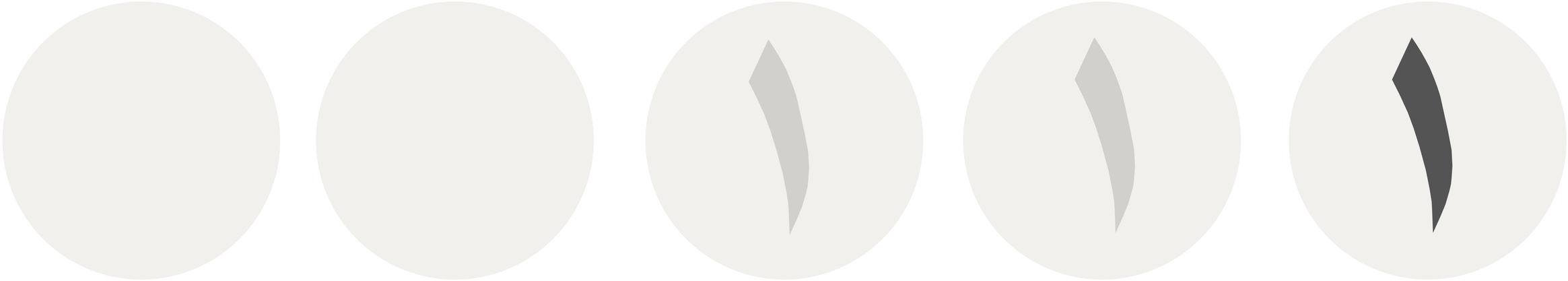

اعد ثم أكتب

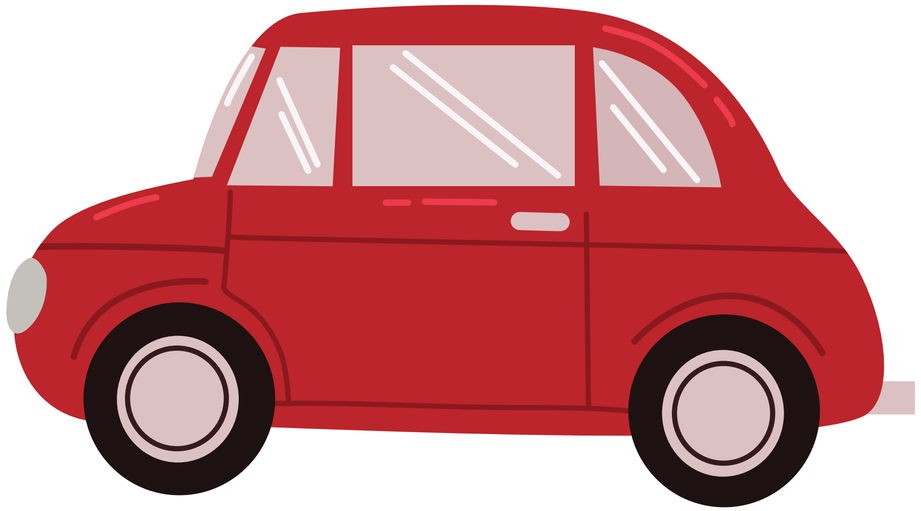

@TMunira_

اضع دائرة على الرقم ١

١	٣	١
٦	٧	١ ٥
٥	١	٤ ١

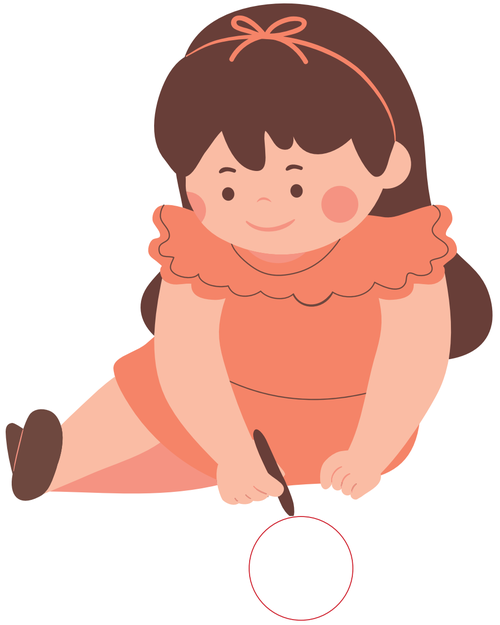

@TMunira_

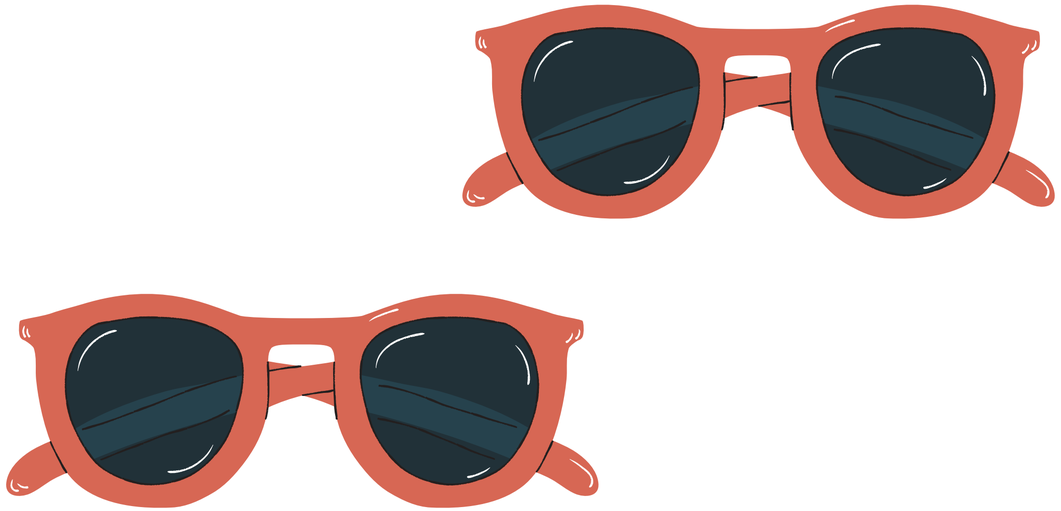

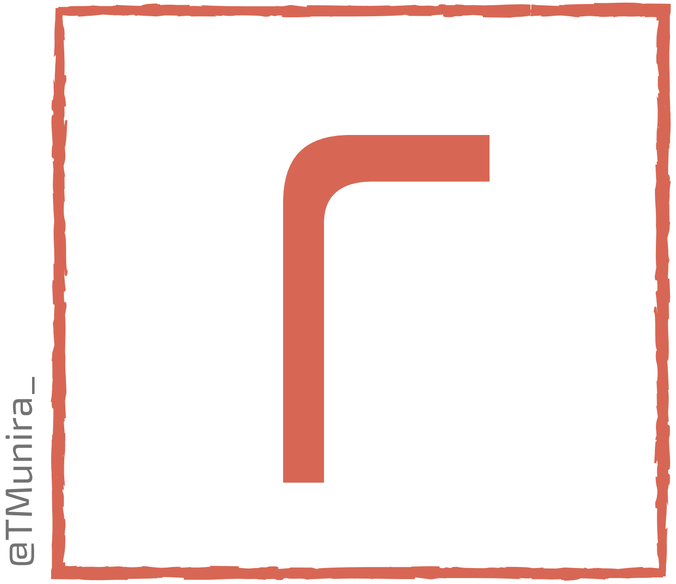
@TMunira_

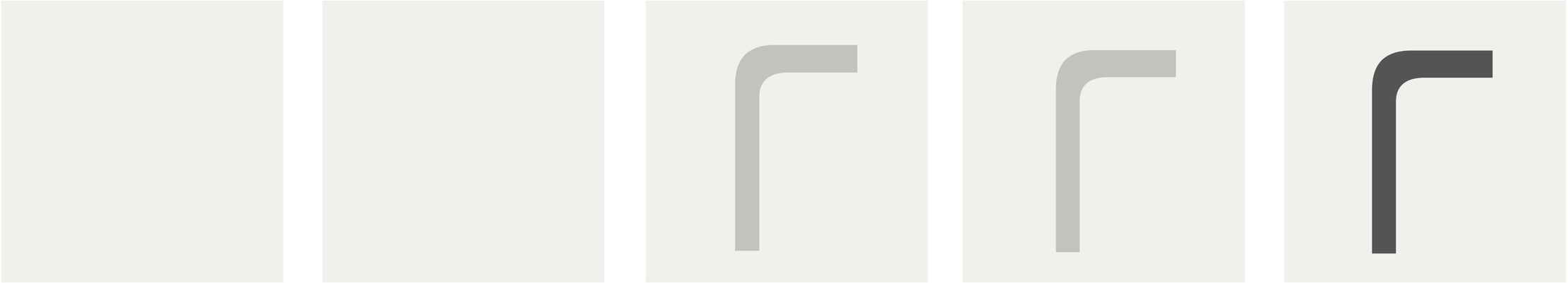

اعد ثم أكتب

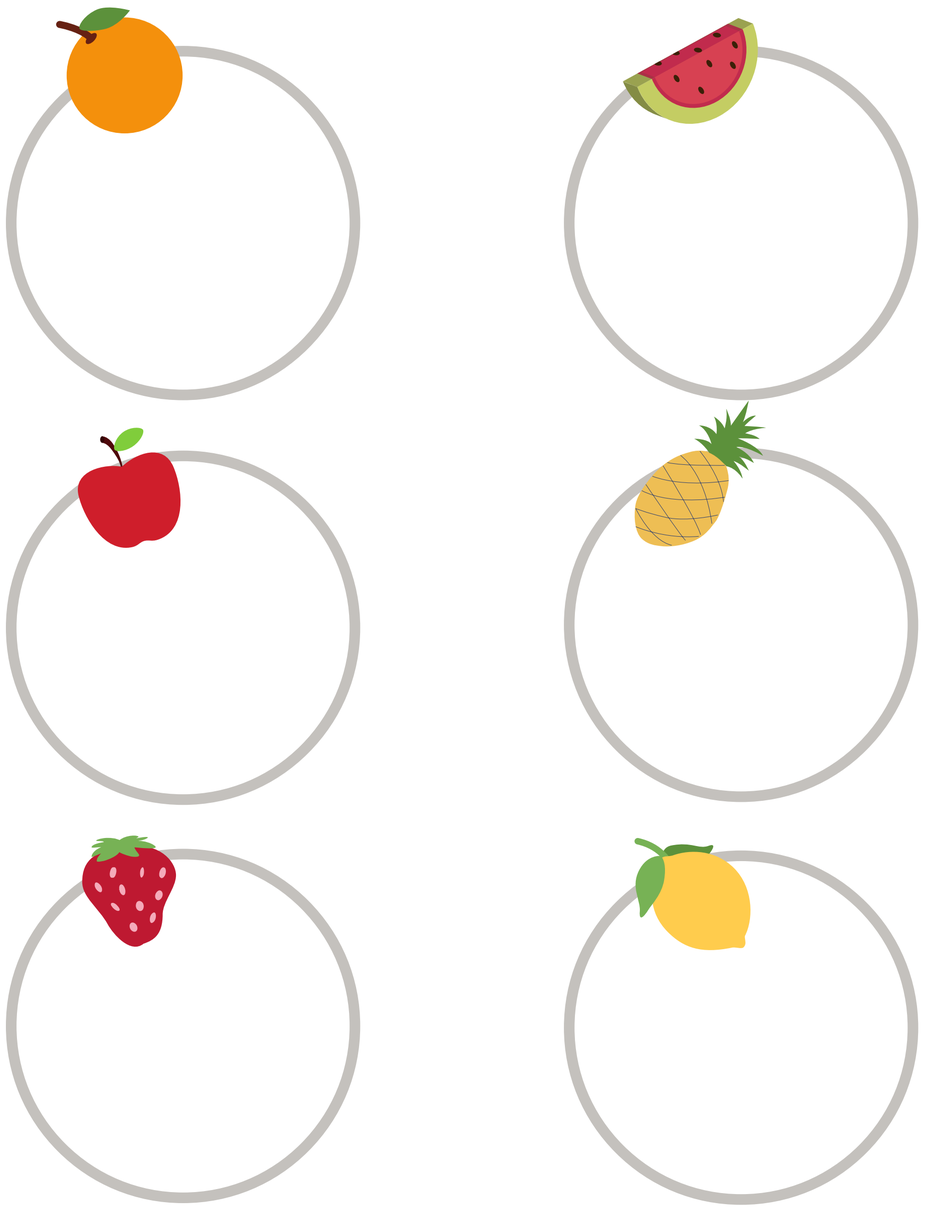

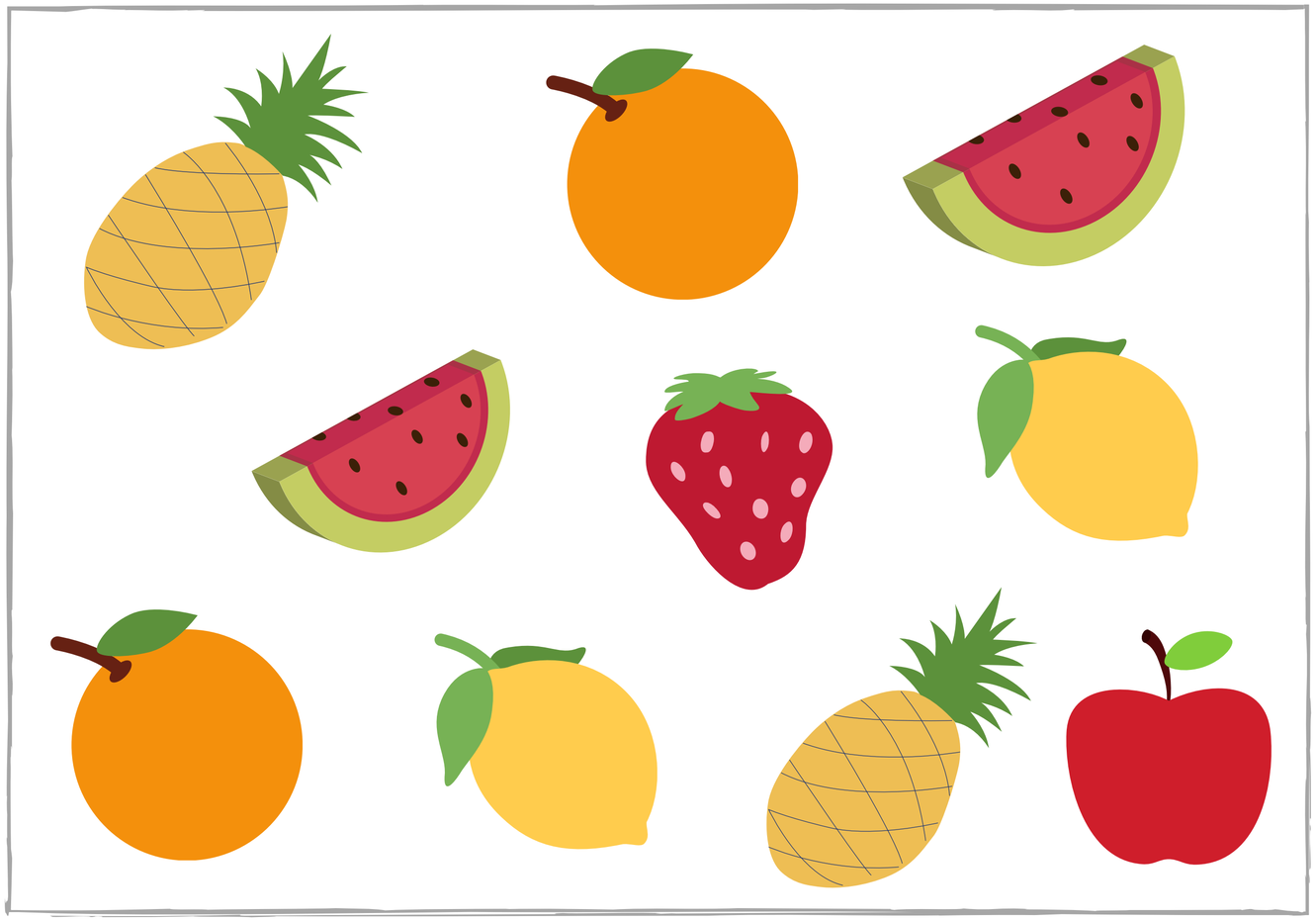

@TMunira_

اضع دائرة على الرقم المناسب

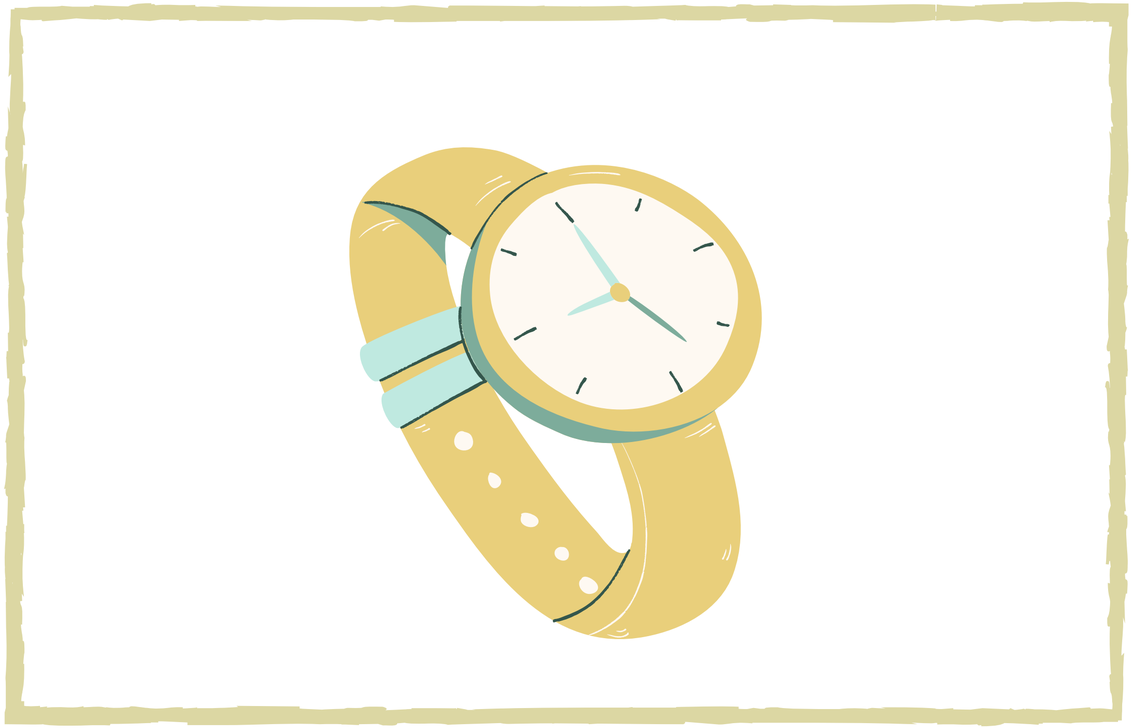

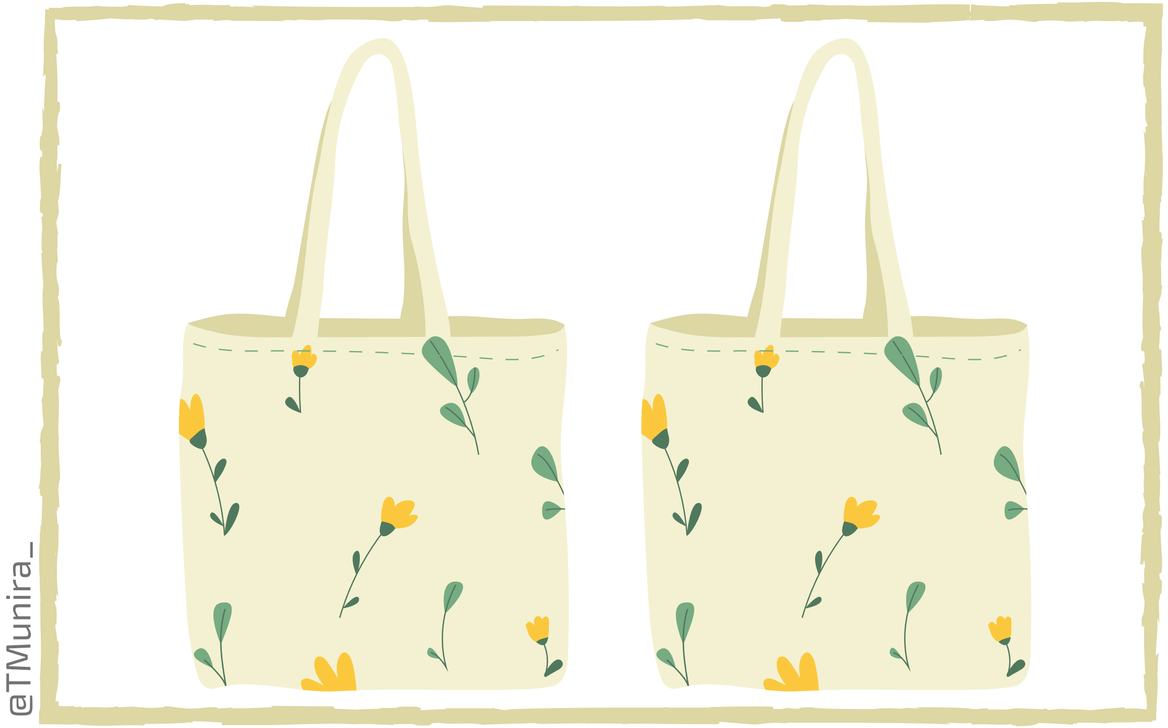

@TMunira_

١ - ٤ - ٢

١ - ٢ - ٣

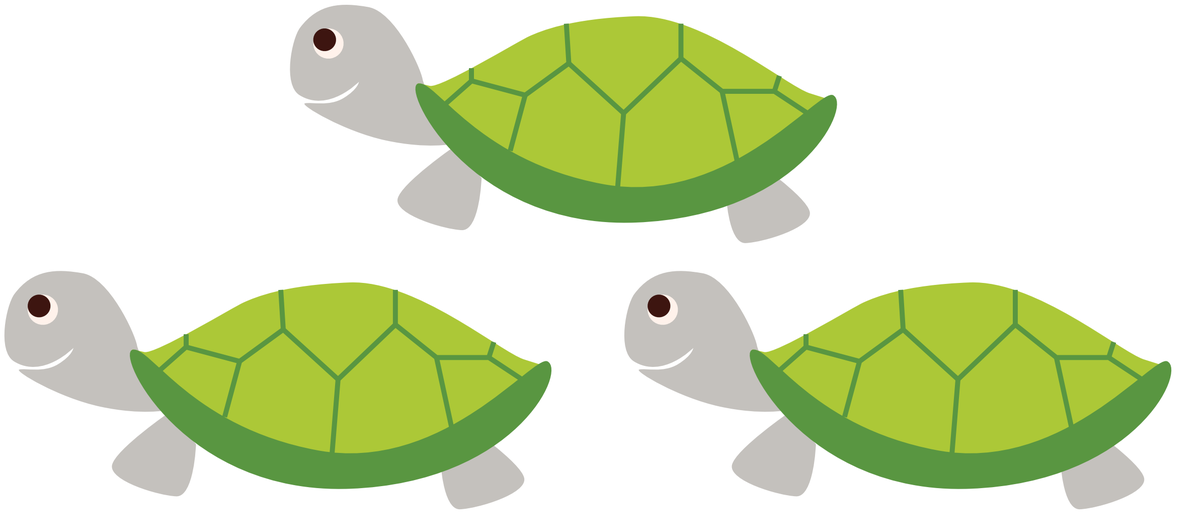

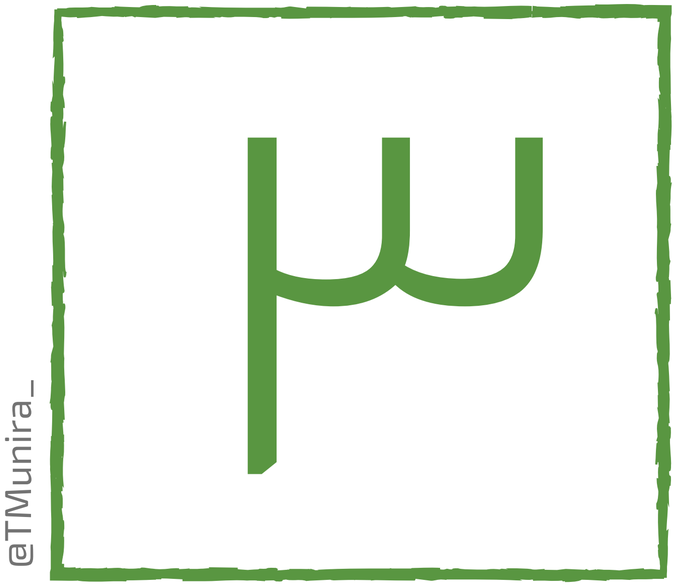
٣
@TMunira_

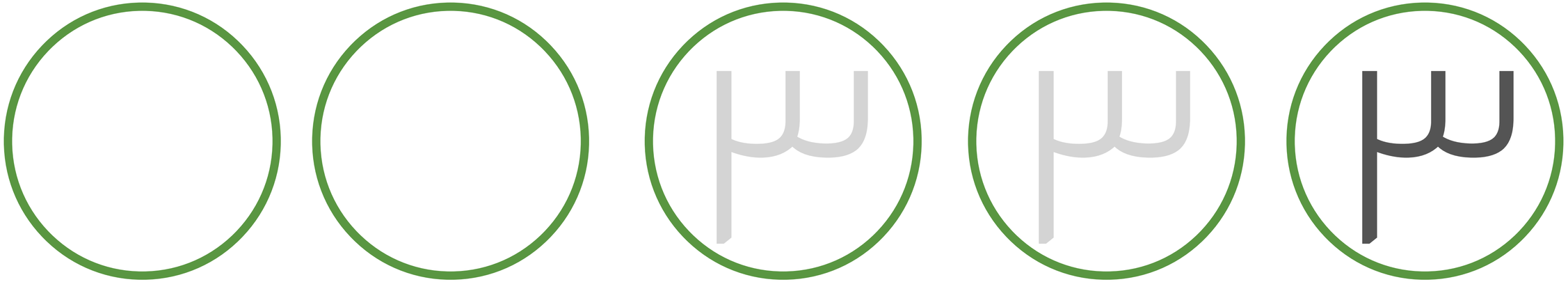
٣
٣
٣

اكتب الرقم المناسب

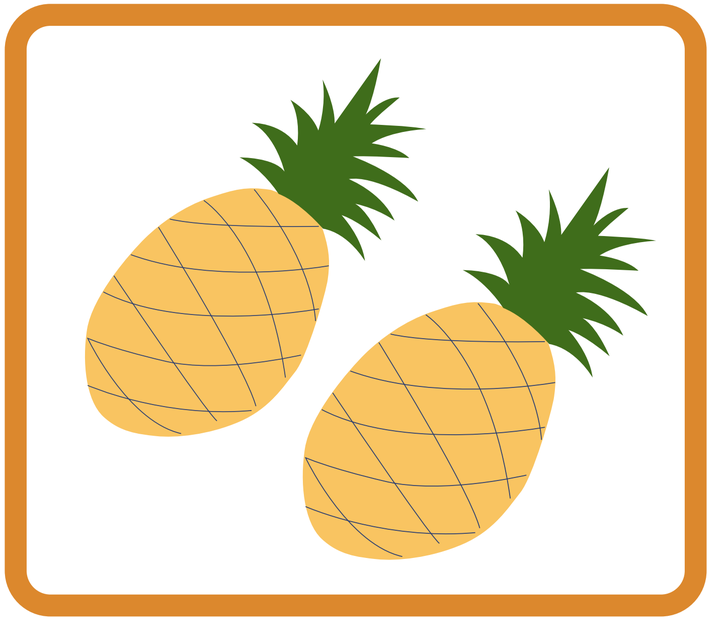

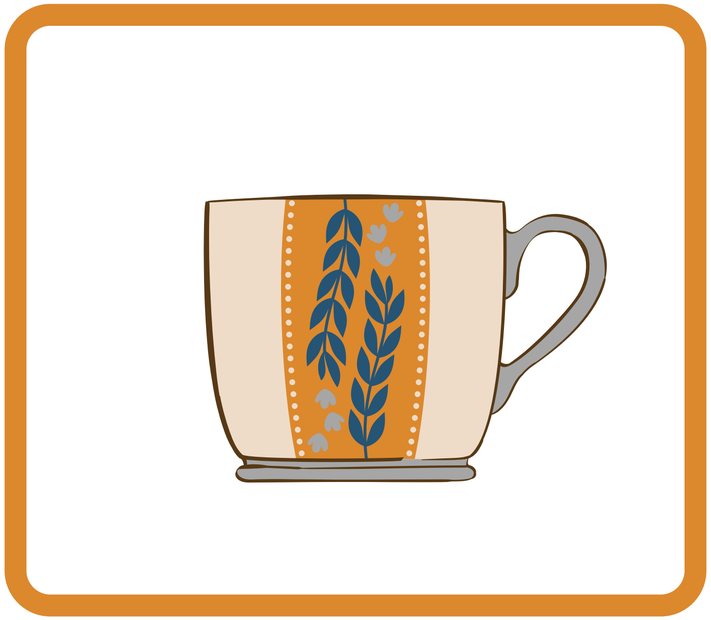

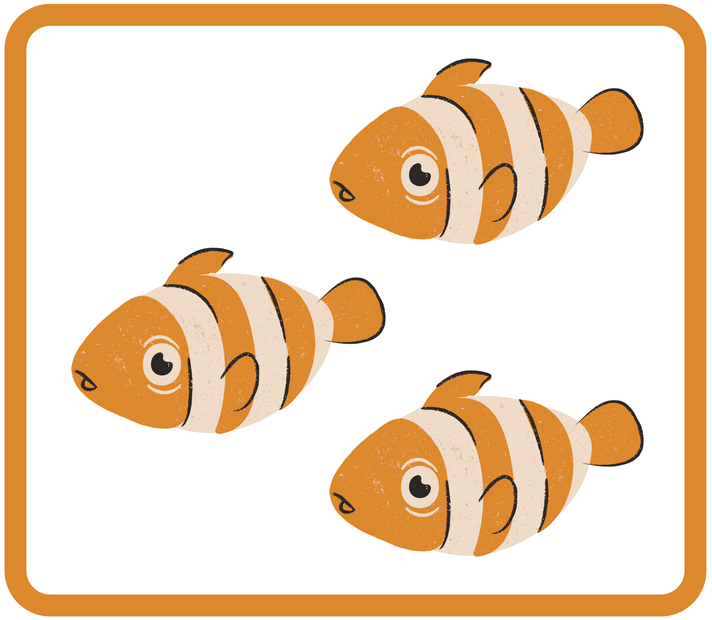

@TMunira_

اصل الرقم ٣ بالكوالا

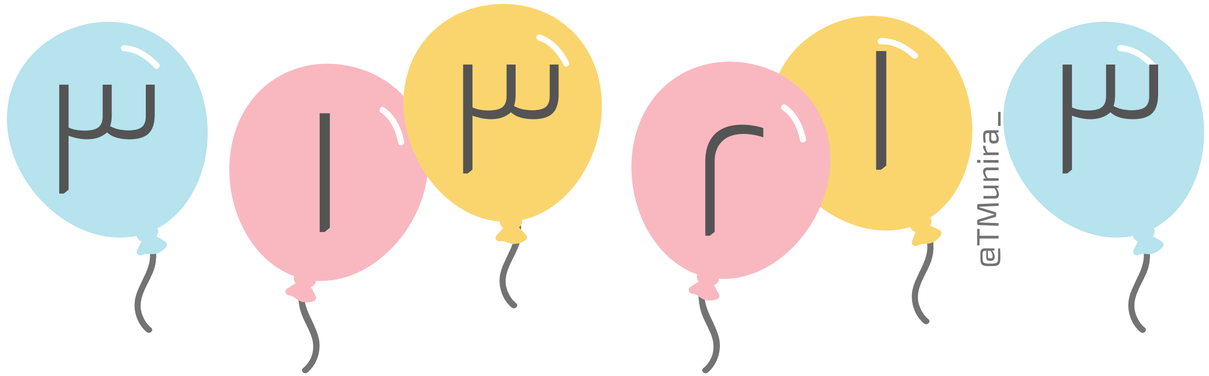

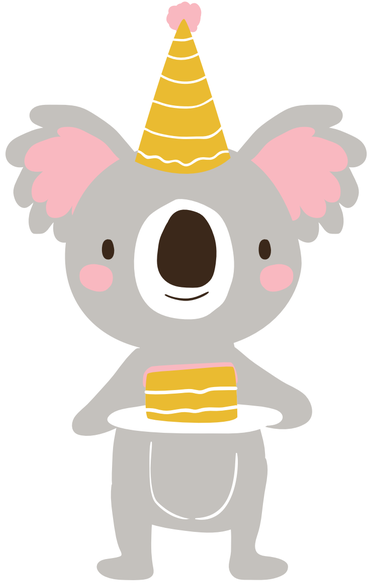

@TMunira_
ε

ε
ε
ε

أكتب الرقم المناسب

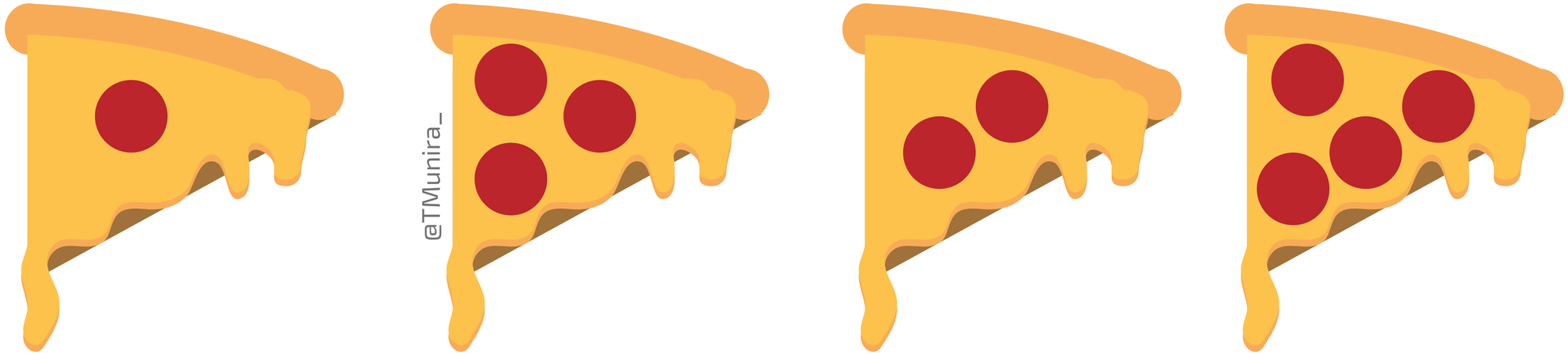

أبحث عن الرقم ٤ واضع عليه دائرة

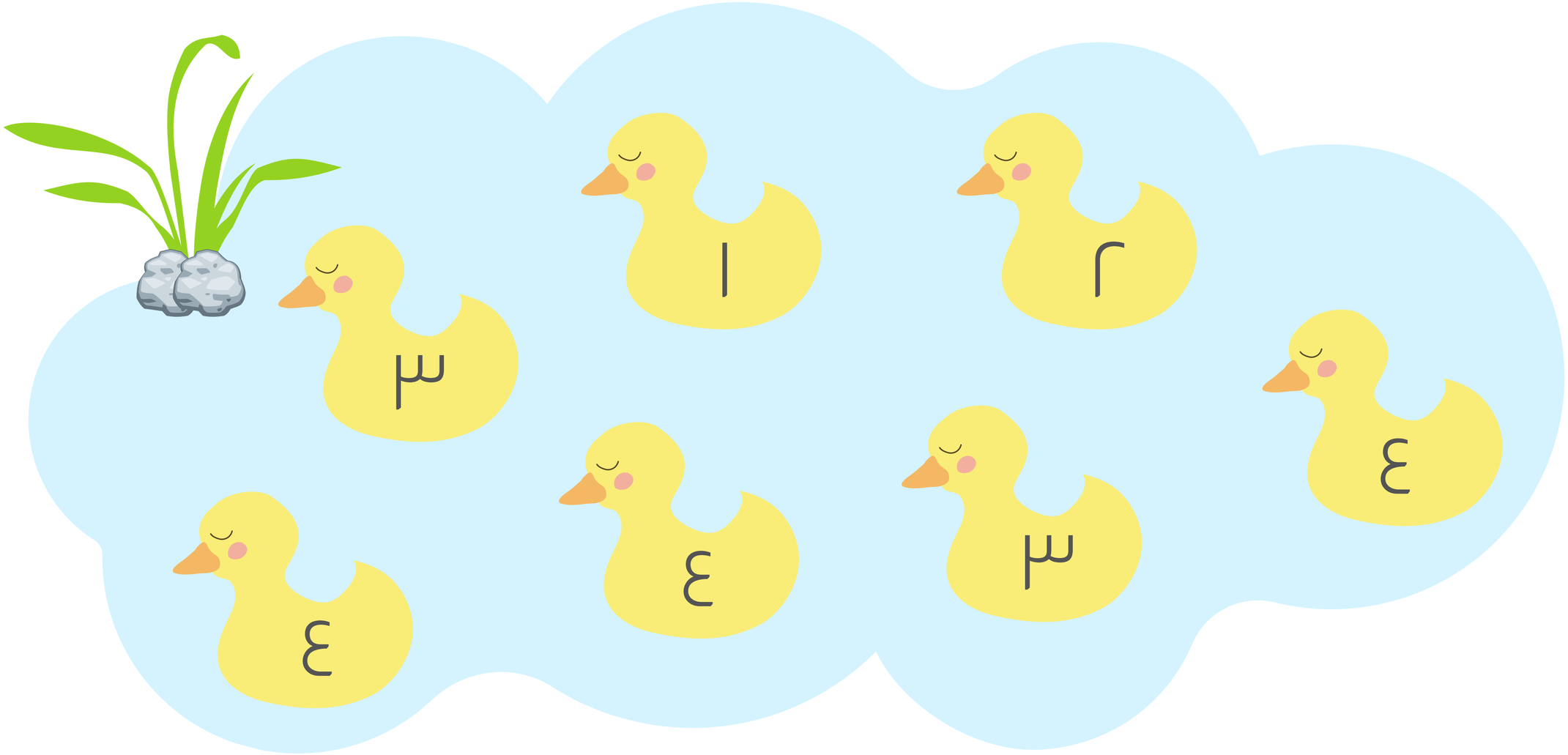

@TMunira_

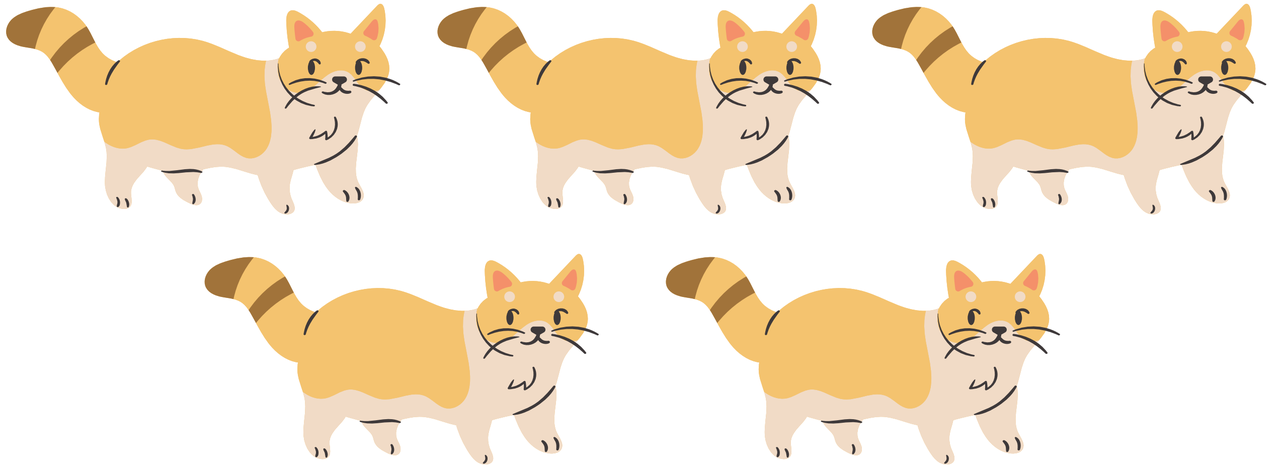

0

@TMunira_

0 0 0

اكمل كتابة الأرقام بتسلسل

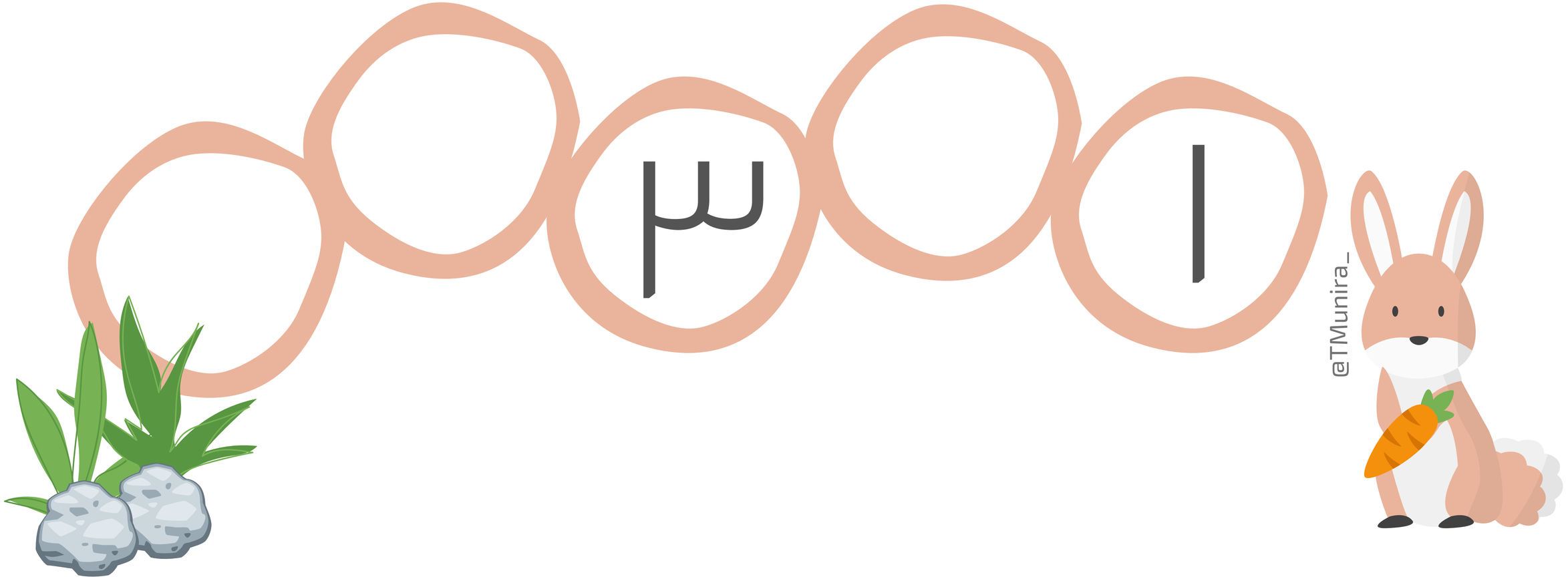

اعد ثم أكتب

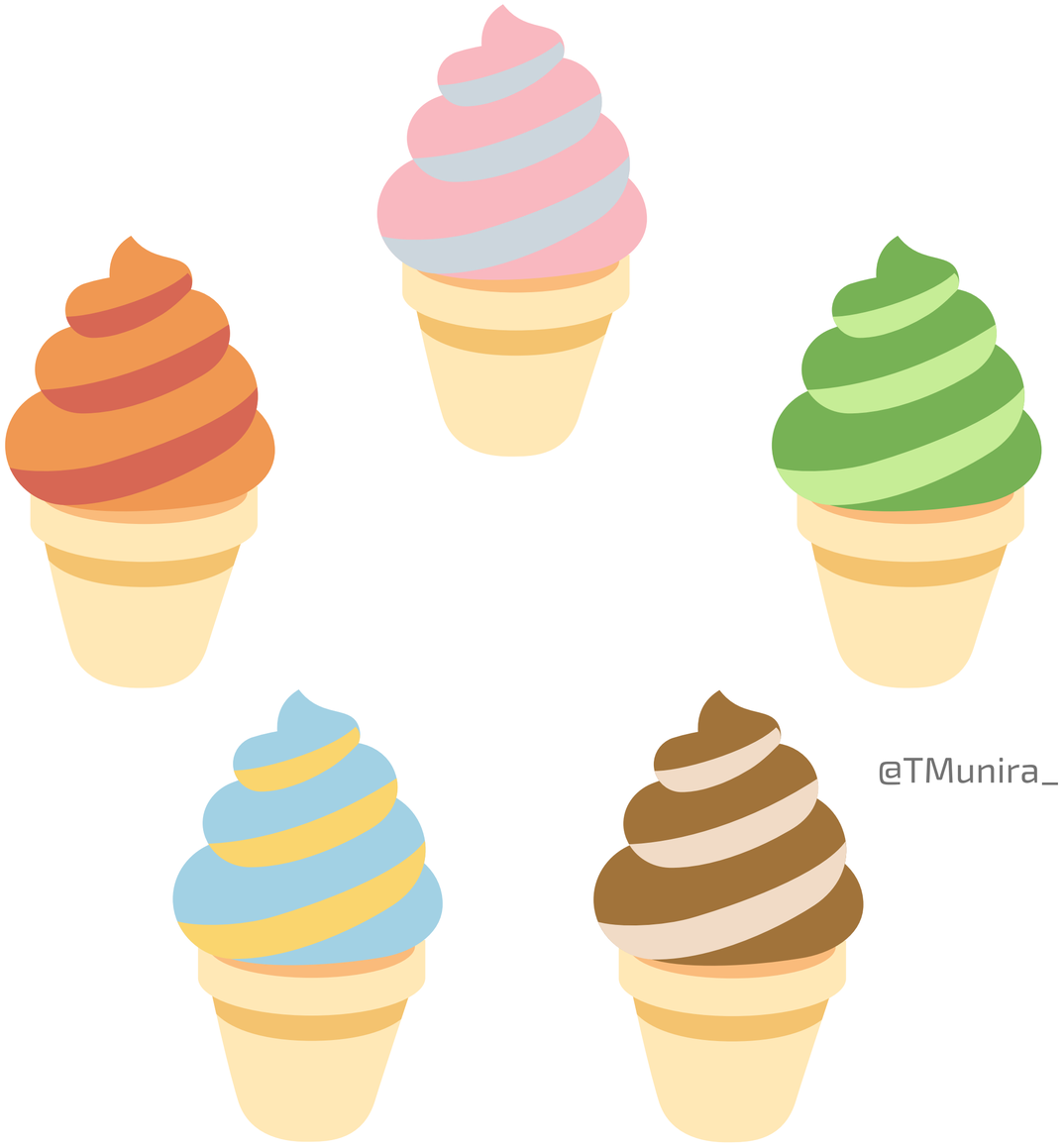

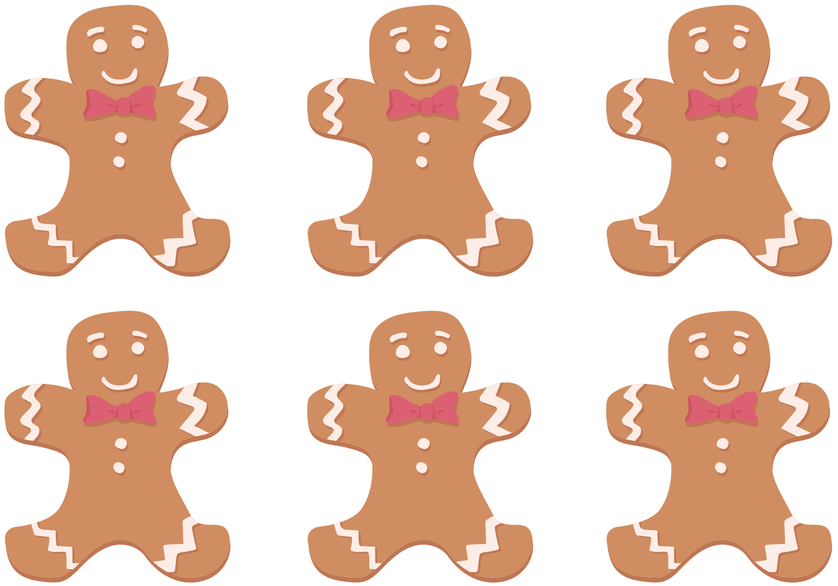

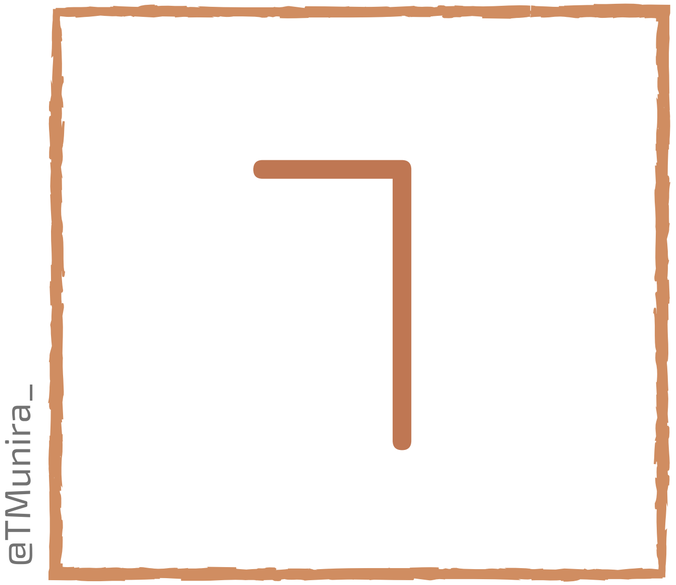
7
@TMunira_

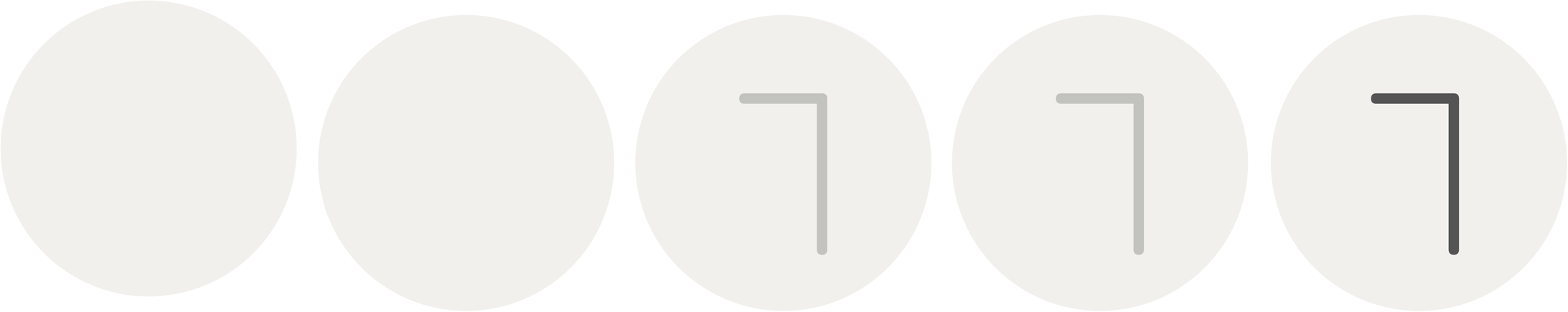

أكتب الرقم المناسب

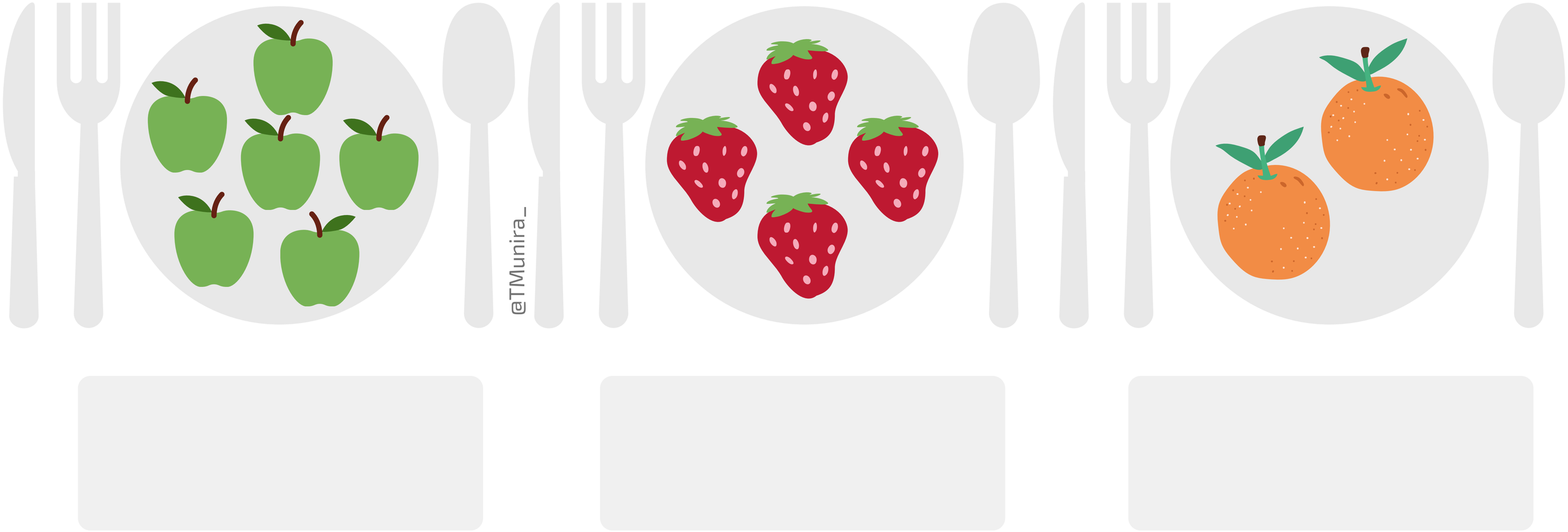

اصل الصورة بالرقم الصحيح

٦

٣

٤

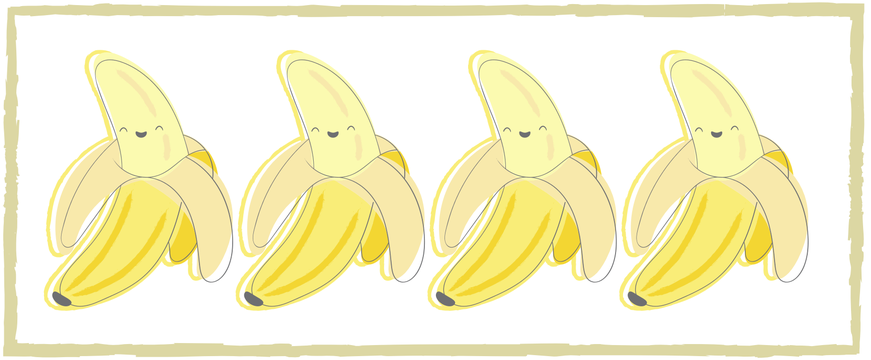

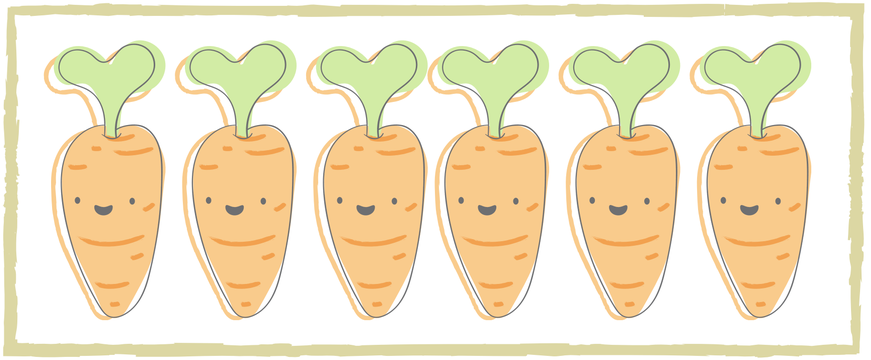

@TMunira_

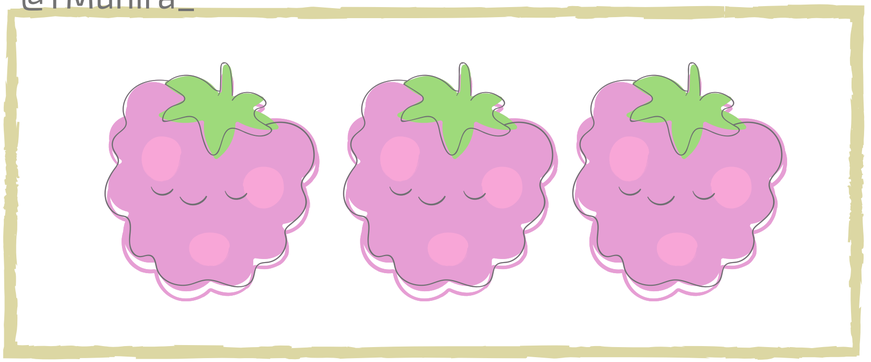

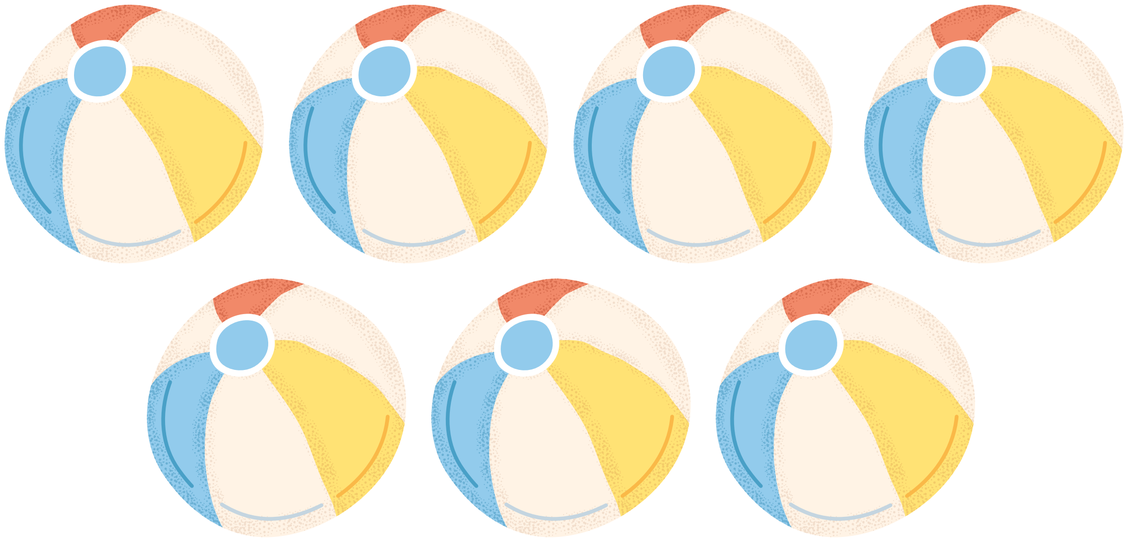

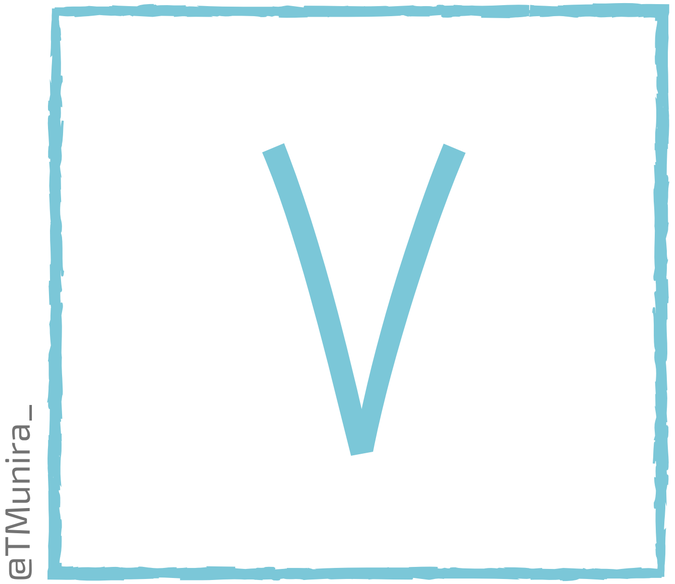
@TMunira_

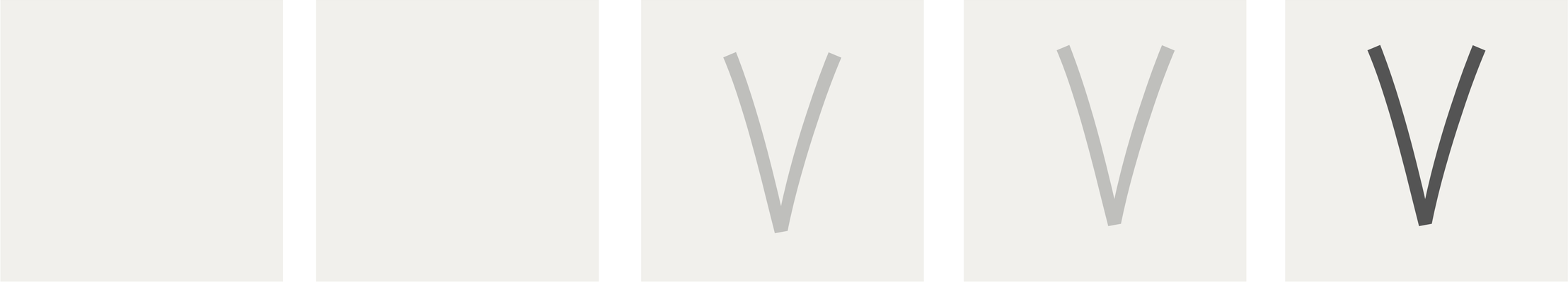

اكمل كتابة الأرقام بتسلسل

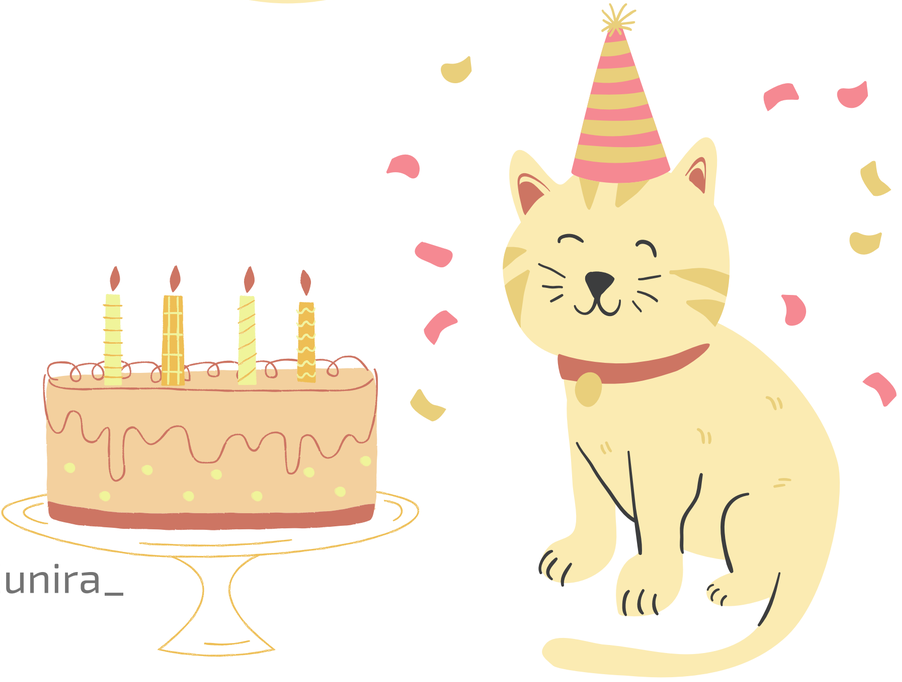

٣

٥

@TMunira_

أبحث عن الرقم ٧ واضع عليه دائرة

٣	١	٦	٧	٣	٤	١
٧	٤	٦	٥	٧	٣	
٢	١	٧	١	٧	٢	
٥	٣	٦	٥	٤	٧	

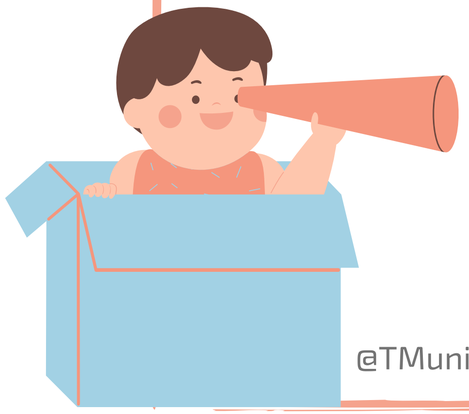

@TMunira_

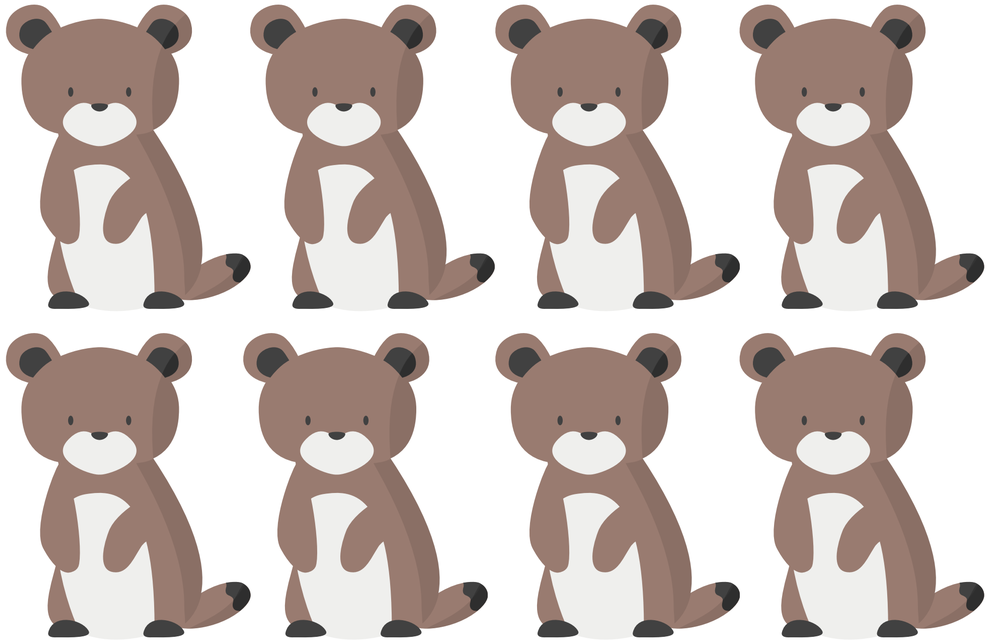

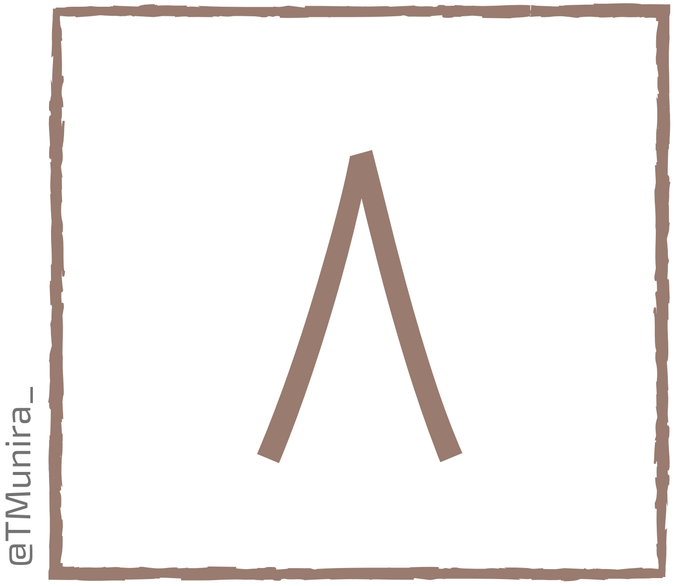
@TMunira_

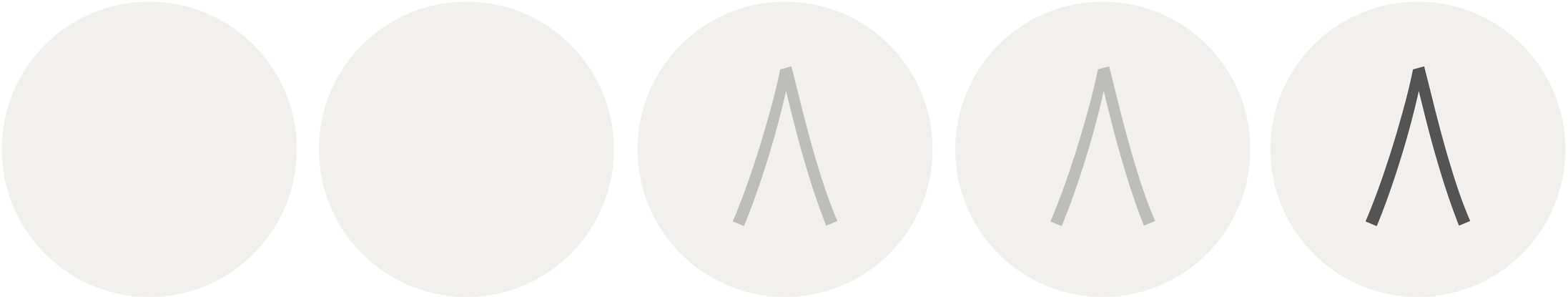

أرسم ٨ عناصر من مخيلتي

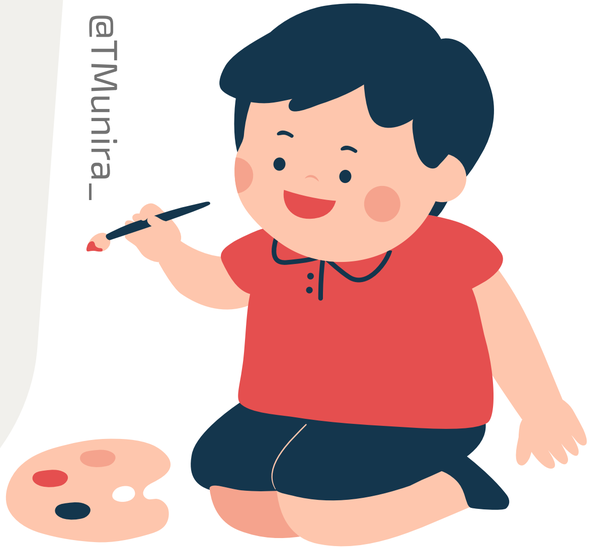

@TMunira_

أكتب الرقم المناسب

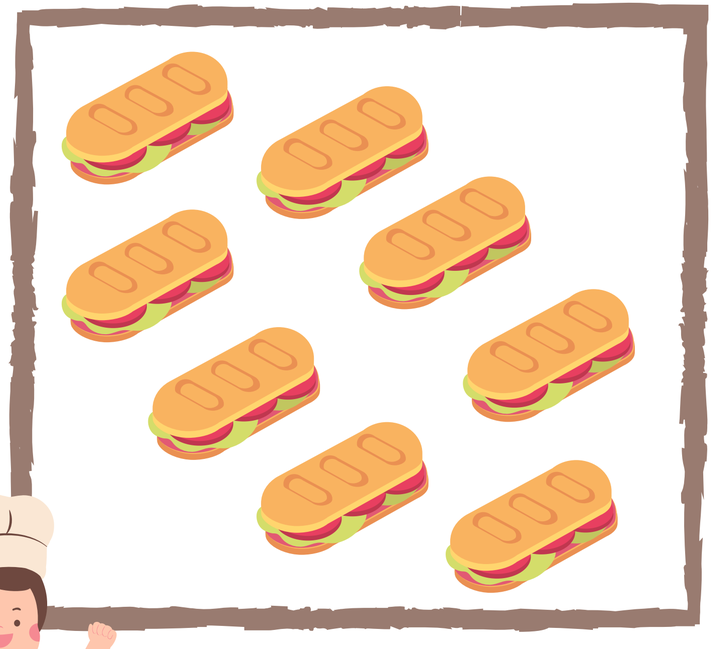

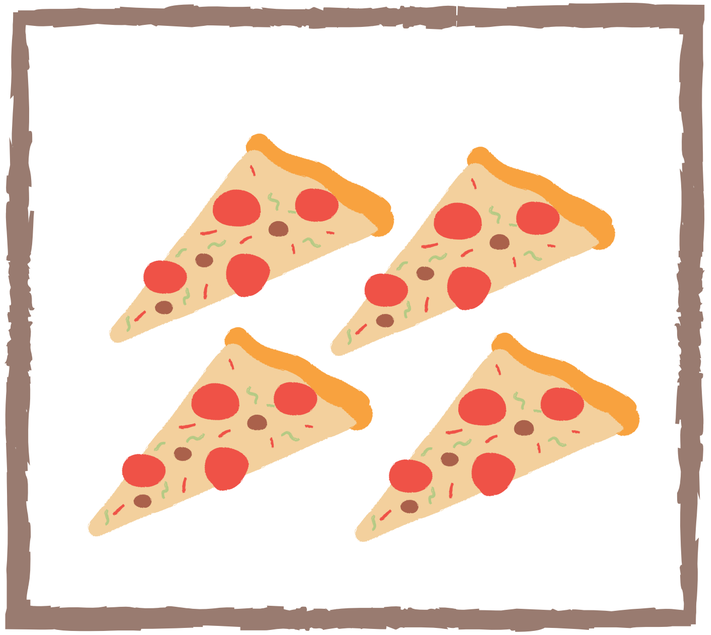

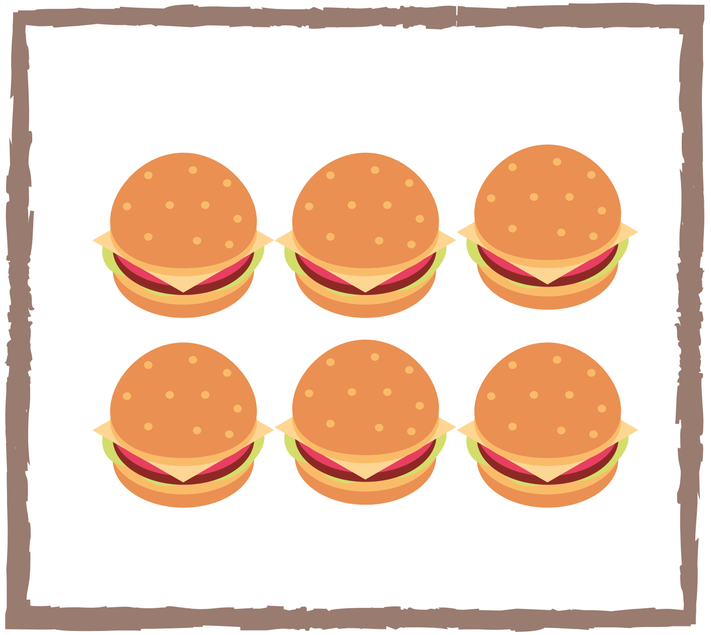

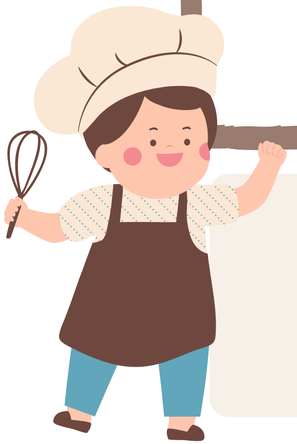

@TMunira_

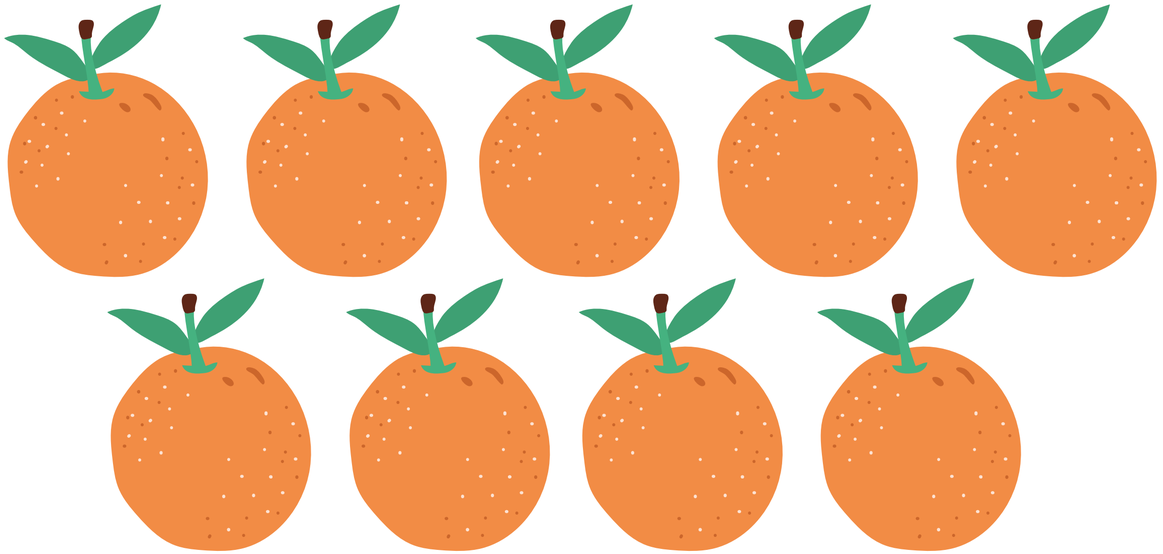

9

@TMunira_

9 9 9

اصل الصورة بالرقم المناسب

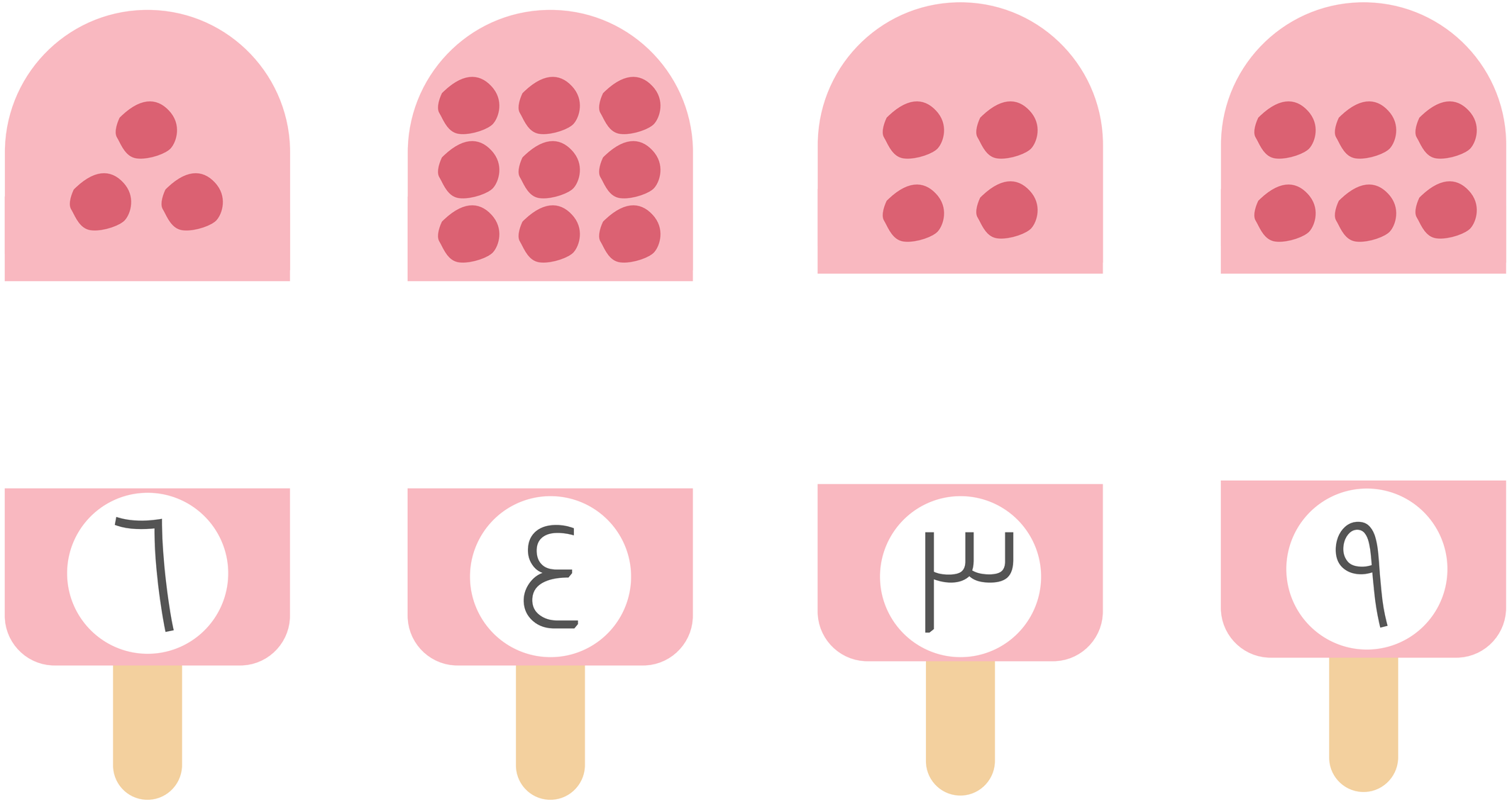

@TMunira_

أكتب الرقم المناسب

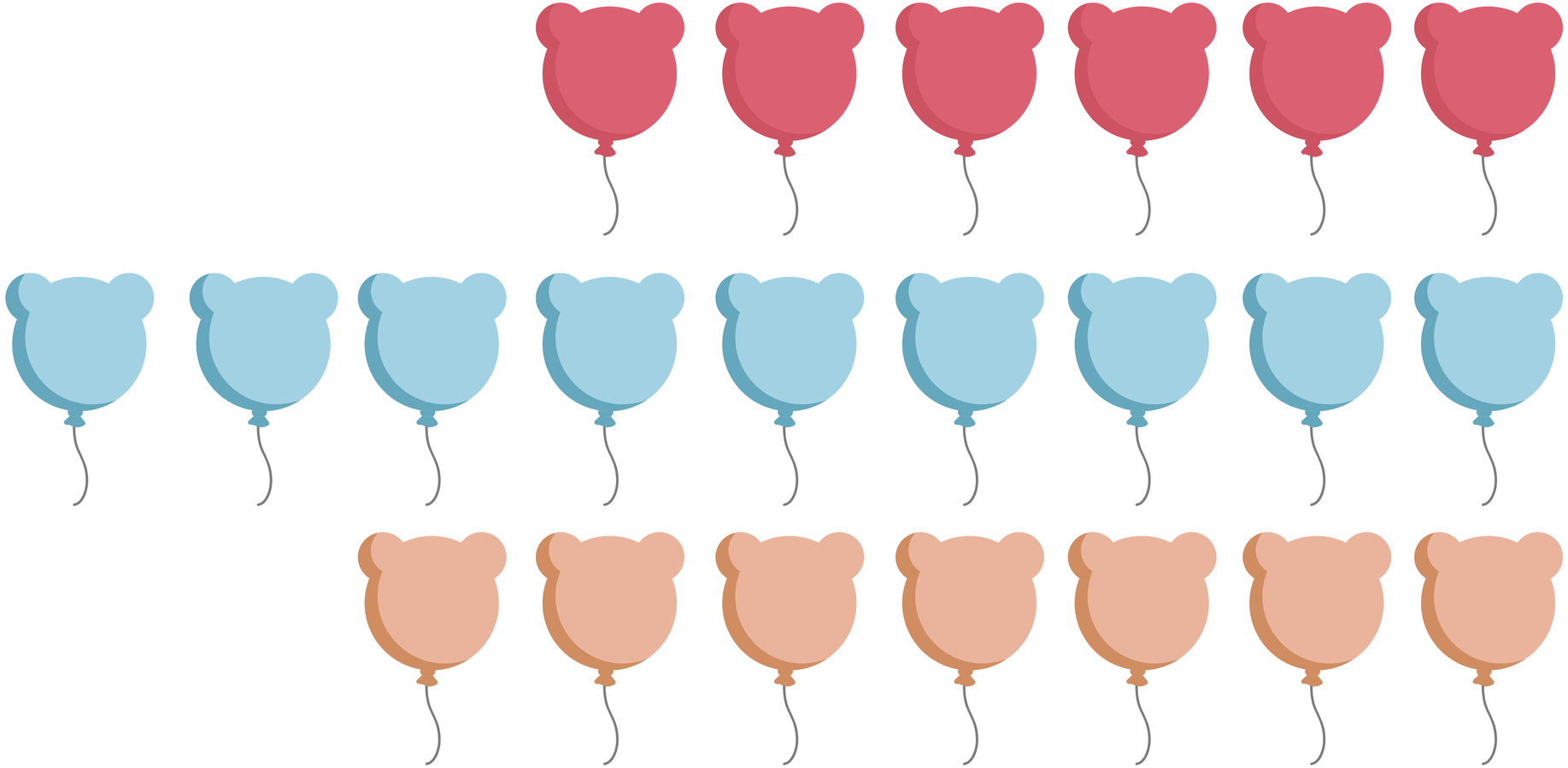

@TMunira_

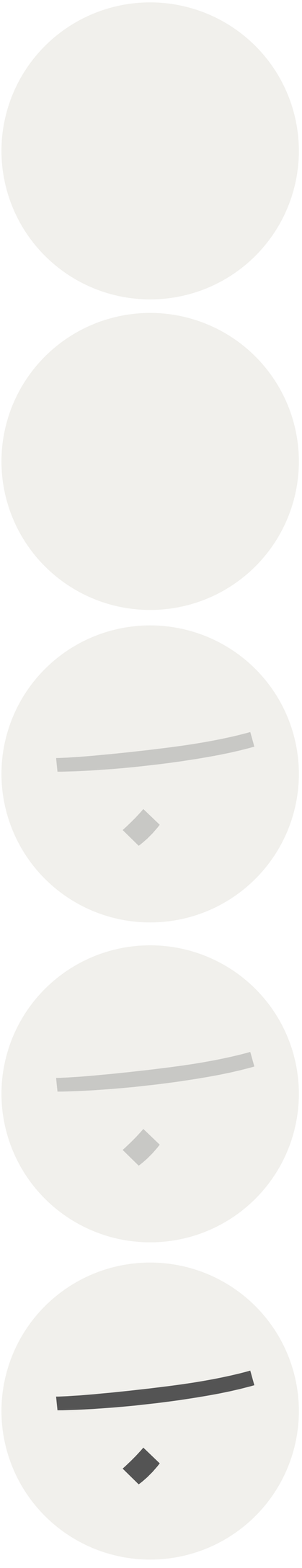

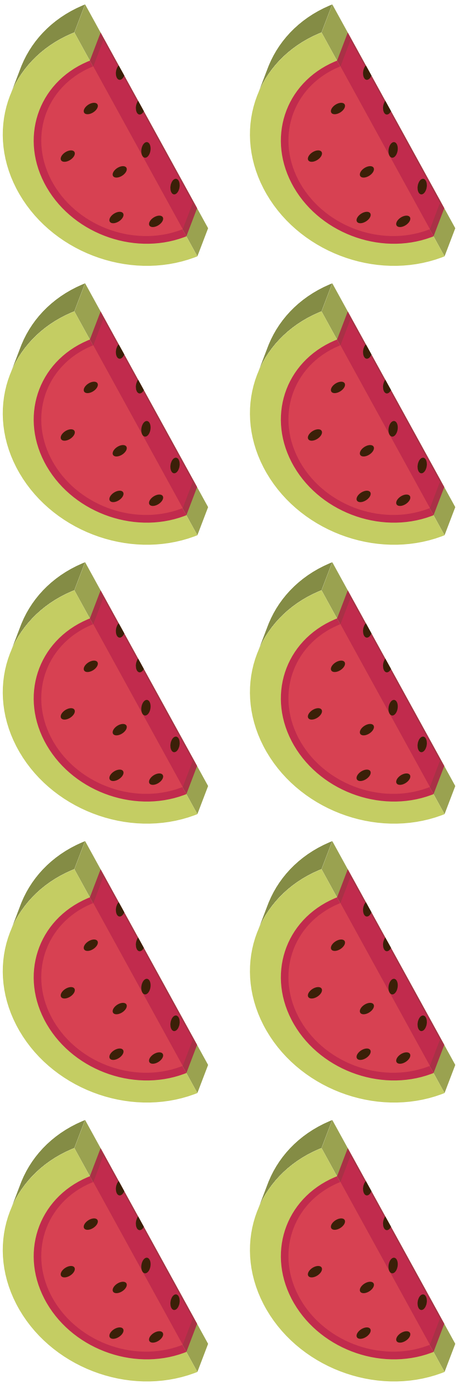

@TMunira_

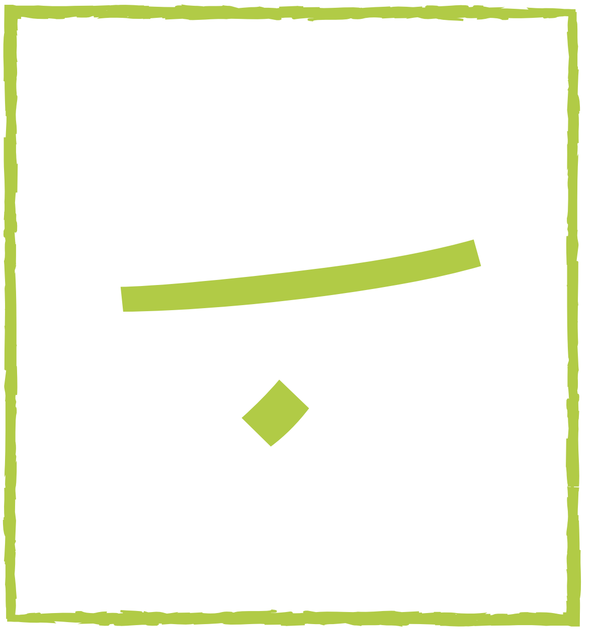

اضع علامة ✔ أسفل المجموعة الأكثر عناصر

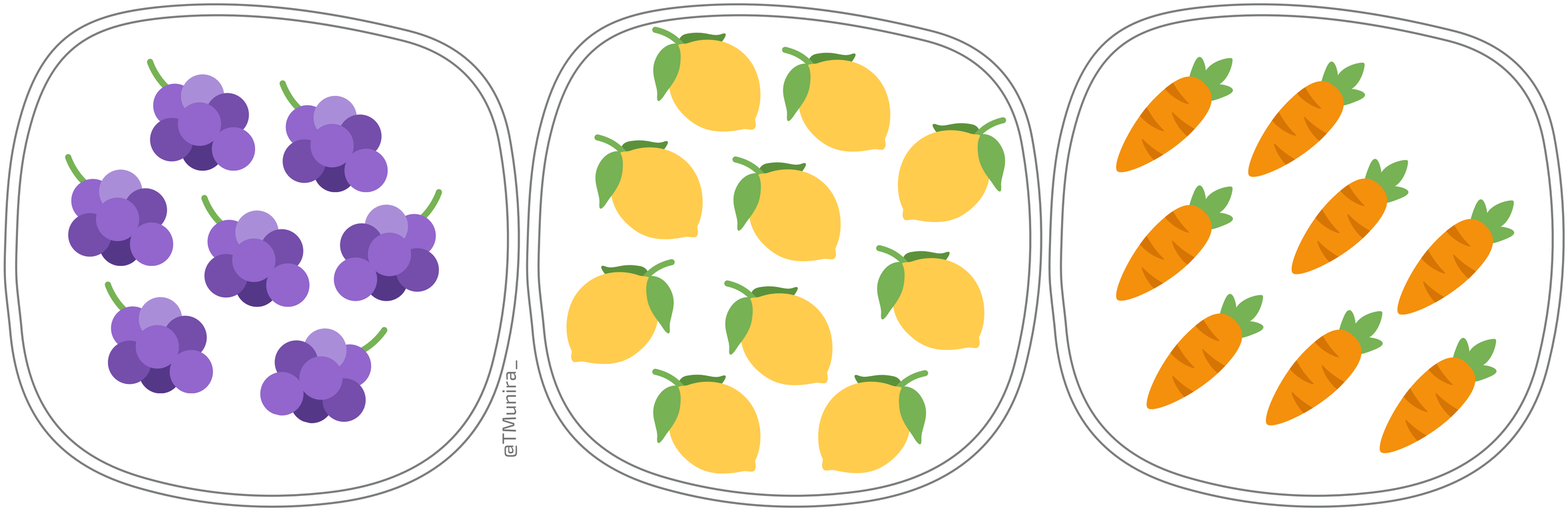

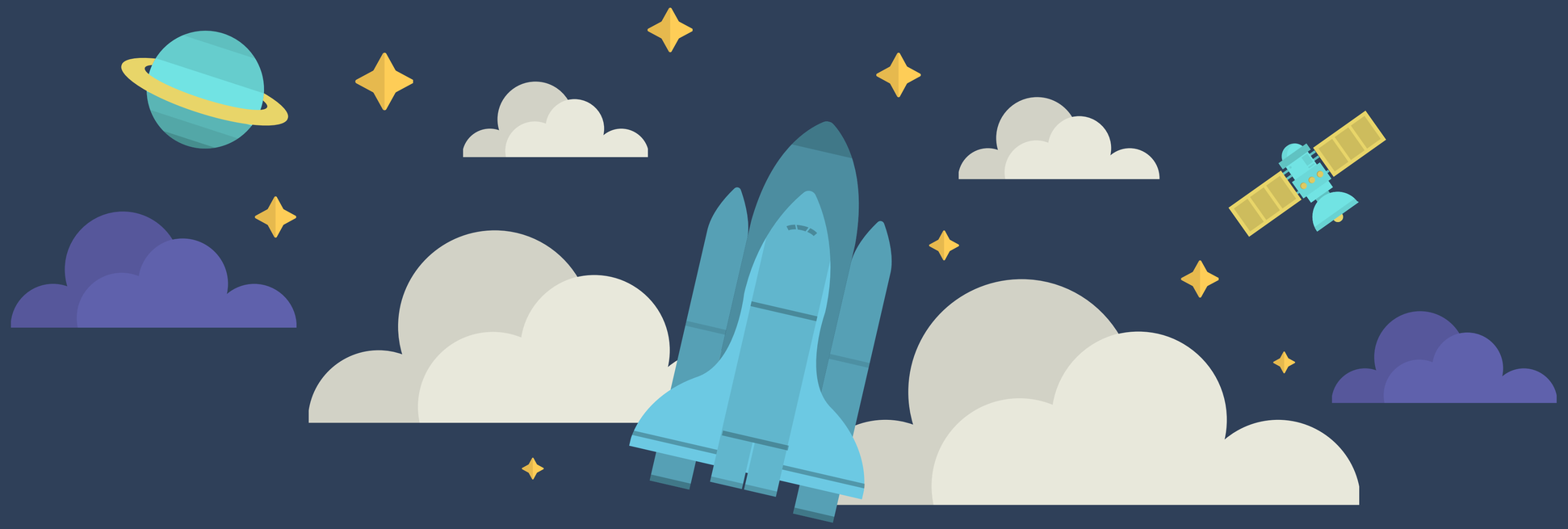

كم اصبعاً نملك في ايدينا ؟

اعداد وتصميم:

أ.منيرة فهد @TMunira_