الفصل ٤

اَلأَعْدادُ حَتَّى ١٠

حلول
منصة مدرسية تعليمية

التهيئة

١ الأَعْدادُ ٦ ، ٧ ، ٨

٢ قِراءَةُ الأَعْدادِ ٦ ، ٧ ، ٨ ، وكِتابَتُها

٣ اَلْعَدَدانِ ٩ ، ١٠

٤ قِراءَةُ الْعَدَدَيْنِ ٩ ، ١٠ ، وَكِتابَتُهُما

٥ أحلّ المسألة

٦ مُقارَنَةُ الأَعْدادِ حَتّى ١٠

٧ تَرْتيبُ الأَعْدادِ حَتّى ١٠

٨ العَدَدُ التَّرْتيبيُّ

حلول
منصة مدرسية تعليمية

التهيئة

١

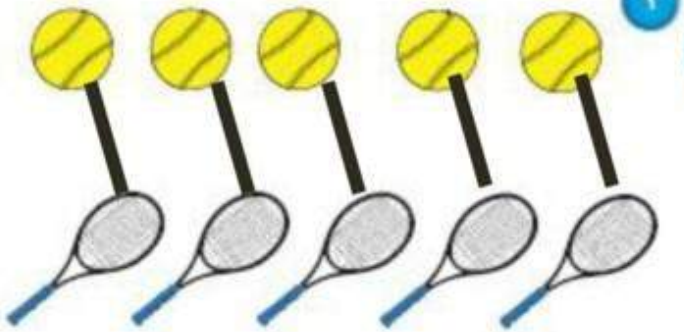

٢

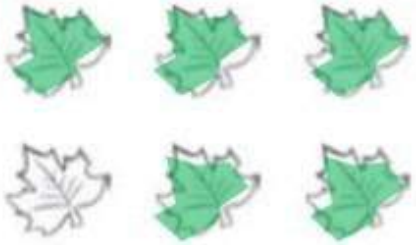

٣

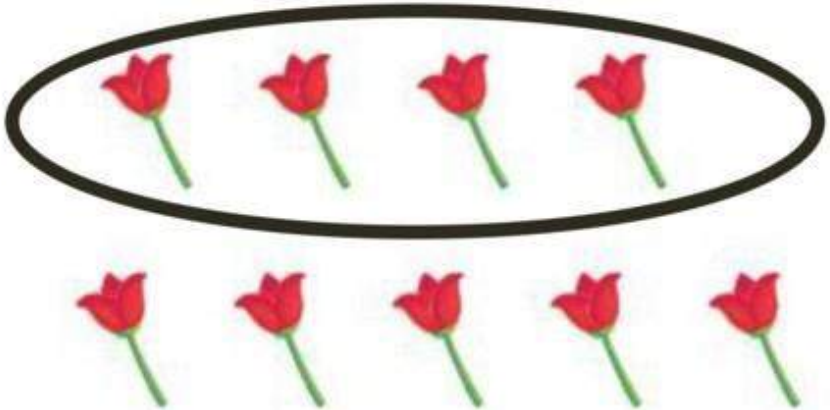

٤

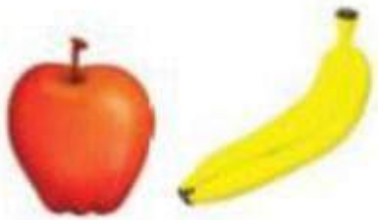

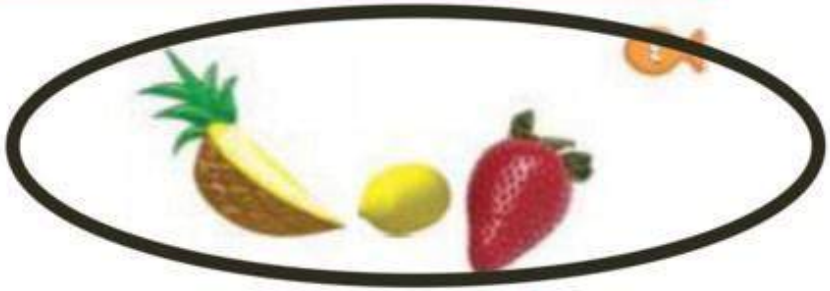

٢

٣

حول
منصة مدرسية تعليمية

١ الأَعْدادُ ٦ ، ٧ ، ٨

١

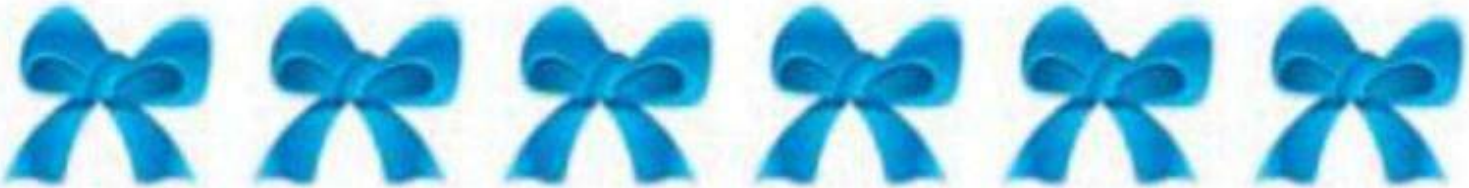

٦

٢

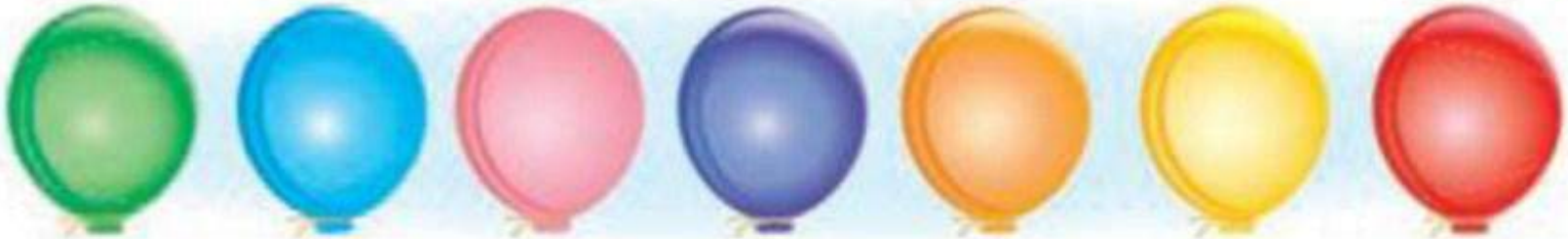

٧

٣

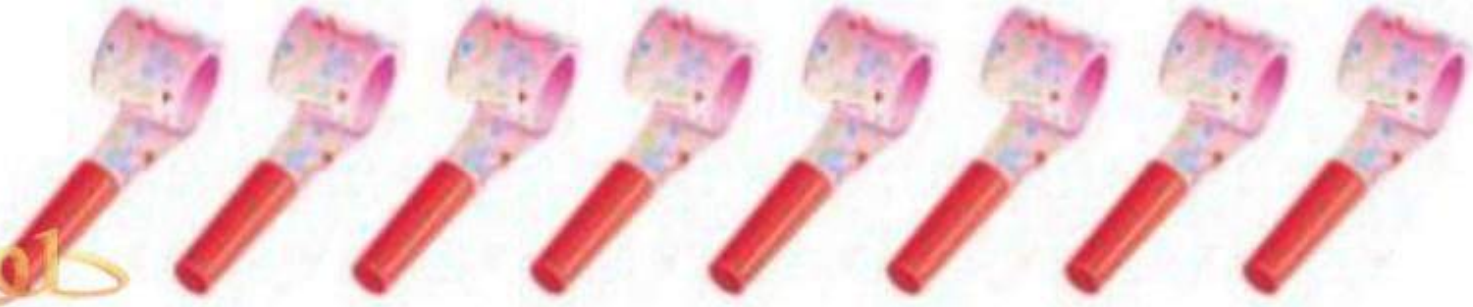

٨

حلول
منصة مدرسية تعليمية

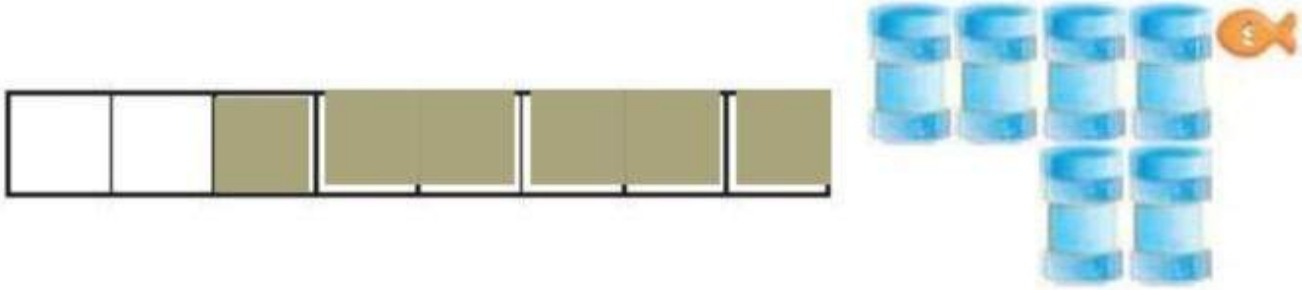

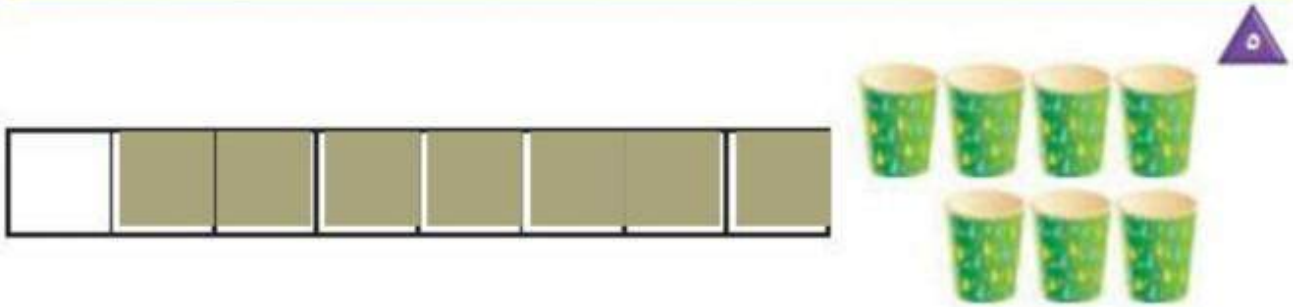

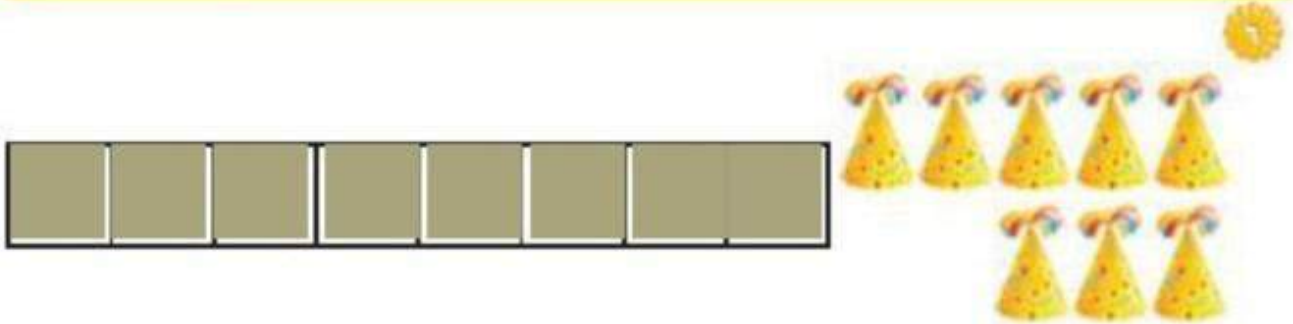

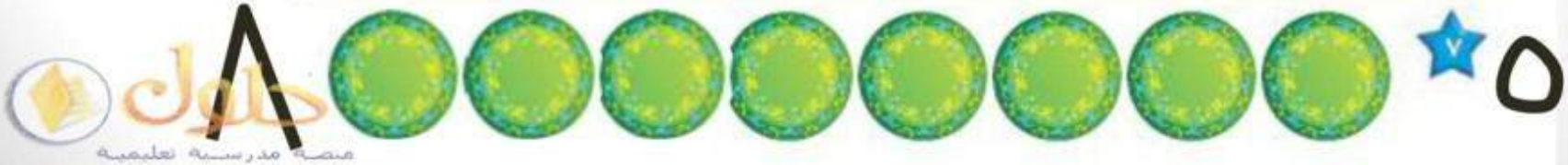

حلول
منصة مدرسية تعليمية

٢ قِراءَةُ الأَعْدادِ ٦ ، ٧ ، ٨ ، وكِتابَتُها

١

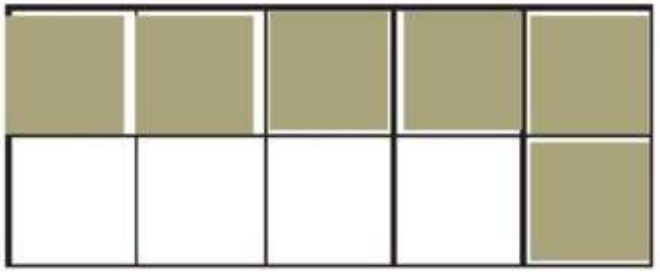

٦ ٦ ٦ ٦

٢

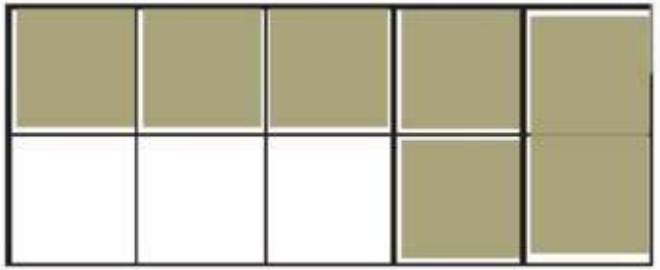

٧ ٧ ٧ ٧

٣

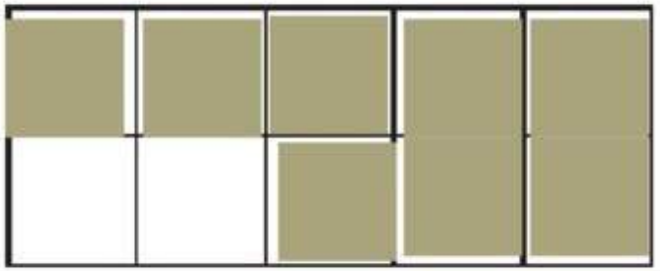

٨ ٨ ٨ ٨

حلول
منصة مدرسية تعليمية

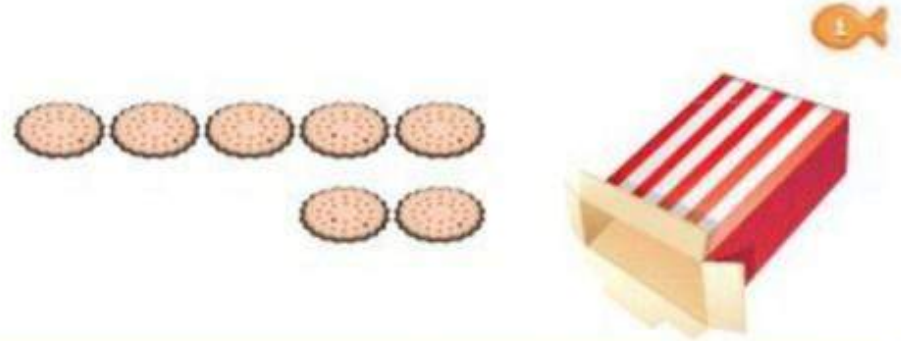

٧

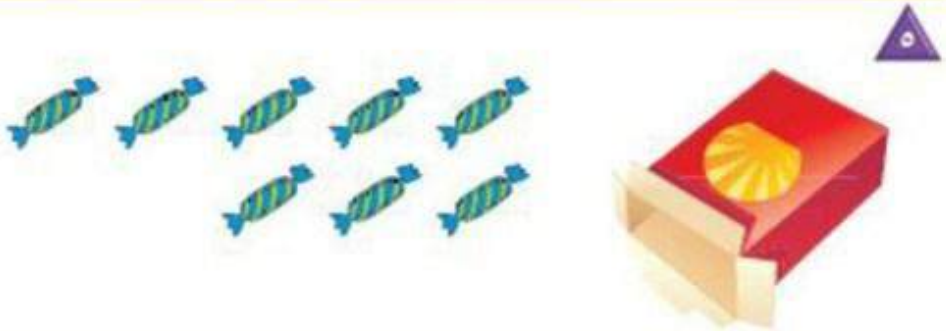

٨

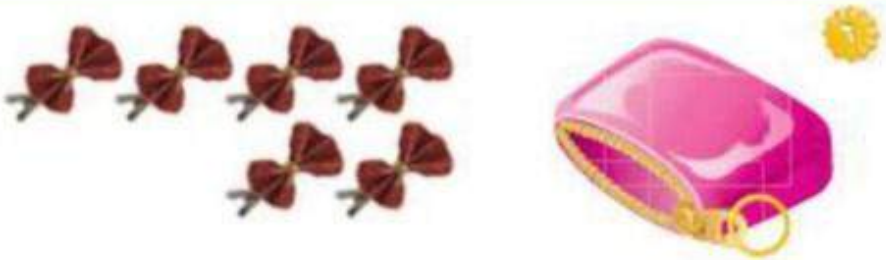

٦

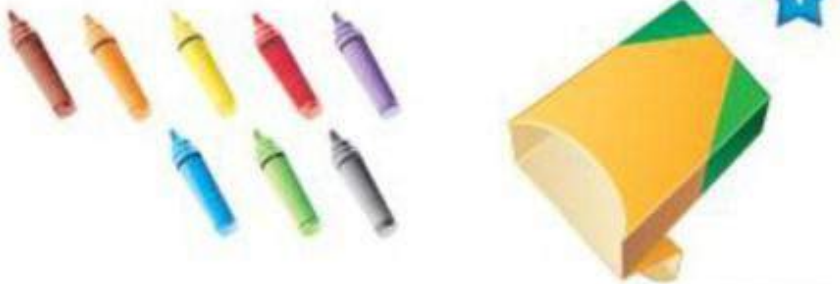

٨

حلول
منصة مدرسية تعليمية

٣ اَلْعَدَدانِ ٩ ، ١٠

١

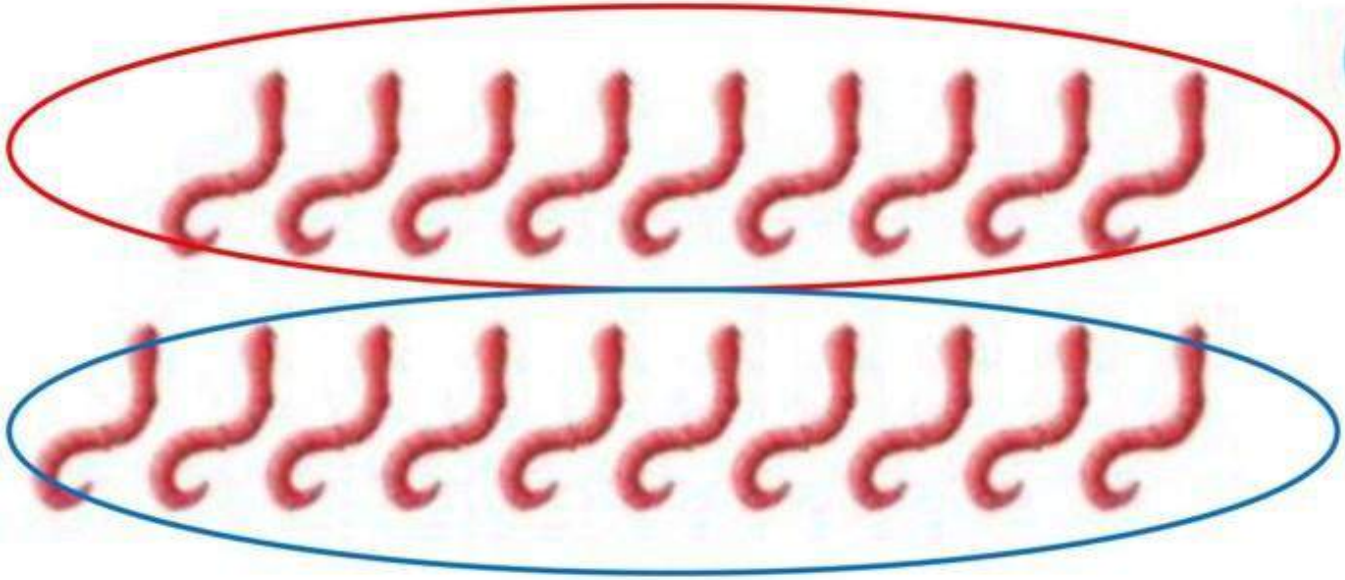

٢

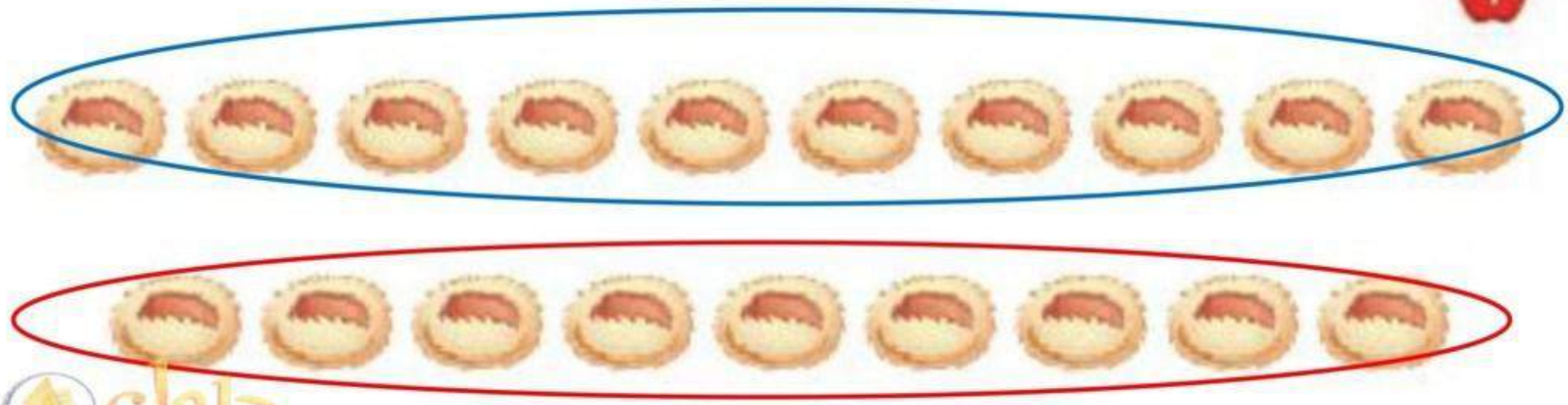

حلول
منصة مدرسية تعليمية

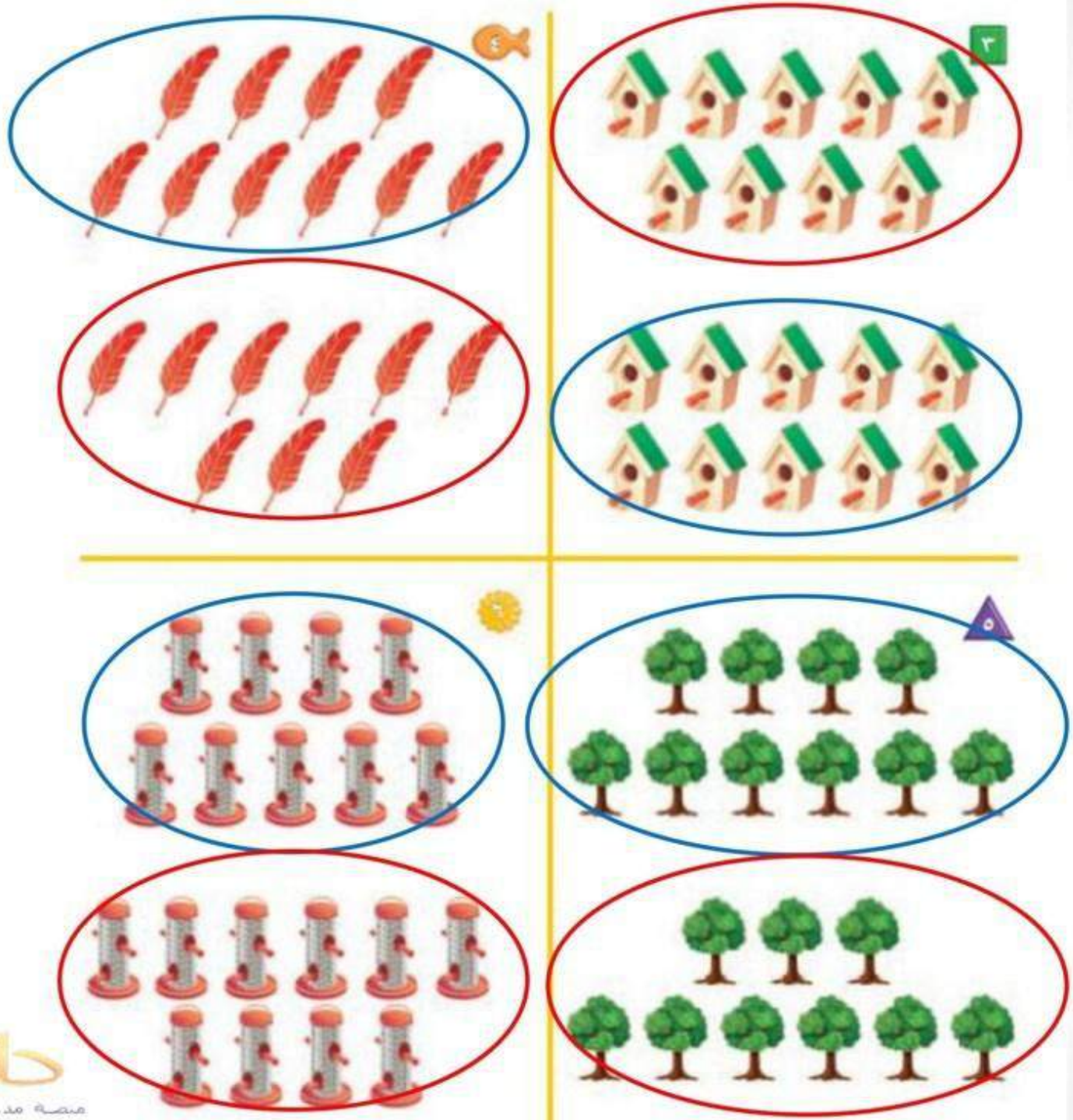

حلول
منصة مدرسية تعليمية

٤ قِراءَةُ الْعَدَدَيْنِ ٩ ، ١٠، وَكِتابَتُهُما

١

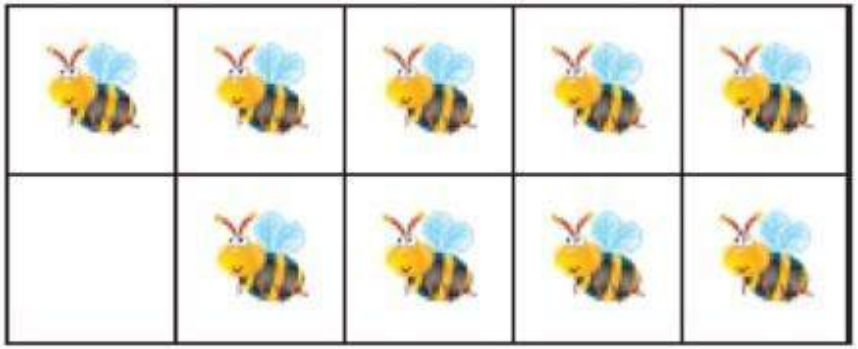

٩	٩	٩	٩

٢

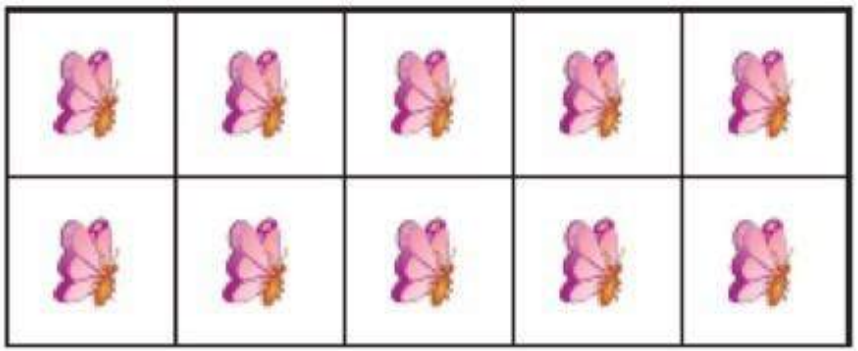

١٠	١٠	١٠	١٠

حلول
منصة مدرسية تعليمية

٣

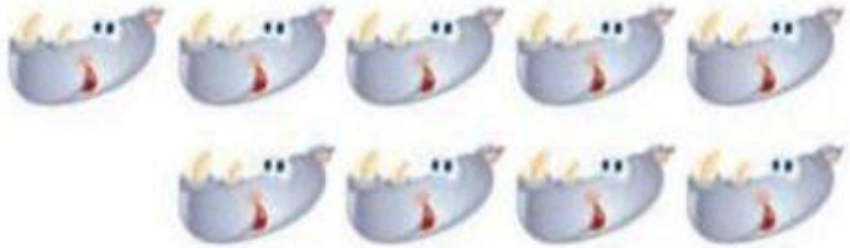

٩

٤

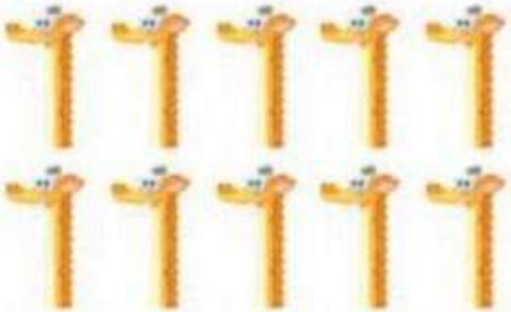

١٠

٥

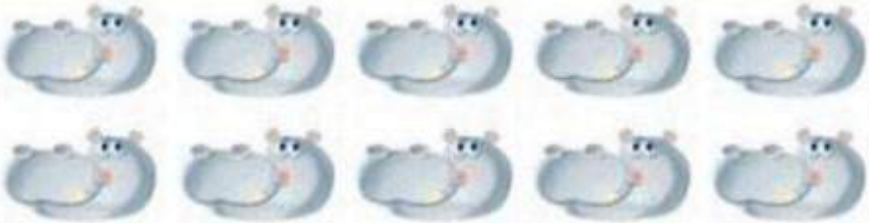

١٠

٦

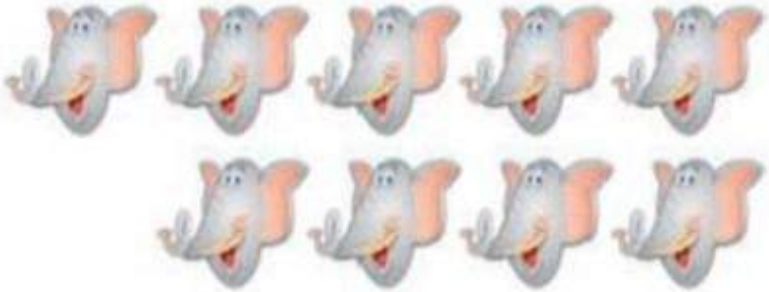

٩

حلول
منصة مدرسية تعليمية

٥

أحلُّ المسألةَ

أَرْسُمُ صُورَةً

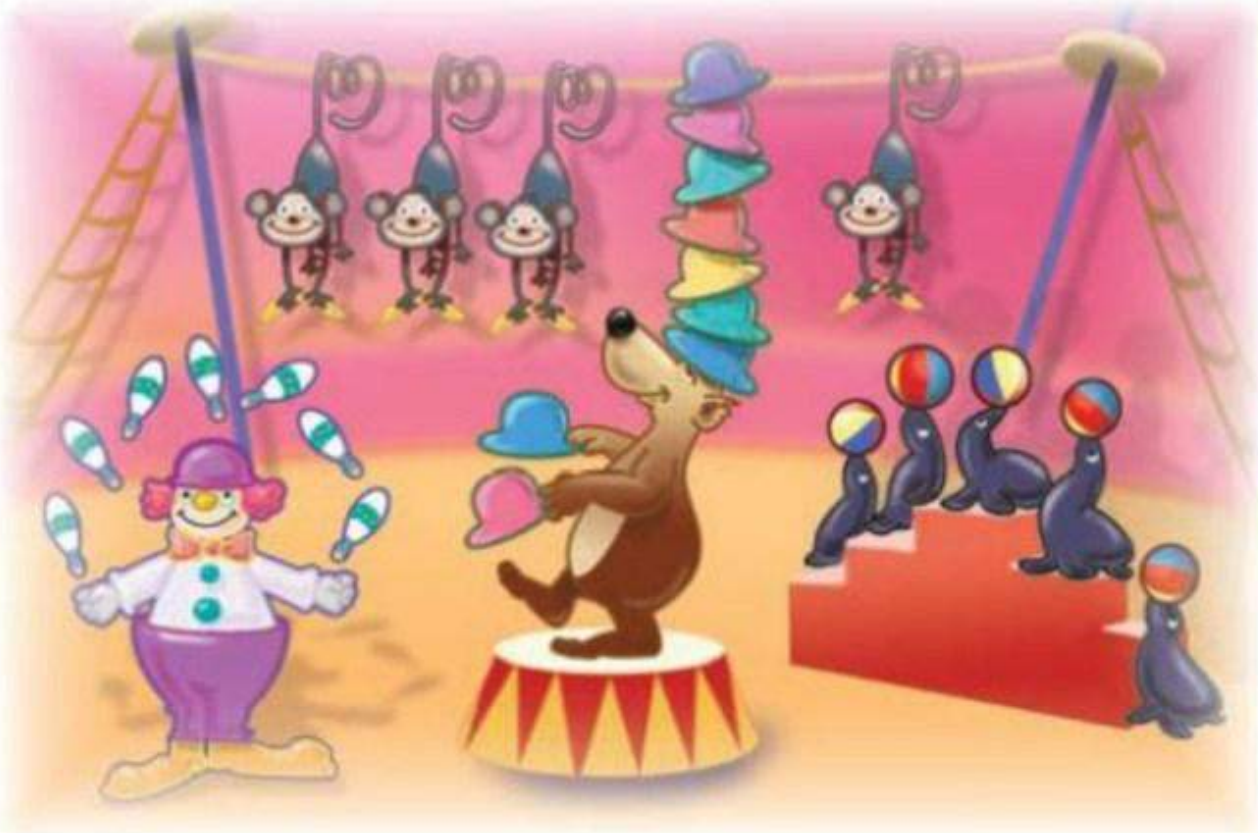

١

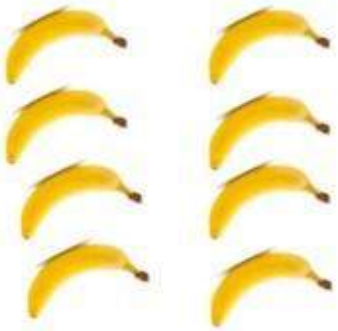

٨

٢

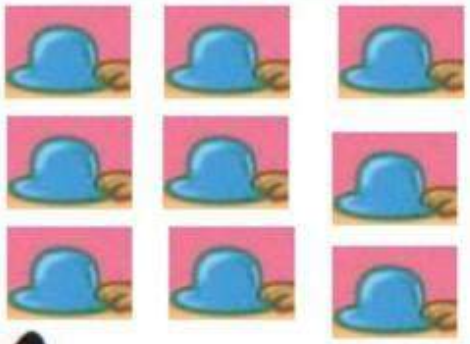

٩

حلول
منصة مدرسية تعليمية

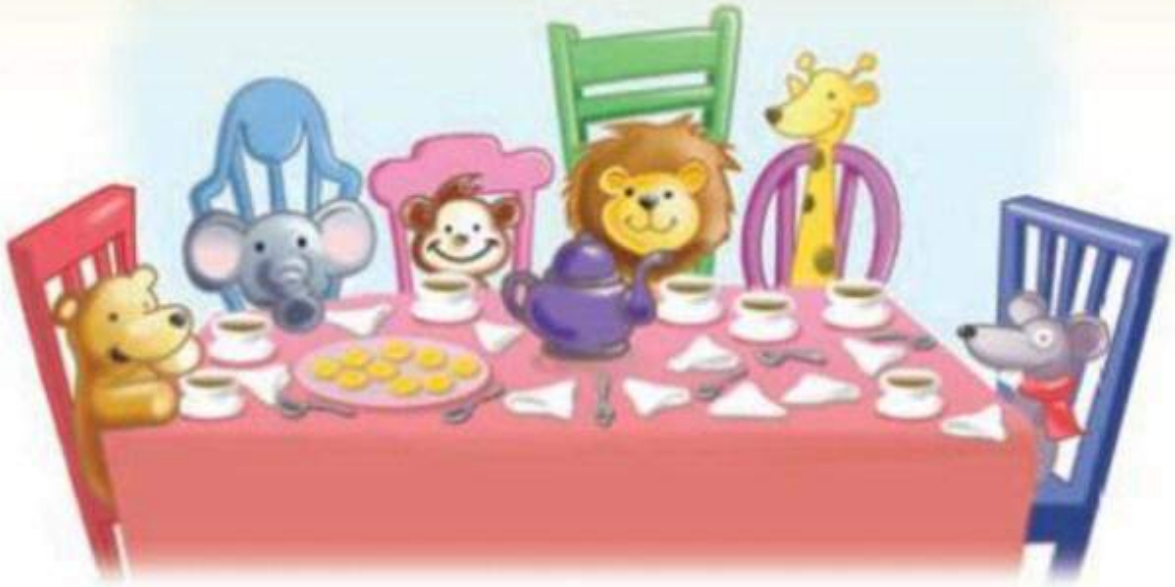

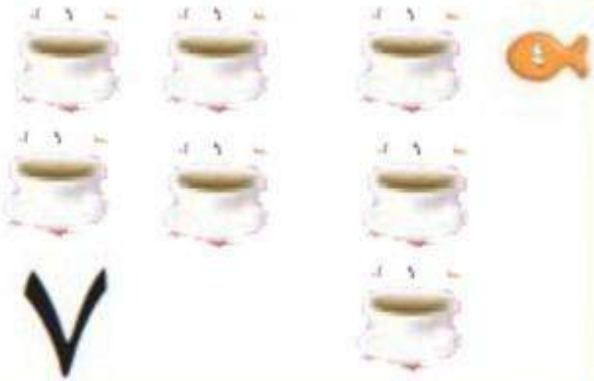

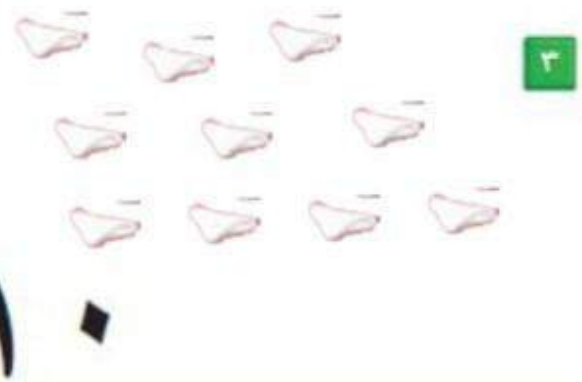

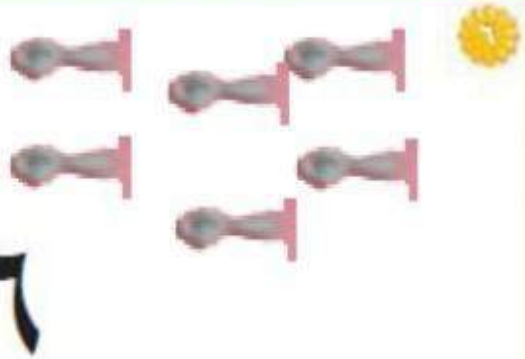

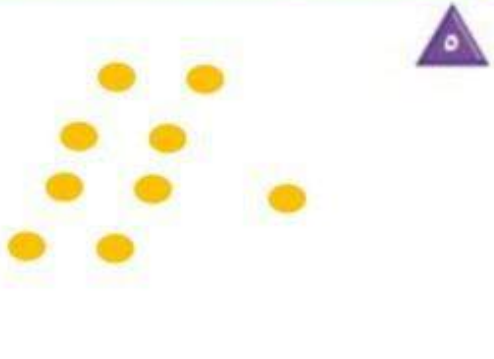

حلول
منصة مدرسية تعليمية

٦ مُقارَنَةُ الأَعْدادِ حَتّى ١٠

١

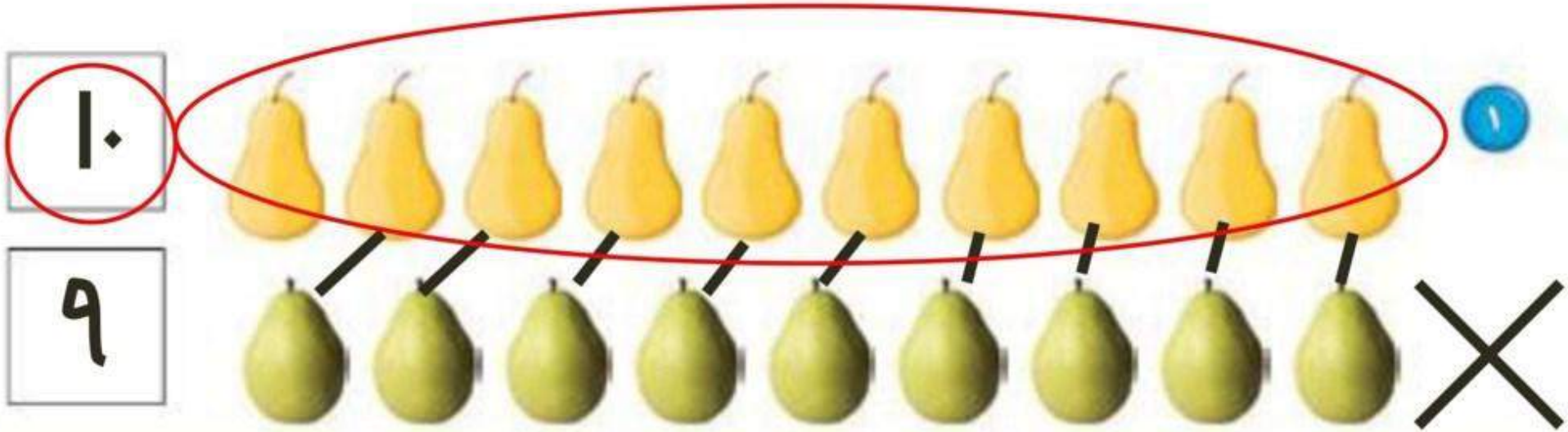

٢

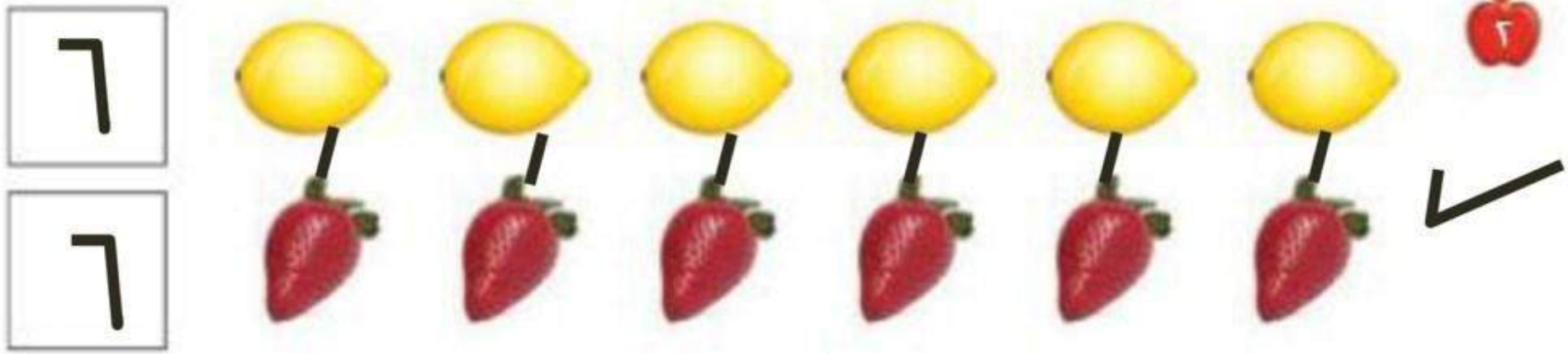

حلول
منصة مدرسية تعليمية

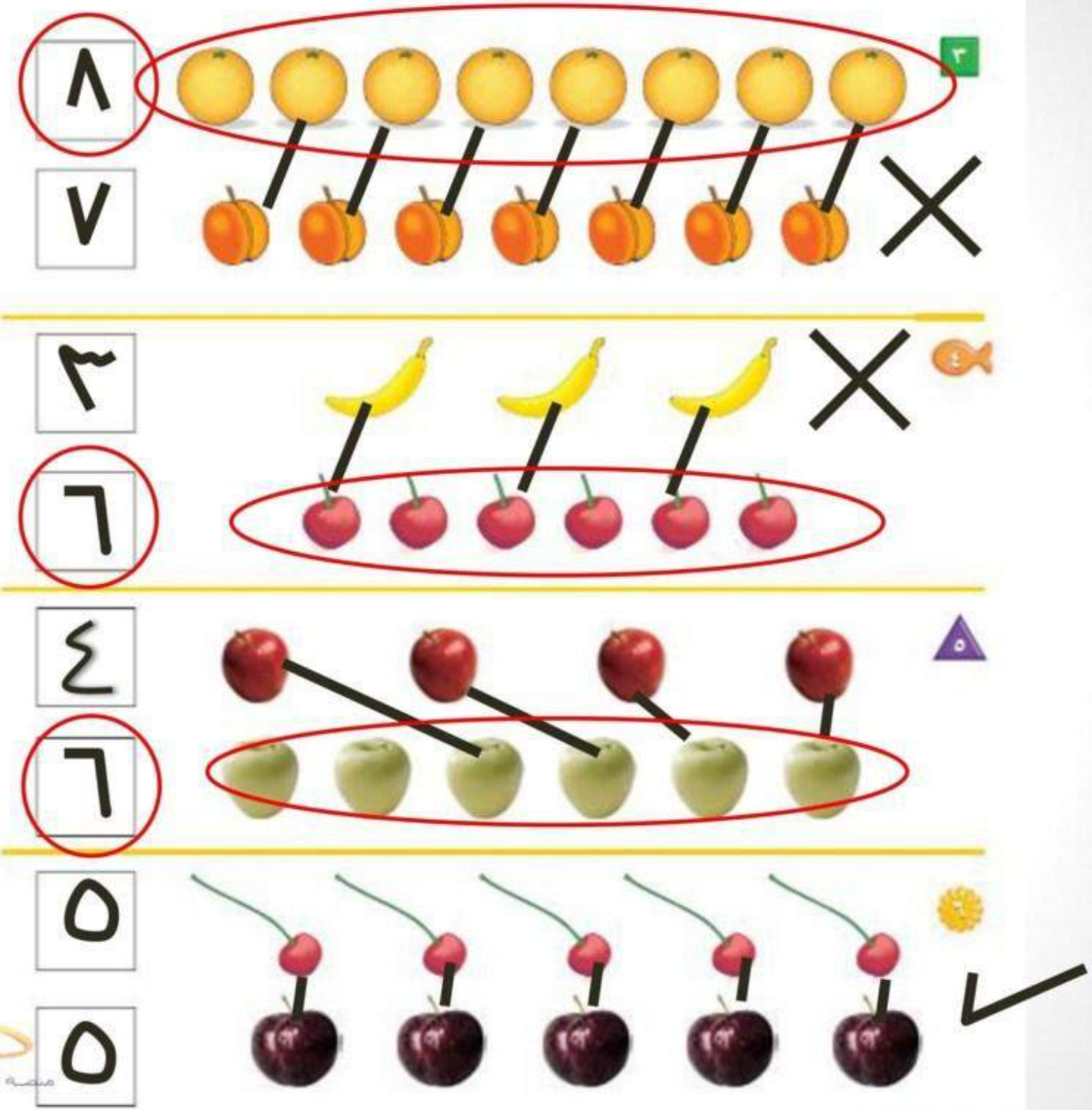

حلول
منصة مدرسية تعليمية

٧ تَرْتيبُ الأَعْدادِ حَتّى ١٠

١

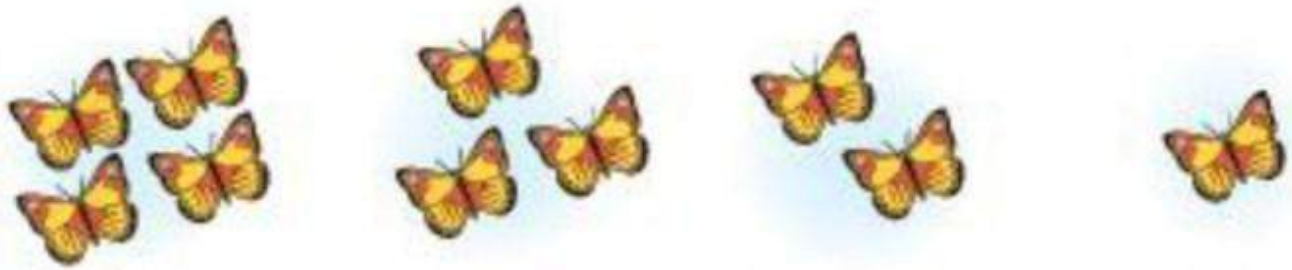

٠	١	٢	٣	٤

٢

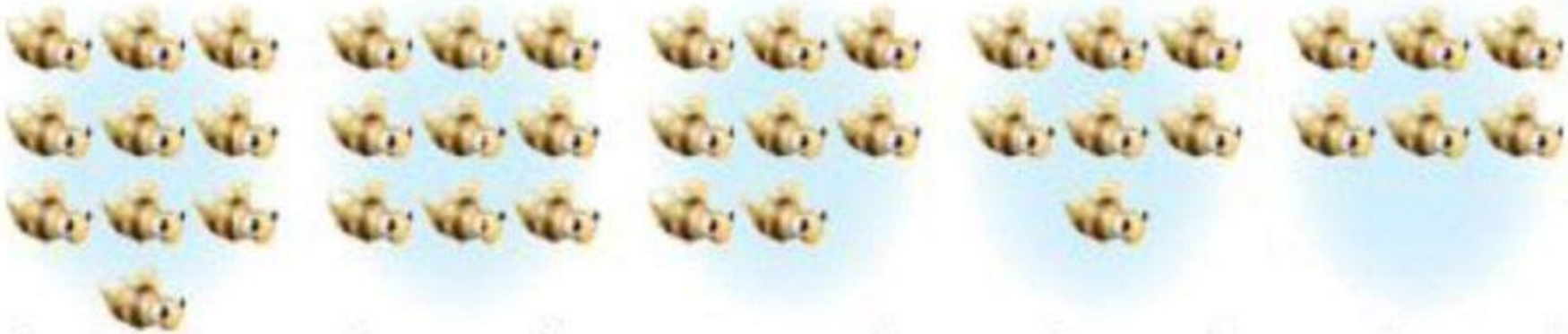

٦	٧	٨	٩	١٠

حلول
منصة مدرسية تعليمية

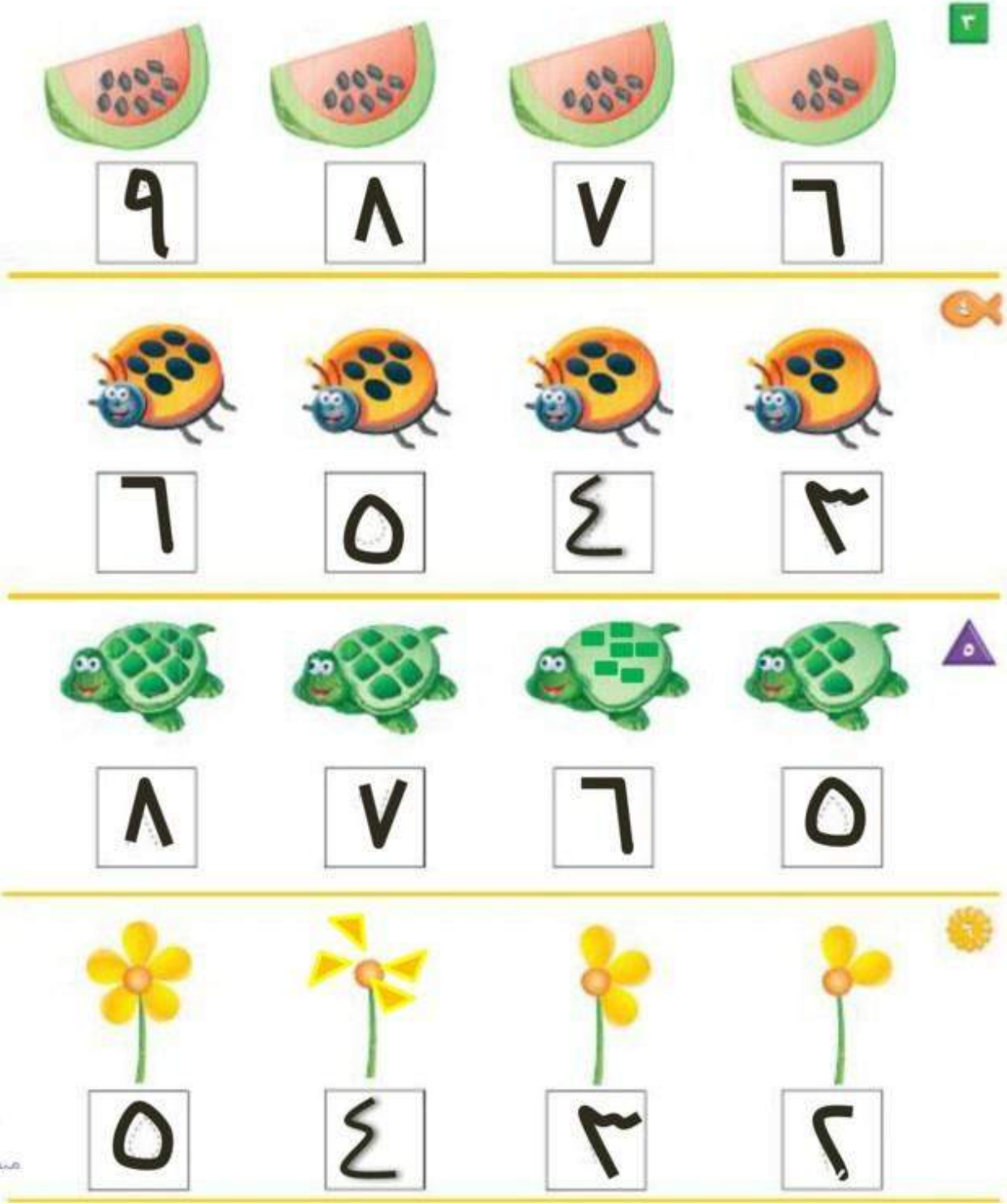

حلول
منصة مدرسية تعليمية

٨ العَدَدُ التَّرْتيبيُّ

١

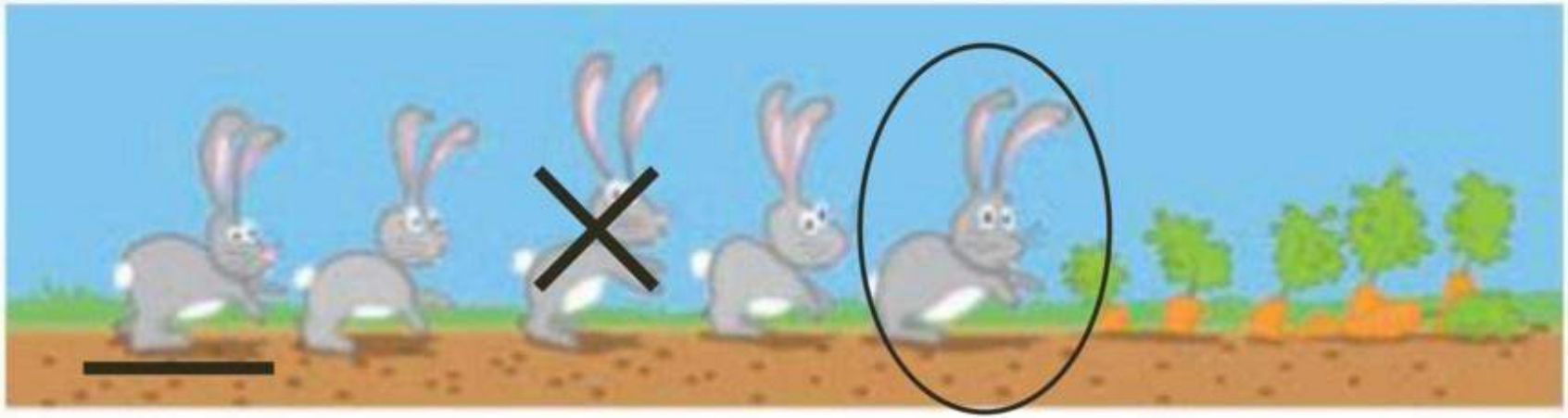

٢

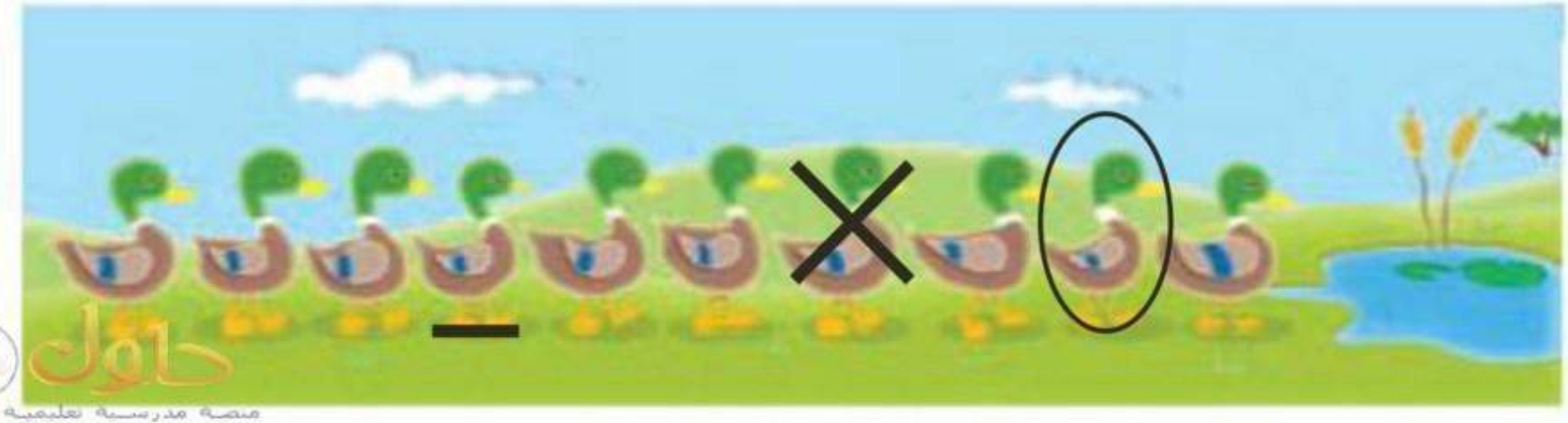

حاول
منصة مدرسية تعليمية

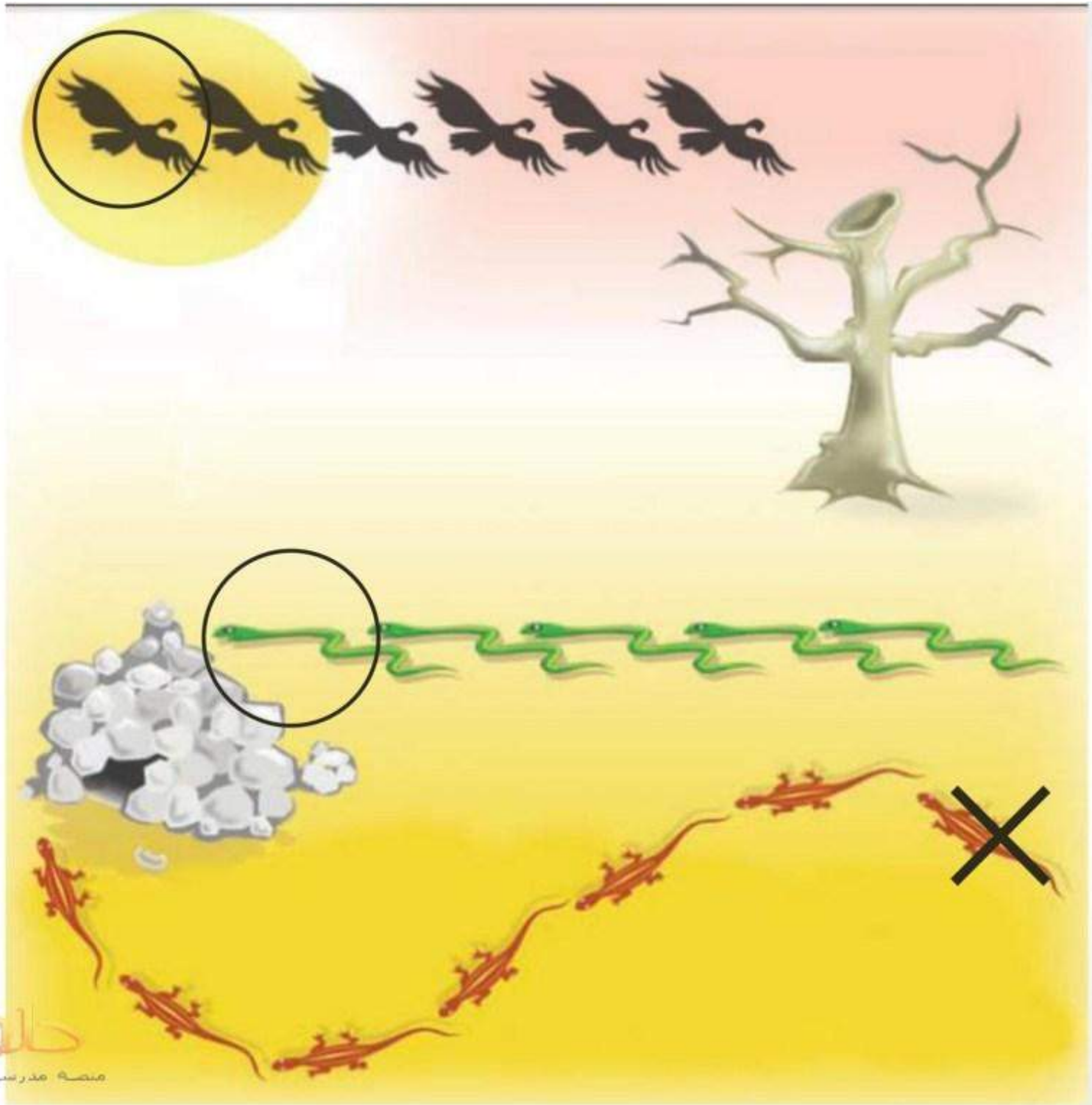

حلول
منصة مدرسية تعليمية

الفَصْلُ

٥ الأَعْدادُ حَتّى ٢٠

حلول
منصة مدرسية تعليمية

التهيئة

١ اَلْعَدَدانِ ١١ ، ١٢

٢ الأَعْدادُ ١٣ ، ١٤ ، ١٥

٣ اَلْعَدَدانِ ١٦ ، ١٧

٥ الأَعْدادُ ١٨ ، ١٩ ، ٢٠

٦ مُقارَنَةُ الأَعْدادِ حَتّى ٢٠

٧ تَرْتيبُ الأَعْدادِ حَتّى ٢٠

حلول
منصة مدرسية تعليمية

التهيئة

١

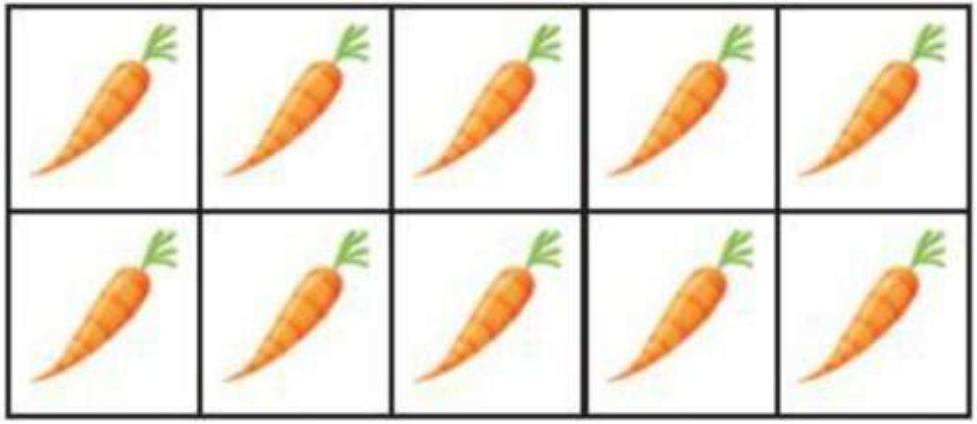

١٠

٢

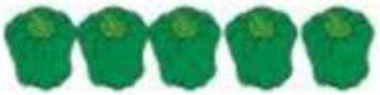

٥

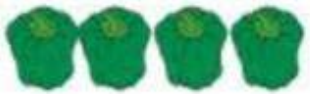

٤

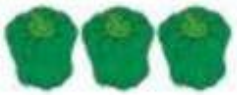

٣

٣

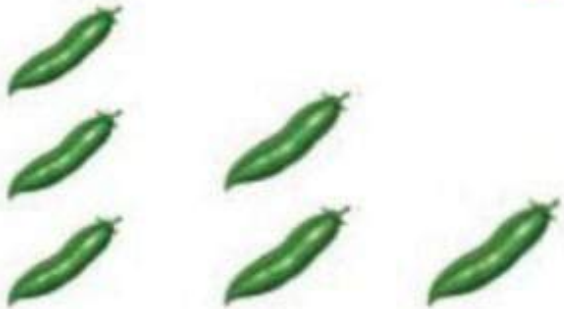

١ ٢ ٣

٤

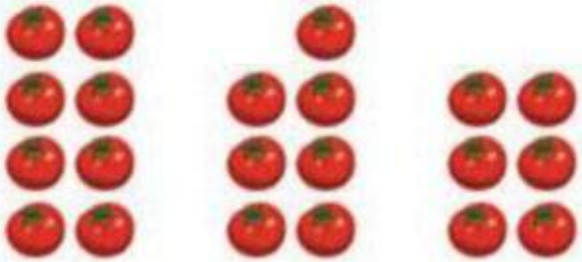

٦ ٧ ٨

حلول
منصة مدرسية تعليمية

١ اَلْعَدَدانِ ١١ ، ١٢

١

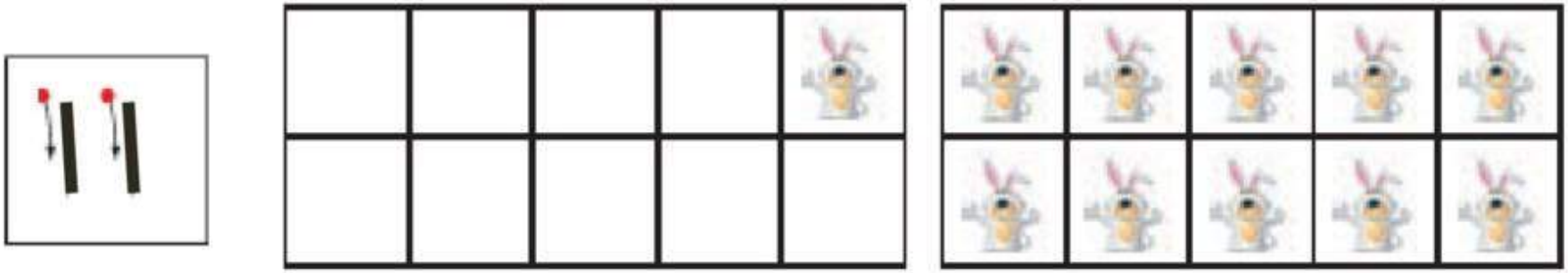

٢

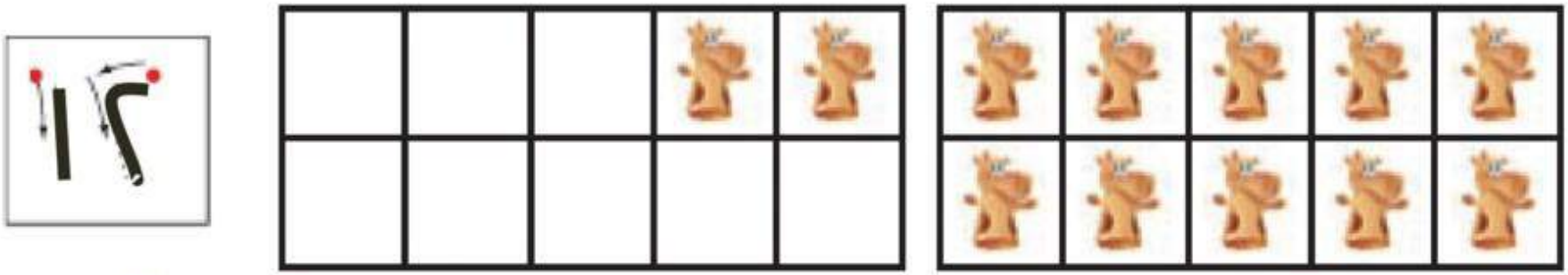

حلول
منصة مدرسية تعليمية

٣

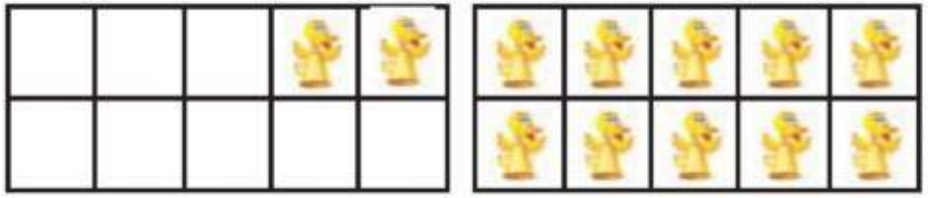

١٢

٤

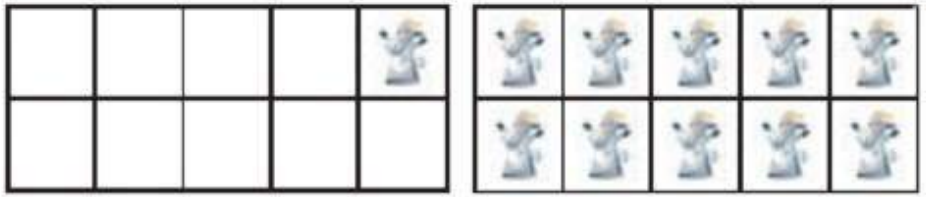

١١

٥

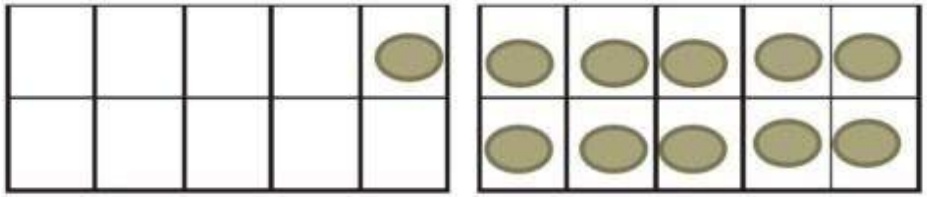

١١

٦

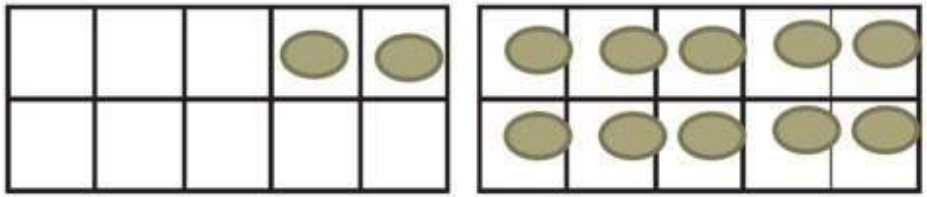

١٢

حلول
منصة مدرسية تعليمية

٢ الأَعْدادُ ١٣ ، ١٤ ، ١٥

١

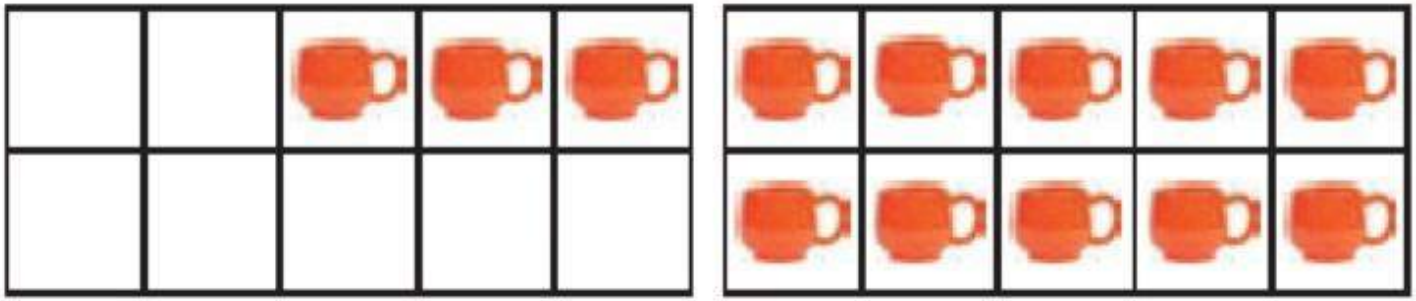

١٣

٢

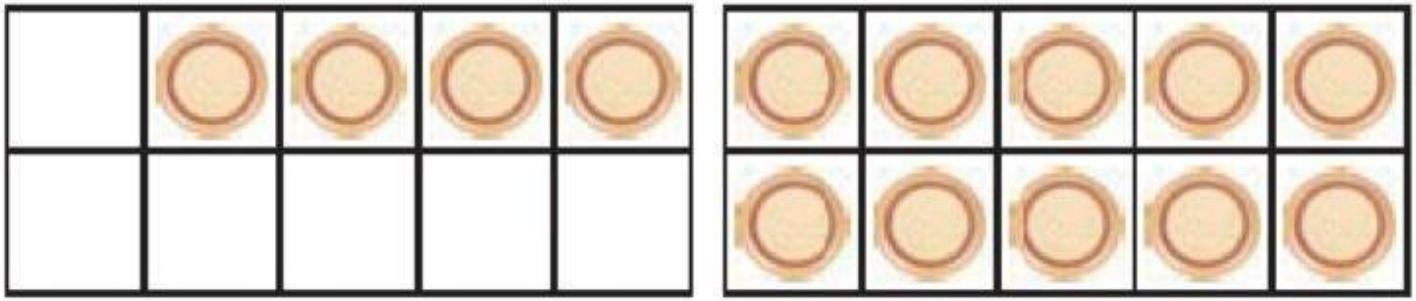

١٤

٣

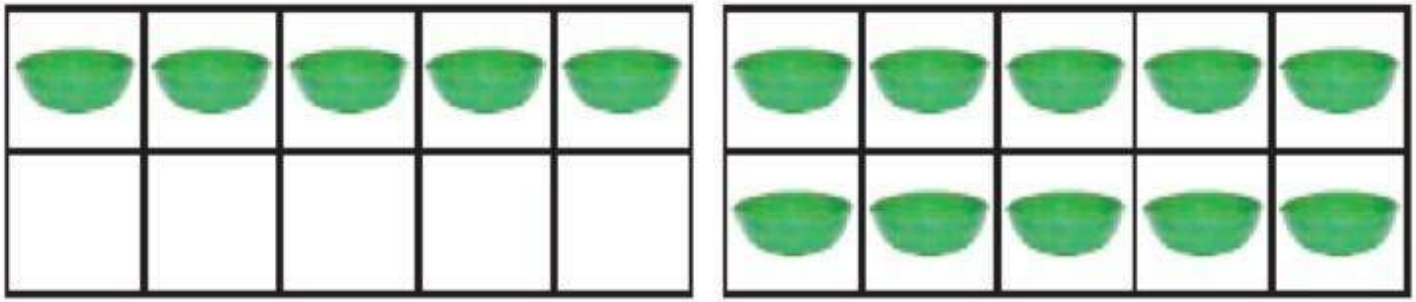

١٥

حلول
منصة مدرسية تعليمية

٤

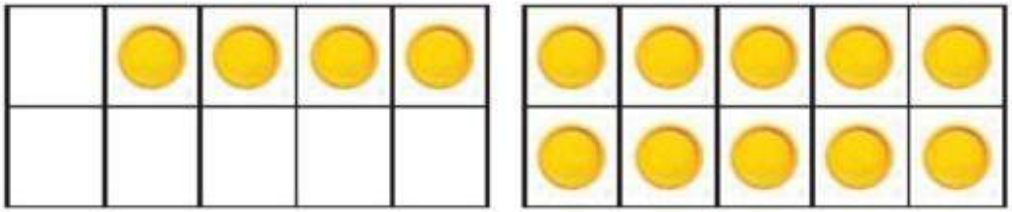

١٤

٥

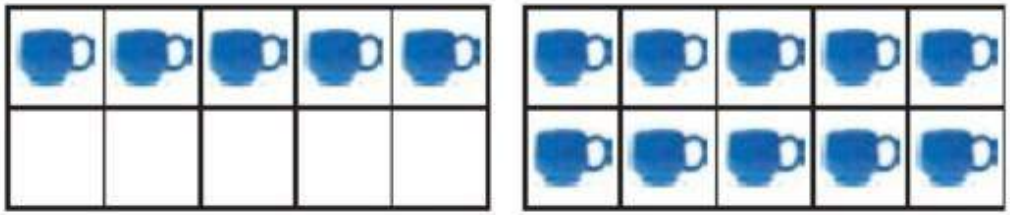

١٥

٦

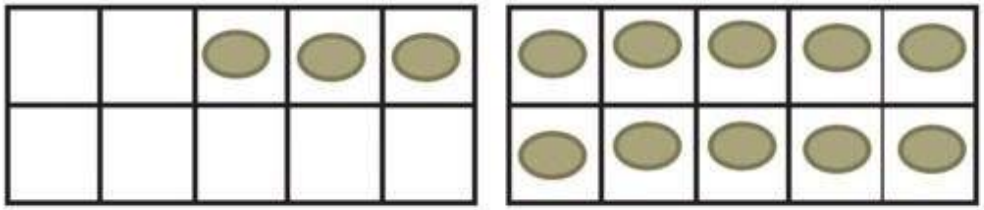

١٣

٧

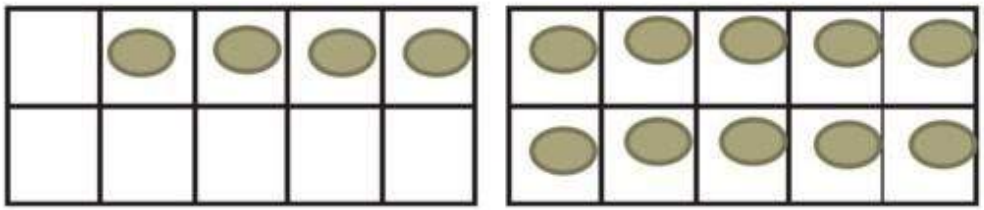

١٤

حلول
منصة مدرسية تعليمية

٣ اَلْعَدَدانِ ١٦ ، ١٧

١

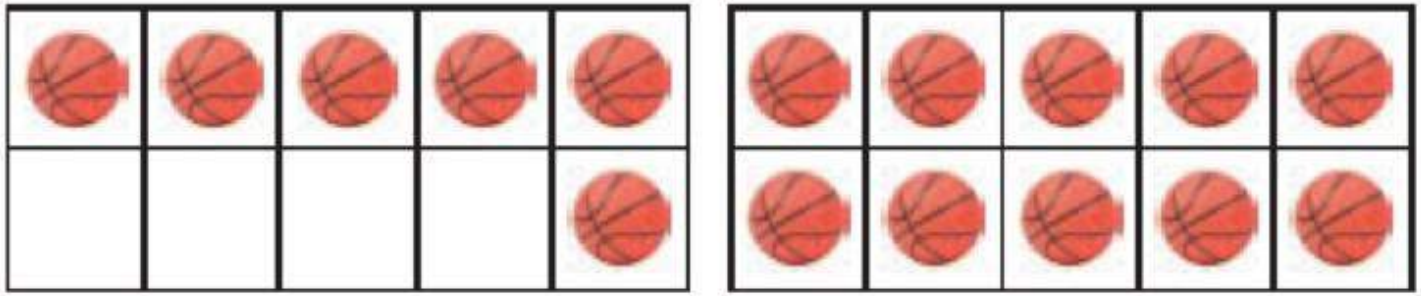

١٦

٢

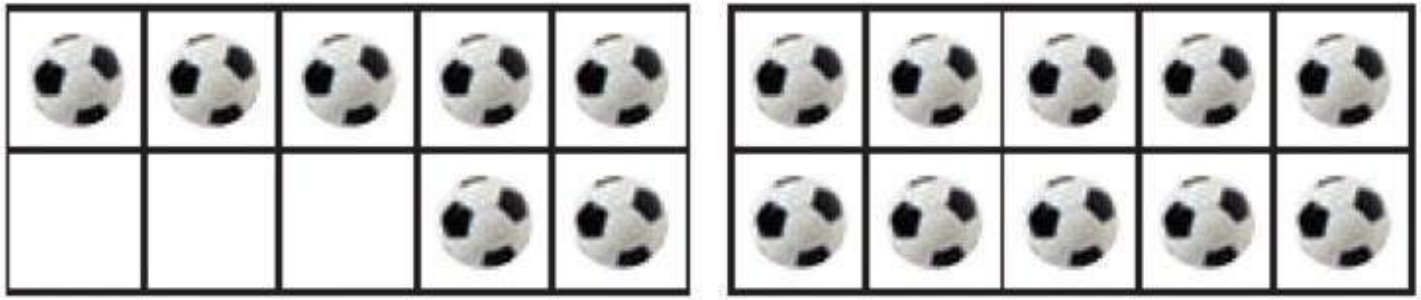

١٧

حلول
منصة مدرسية تعليمية

٣

١٦

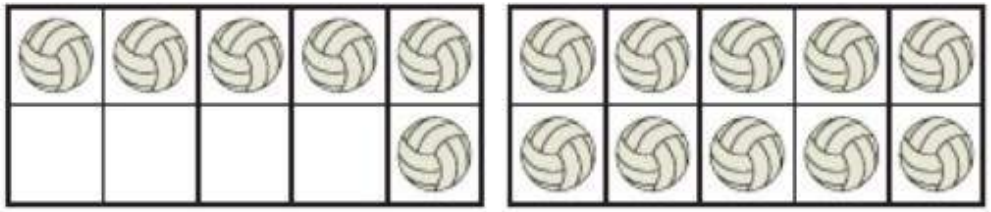

٤

١٧

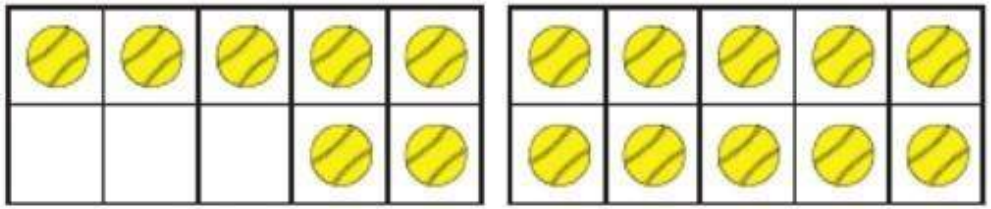

٥

١٦

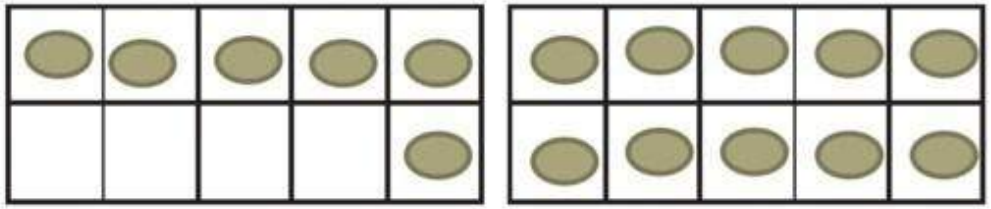

٦

١٧

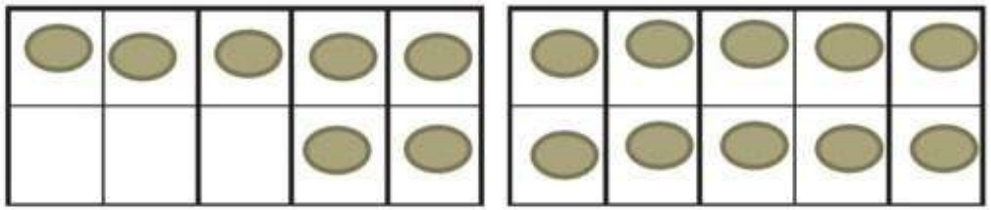

حلول
منصة مدرسية تعليمية

٥ الأَعْدادُ ١٨ ، ١٩ ، ٢٠

١

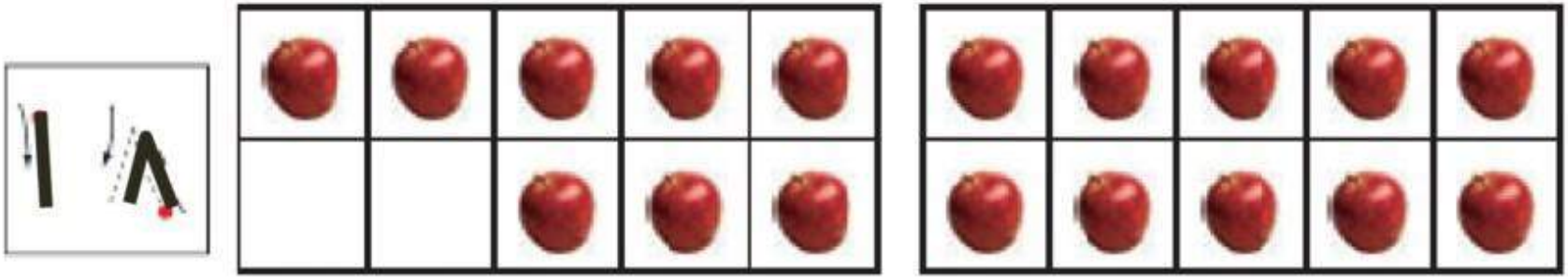

٢

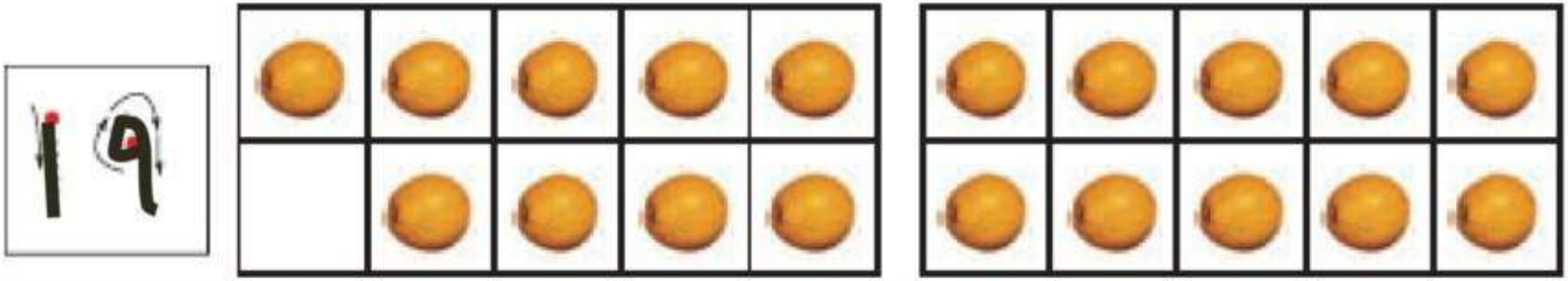

٣

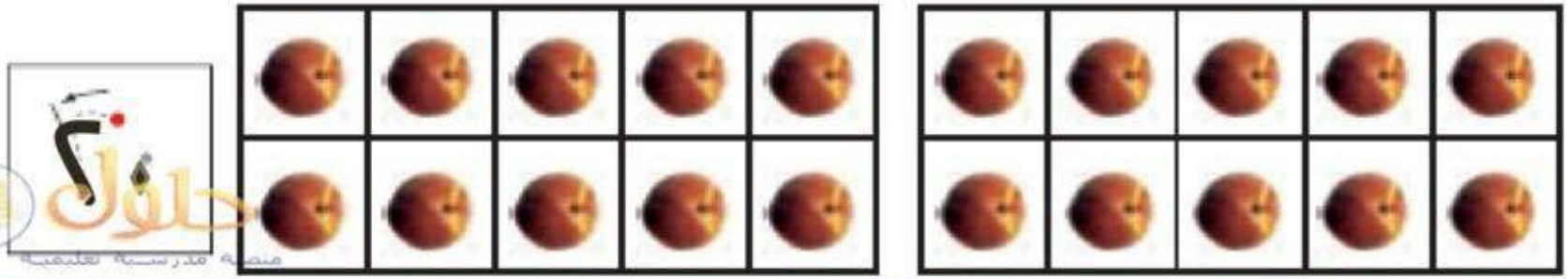

حلول
منصة مدرستي التعليمية

٤

١٩

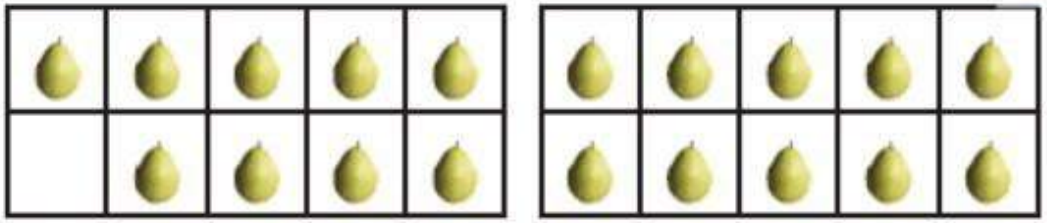

٥

١٨

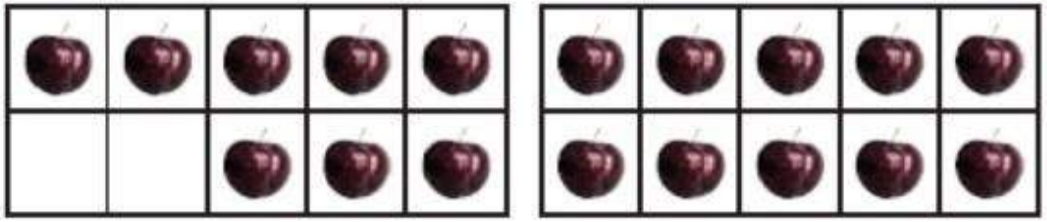

٦

١٩

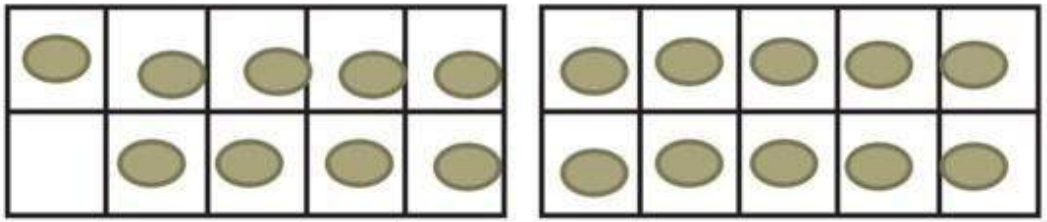

٧

٢٠

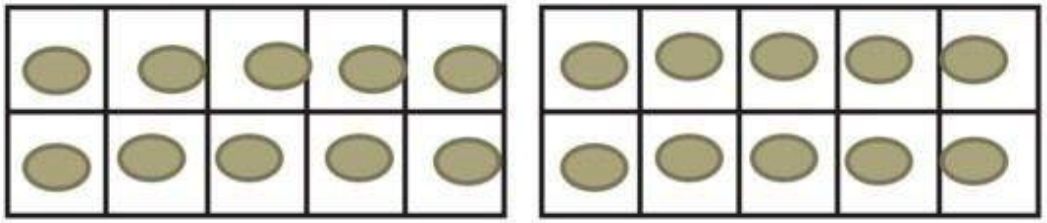

حلول
منصة مدرسية تعليمية

٦ مُقارَنَةُ الأَعْدادِ حَتّى ٢٠

١

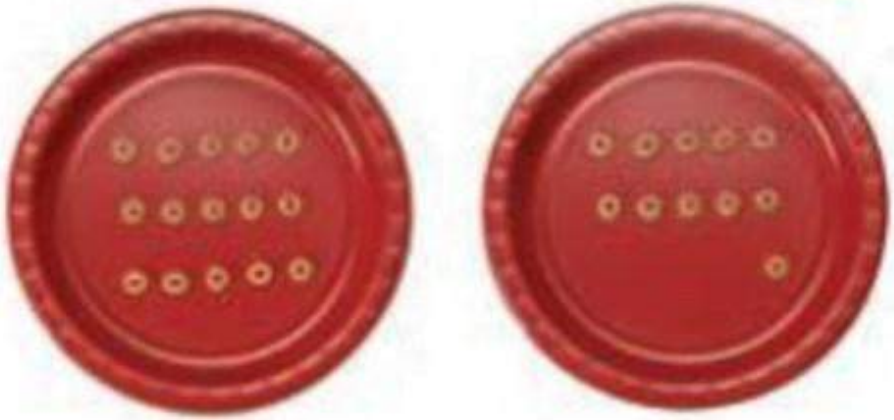

١١ | ~~١٥~~

٢

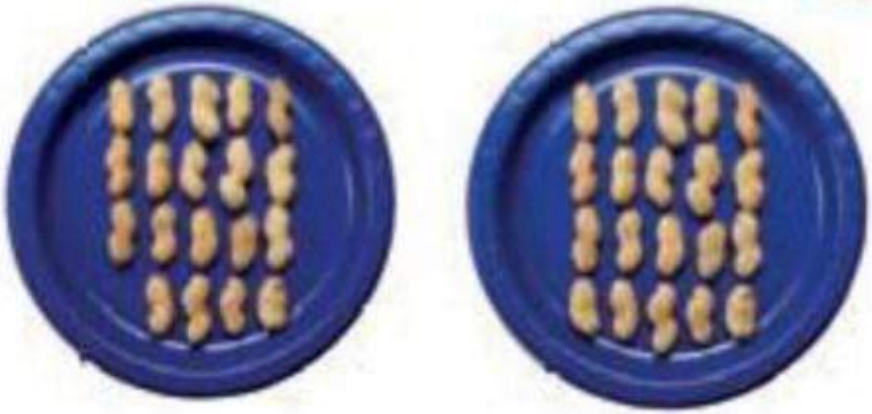

~~٢٠~~ | ١٩

حلول
منصة مدرسية تعليمية

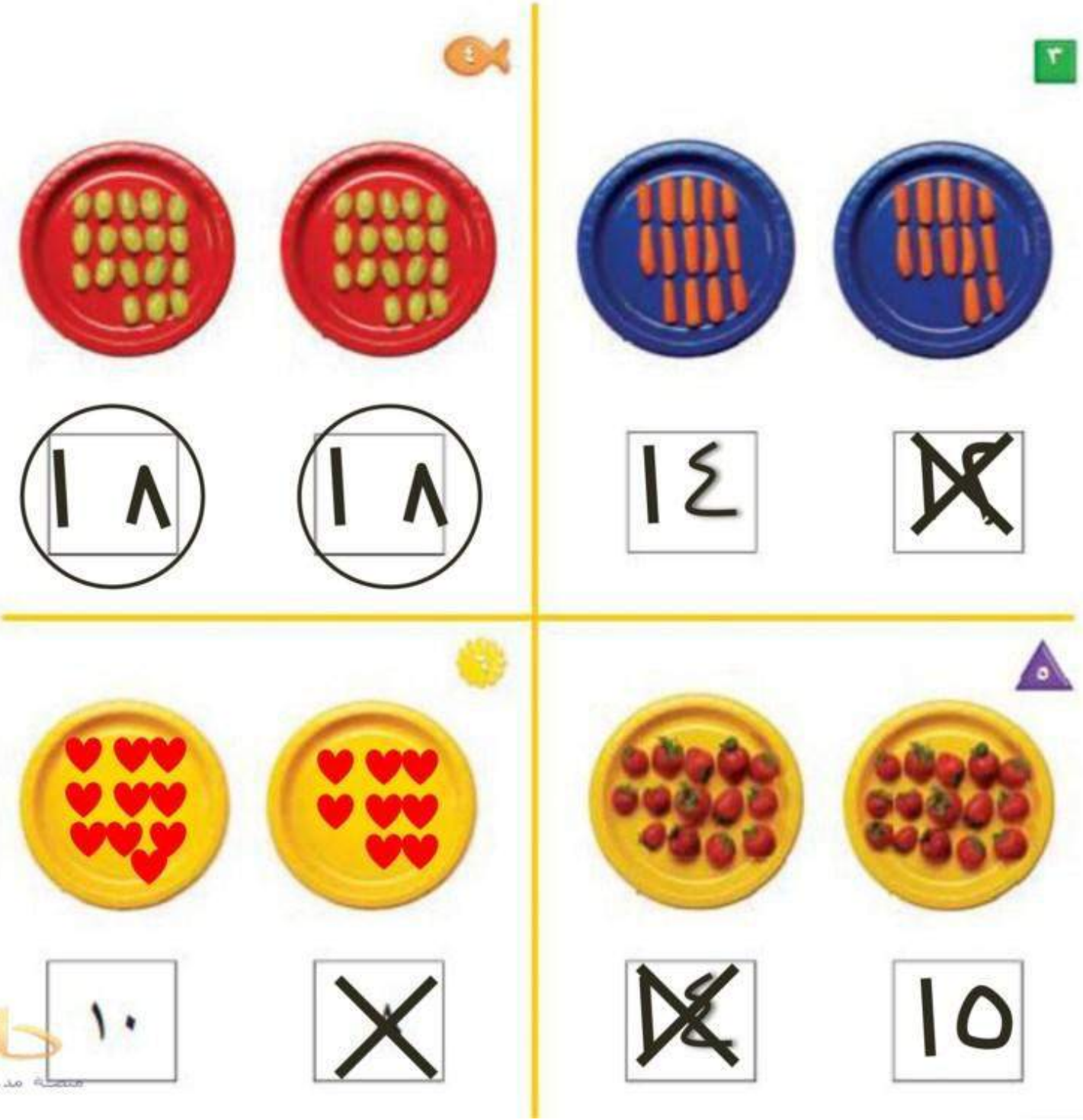

حلول
منصة مدرسية تعليمية

٧ تَرْتيبُ الأَعْدادِ حَتّى ٢٠

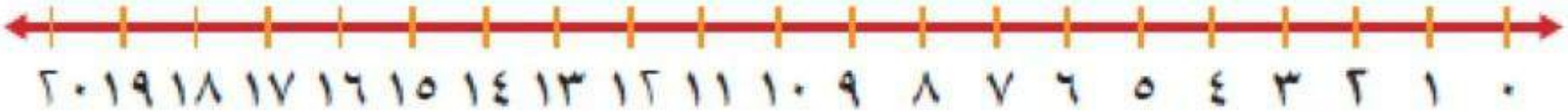

١

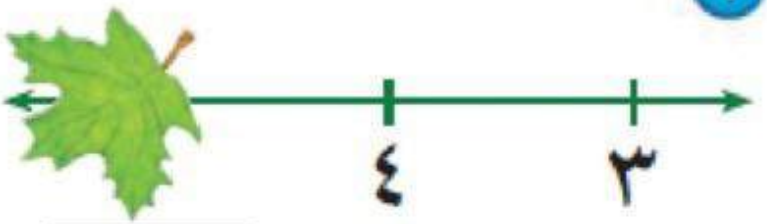

٥

٢

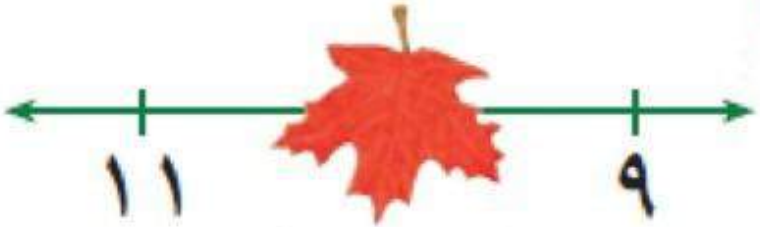

١٠

٣

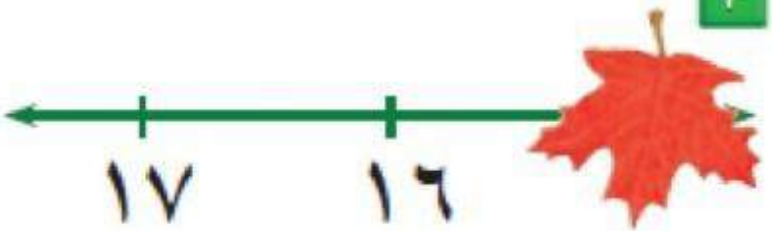

١٥

٤

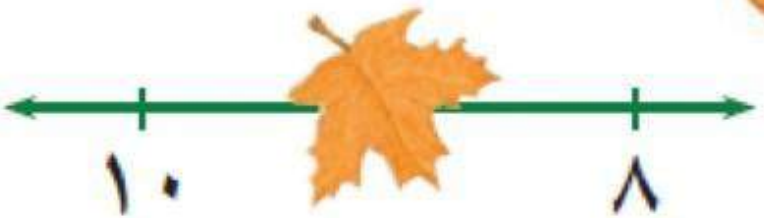

٩

حلول
منصة مدرسية تعليمية

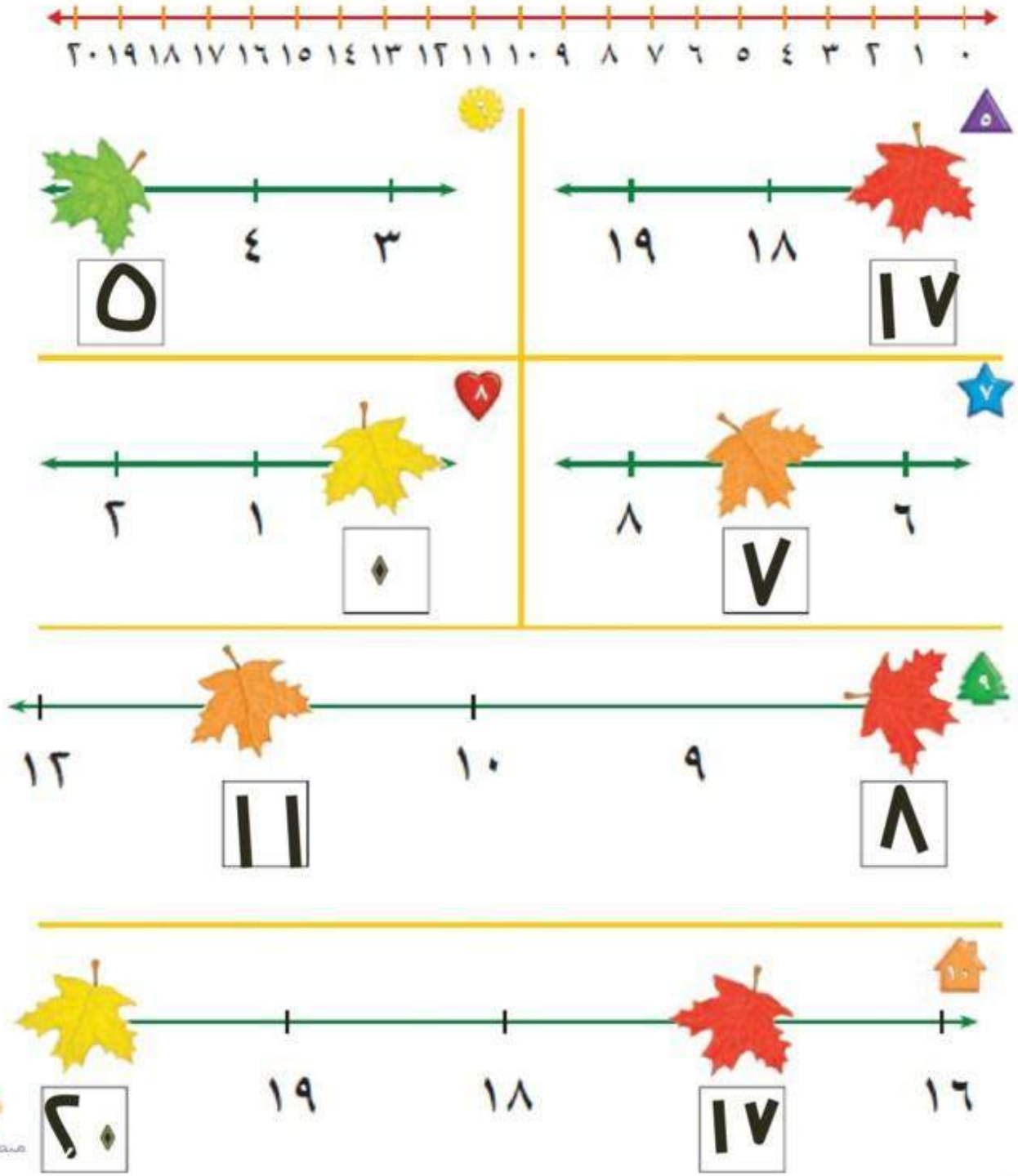

حلول
منصة مدرسية تعليمية

الفصل ٦

الْجَمْعُ

حلول
منصة مدرسية تعليمية

التهيئة

١ قِصَصُ الْجَمْعِ

٢ تَمْثيلُ الْجَمْعِ

٣ جُمَلُ الْجَمْعِ

٤ الجَمْعُ إلى الصِّفْرِ

٥ أحَلُّ المَسألة

٦ تَكْوِينُ الأَعْدادِ: ٤ ، ٥ ، ٦

٧ تَكْوِينُ الأَعْدَادِ: ٧ ، ٨ ، ٩

٨ تَكْوِينُ الأَعْدَادِ: ١٠ ، ١١ ، ١٢

٩ الْجَمْعُ الرَّأْسِيُّ

حلول
منصة مدرسية تعليمية

التهيئة

١

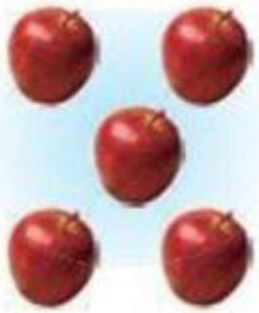

٥

٢

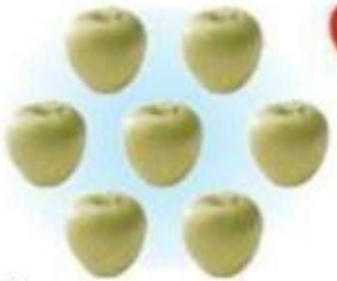

٧

٣

٥

٤

٧

٥

٣

٦

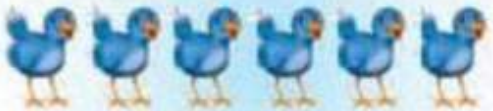

٦

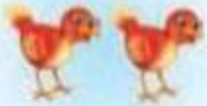

٢

٨

حلول
منصة مدرسية تعليمية

١ قِصَصُ الْجَمْعِ

١

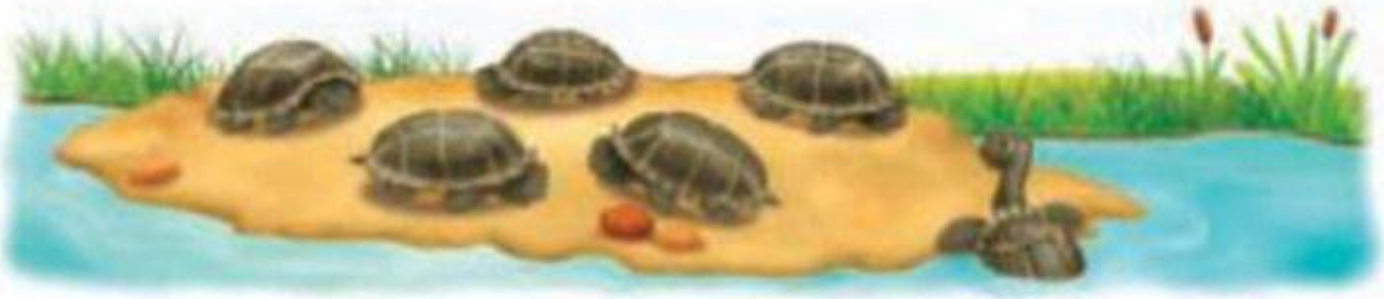

٥ سَلاحِفَ

٢

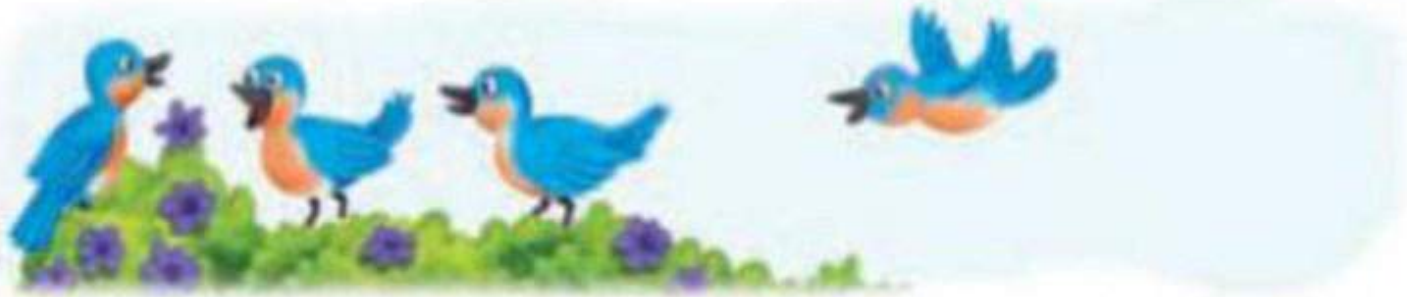

٤ عَصَافِير

حلول
منصة مدرسية تعليمية

٣

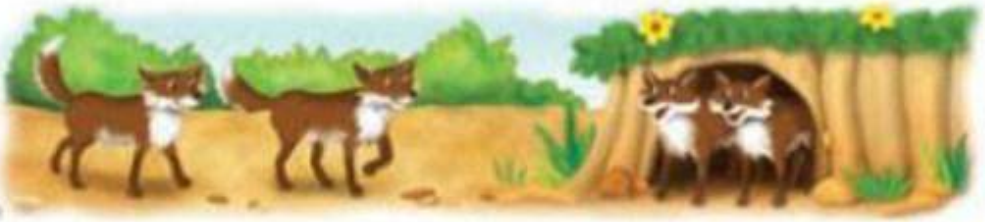

٤ ثَعالِبَ

٤

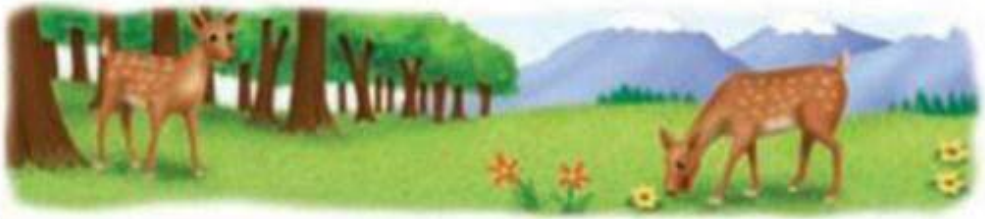

٢ غَزال

٥

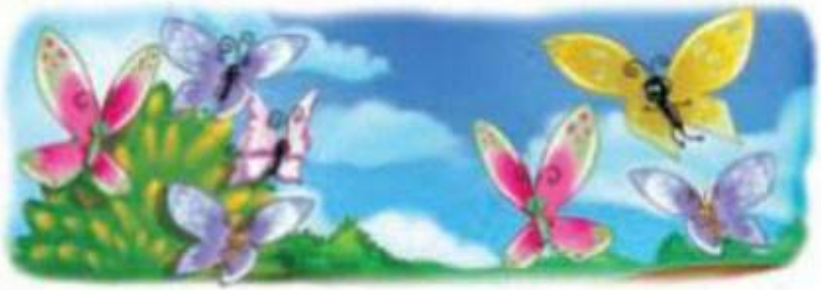

٧ فَراشات

حلول
منصة مدرسية تعليمية

٢ تَمْثيلُ الْجَمْعِ

١

جُزْءٌ	جُزْءٌ
٢	١
الكُل	
٣	

٢

جُزْءٌ	جُزْءٌ
٥	٣
الكُل	
٨	

٣

جُزْءٌ	جُزْءٌ
٤	٣
الكُل	
٧	

٤

جُزْءٌ	جُزْءٌ
٢	٢
الكُل	
٤	

حلول
منصة مدرسية تعليمية

٥

جُزْءٌ	جُزْءٌ
٣	٢
الكُل	
٥	

٦

جُزْءٌ	جُزْءٌ
٤	٥
الكُل	
٩	

٧

جُزْءٌ	جُزْءٌ
٥	٢
الكُل	
٧	

٨

جُزْءٌ	جُزْءٌ
٥	٥
الكُل	
١٠	

٩

جُزْءٌ	جُزْءٌ
١	٣
الكُل	
٤	

١٠

جُزْءٌ	جُزْءٌ
٤	٢
الكُل	
٦	

١١

جُزْءٌ	جُزْءٌ
١	٢
الكُل	
٣	

١٢

جُزْءٌ	جُزْءٌ
٣	٣
الكُل	
٦	

حلول
منصة مدرسية تعليمية

٣ جُمَلُ الْجَمْعِ

١

٢ + ٢ = ٤

٢

٦ + ١ = ٧

٣

٣ + ٣ = ٦

٤

١ + ٥ = ٦

حلول
منصة مدرسية تعليمية

٥

١ + ٢ = ٣

٦

٢ + ٥ = ٧

٧

٣ + ٣ = ٦

٨

٤ + ٢ = ٦

٩

١ + ١ = ٢

١٠

٢ + ٣ = ٥

حلول
منصة مدرسية تعليمية

٤ الجَمْعُ إِلى الصِّفْرِ

١

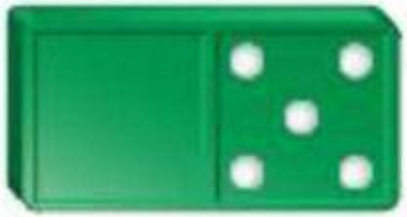

٥ + ٠ = ٥

٢

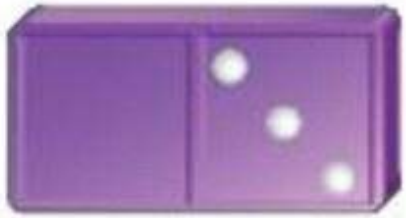

٣ + ٠ = ٣

٣

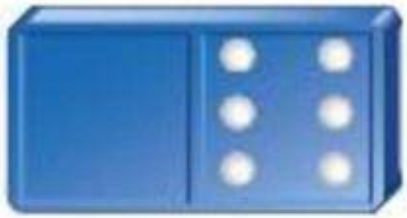

٦ + ٠ = ٦

٤

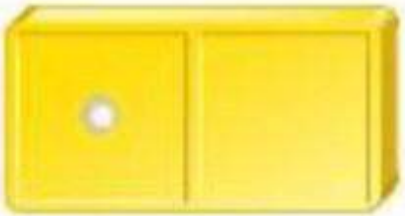

٠ + ١ = ١

حلول
منصة مدرسية تعليمية

٥ 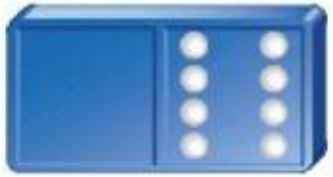

٨ + ٠ = ٨

٦ 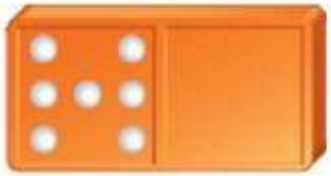

٠ + ٧ = ٧

٧ 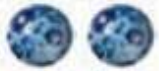

٢ + ٠ = ٢

٨ 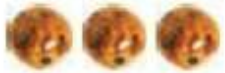

٠ + ٣ = ٣

٩ ٧ + ٠ = ٧

١٠ ٠ + ٨ = ٨

١١ ٤ + ٢ = ٦

١٢ ٣ + ١ = ٤

١٣ ١ + ٢ = ٣

١٤ ٠ + ٣ = ٣

١٥ ٢ + ٢ = ٤

١٦ ٠ + ٥ = ٥

حلول
منصة مدرسية تعليمية

٥

أحلُّ المَسألة

أُمَثِّلُهَـا

١

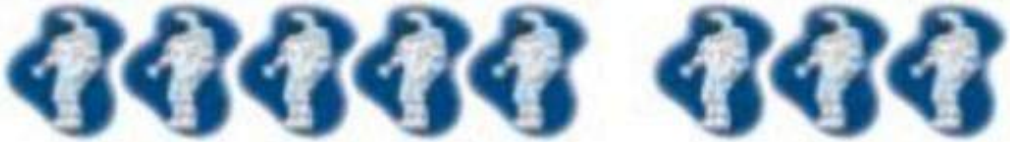

٣ + ٥ = ٨

٢

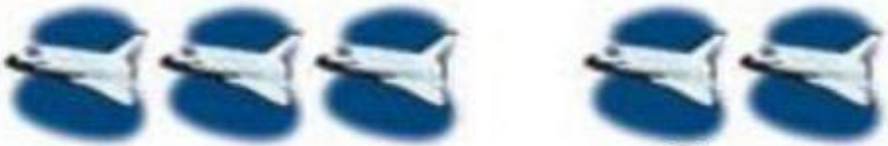

٢ + ٣ = ٥

٣

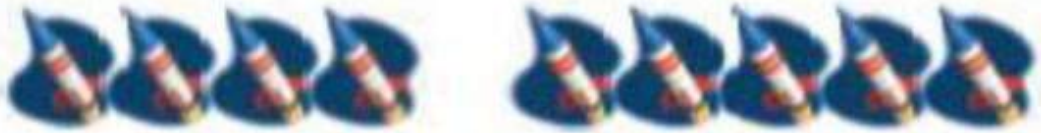

٥ + ٤ = ٩

حلول
منصة مدرسية تعليمية

٤

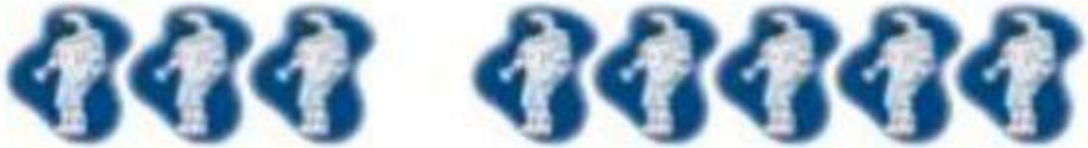

٥ + ٣ = ٨

٥

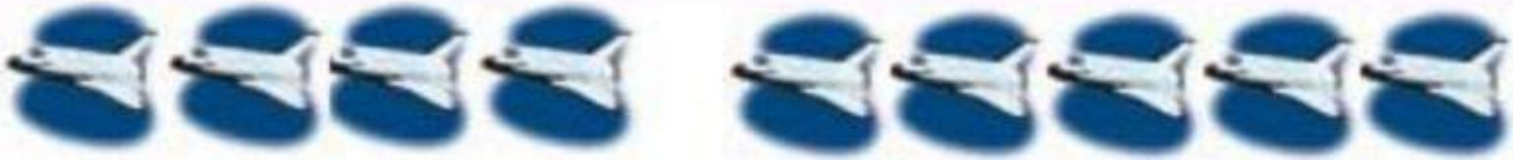

٥ + ٤ = ٩

٦

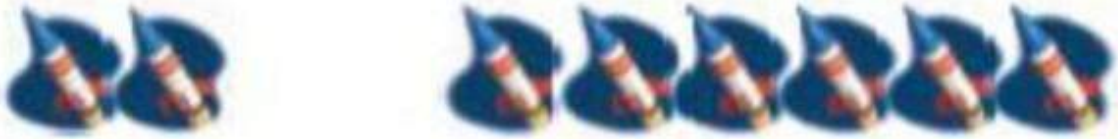

٦ + ٢ = ٨

حلول
منصة مدرسية تعليمية

تَكْوِينُ الْعَدَد ٤

	زائِد		يُسَاوِي		النّاتِج	
١	١	+	٣	=	٤	
٢	٢	+	٢	=	٤	
٣	٠	+	٤	=	٤	

حلول
منصة مدرسية تعليمية

تَكْوِينُ الْعَدَد ٥

	زائِد		يُساوِي		النّاتِج
٤	٢	+	٣	=	٥
٥	١	+	٤	=	٥
٦	٤	+	١	=	٥

تَكْوِينُ الْعَدَد ٦

	زائِد		يُساوِي		النّاتِج
٧	٢	+	٤	=	٦
٨	١	+	٥	=	٦
٩	٣	+	٣	=	٦

حلول
منصة مدرسية تعليمية

٧ تَكْوِينُ الأَعْدَادِ: ٧ ، ٨ ، ٩

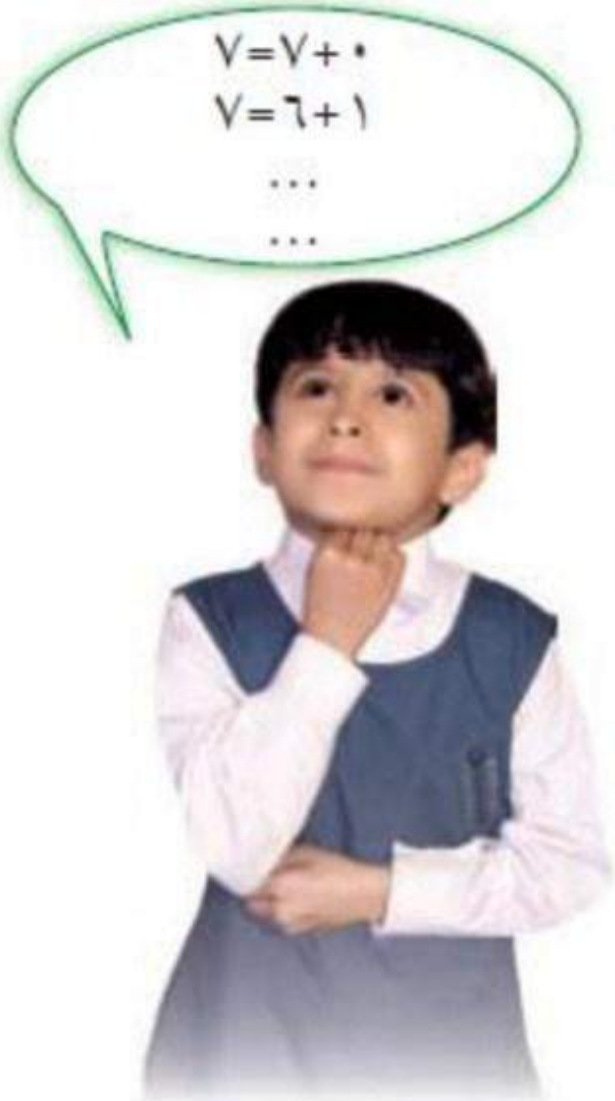

تَكْوِينُ الْعَدَد ٧

	زائد		يُساوي	النّاتج
١	٠	+	٧	=	٧
٢	١	+	٦	=	٧
٣	٢	+	٥	=	٧
٤	٣	+	٤	=	٧
٥	٤	+	٣	=	٧

حلول
منصة مدرسية تعليمية

تَكْوِينُ الْعَدَد ٨

	زائِد		يُساوِي	النّاتِج
٦	٠	+	٨	= ٨
٧	١	+	٧	= ٨
٨	٢	+	٦	= ٨
٩	٣	+	٥	= ٨
١٠	٤	+	٤	= ٨
١١	٥	+	٣	= ٨
١٢	٦	+	٢	= ٨

تَكْوِينُ الْعَدَد ٩

	زائِد		يُساوِي	النّاتِج
١٣	٠	+	٩	= ٩
١٤	١	+	٨	= ٩
١٥	٢	+	٧	= ٩
١٦	٣	+	٦	= ٩
١٧	٤	+	٥	= ٩
١٨	٥	+	٤	= ٩
١٩	٦	+	٣	= ٩

حلول
منصة مدرسية تعليمية

٨ تَكْوِينُ الأَعْدَادِ: ١٠، ١١، ١٢

١

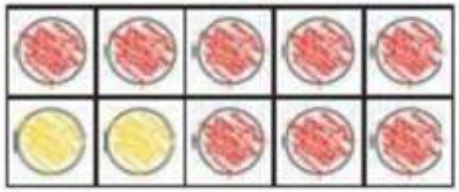

٨ + ٢ = ١٠

٢

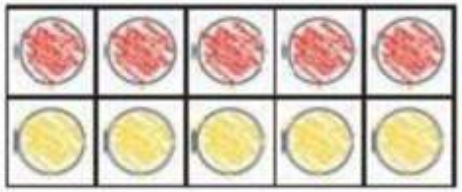

٥ + ٥ = ١٠

٣

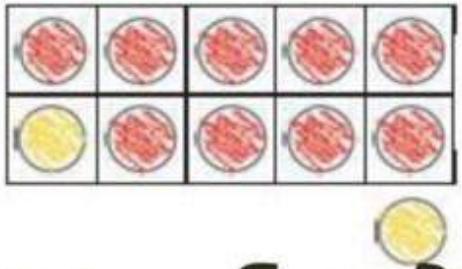

٩ + ٢ = ١١

٤

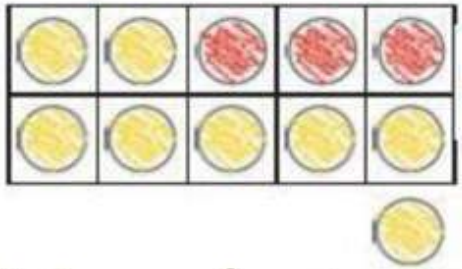

٣ + ٨ = ١١

٥

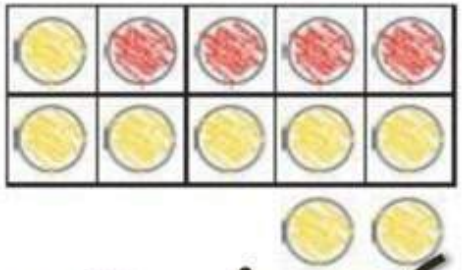

٤ + ٨ = ١٢

٦

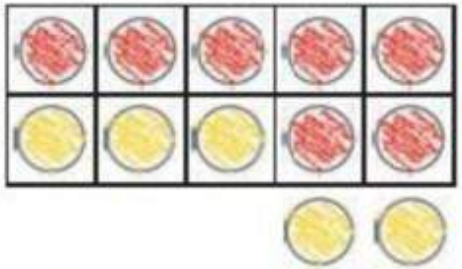

٧ + ٥ = ١٢

حلول
منصة مدرسية تعليمية

٧

٣ + ٧ = ١٠

٨

٥ + ٦ = ١١

٩

٦ + ٦ = ١٢

١٠

٥ + ٥ = ١١

١١

٧ + ٤ = ١١

١٢

٧ + ٥ = ١٢

١٣

٥ + ٦ = ١١

١٤

٨ + ٤ = ١٢

حلول
منصة مدرسية تعليمية

٩ الْجَمْعُ الرَّأْسِيُّ

١

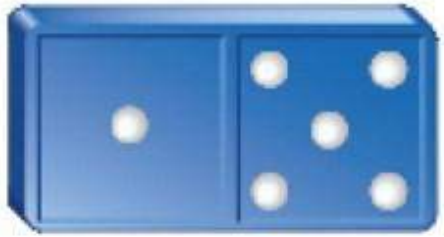

٥ + ١ = ٦

٢

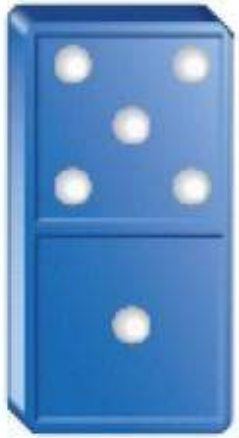

$$\begin{array}{r} ٥ \\ +\ ١ \\ \hline ٦ \end{array}$$

٣

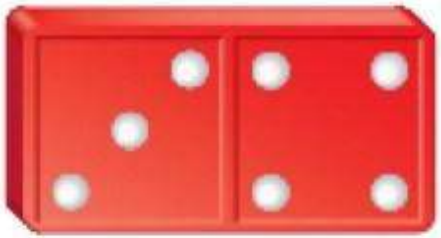

٤ + ٣ = ٧

٤

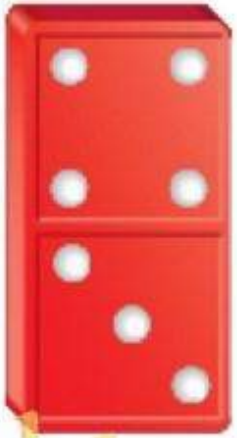

$$\begin{array}{r} ٤ \\ +\ ٣ \\ \hline ٧ \end{array}$$

حلول
منصة مدرسية تعليمية

٥

٦ + ١ = ٧

٦

+ ١

٧

٧

٥ + ٣ = ٨

٨

+ ٣

٥

٩

٢ + ٤ = ٦

١٠

+ ٤

٢

٦

حلول
منصة مدرسية تعليمية